Weight in Kilograms

Upper Primary Advance Maths

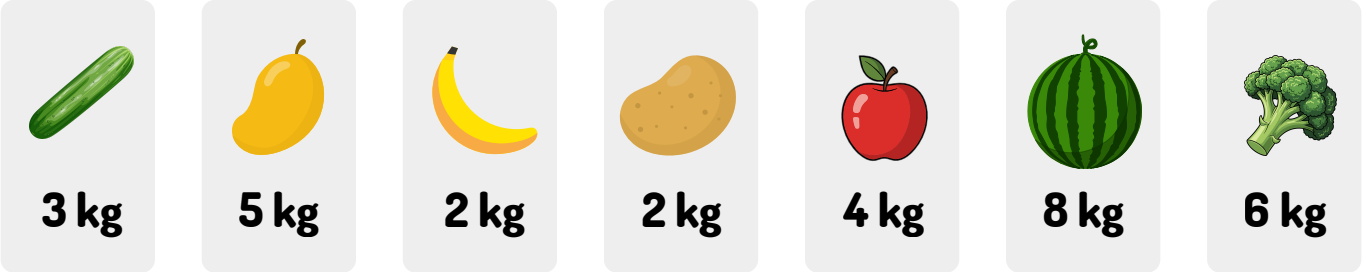

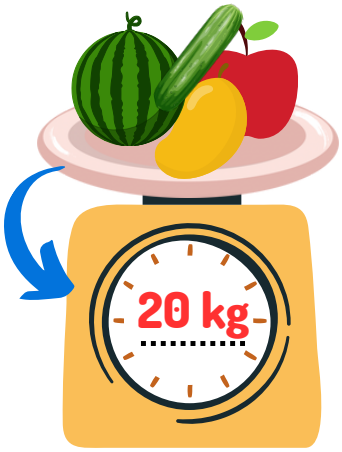

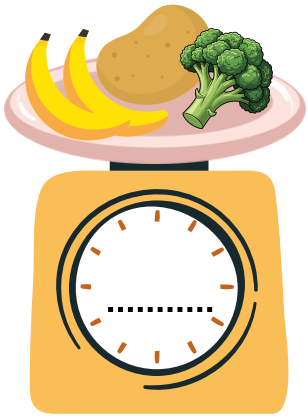

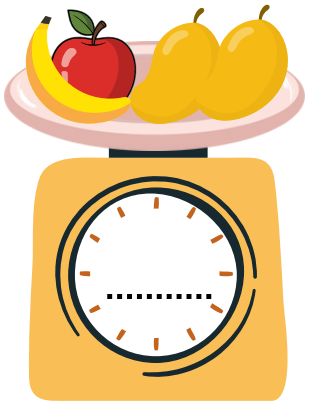

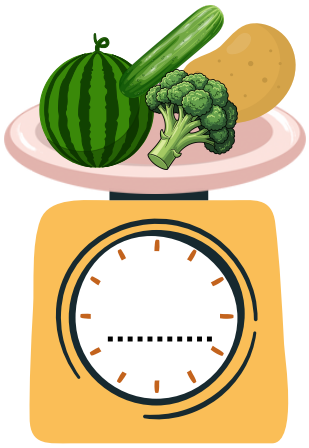

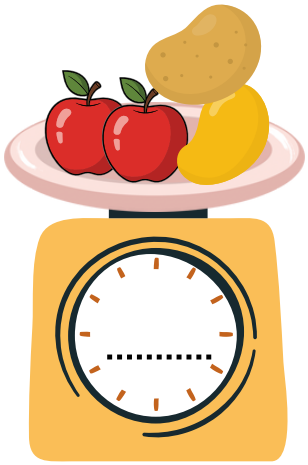

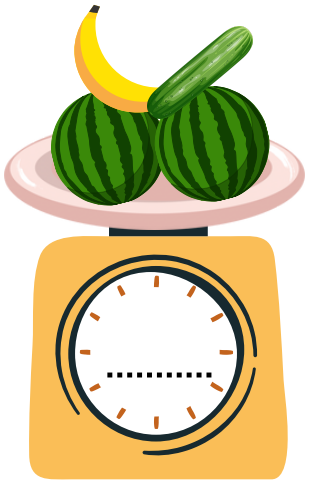

Calculate the weight of the vegetables and fruits.
Write the total weight in kilograms in the scale.

Weight in Kilograms - Solutions

Upper Primary Advance Maths

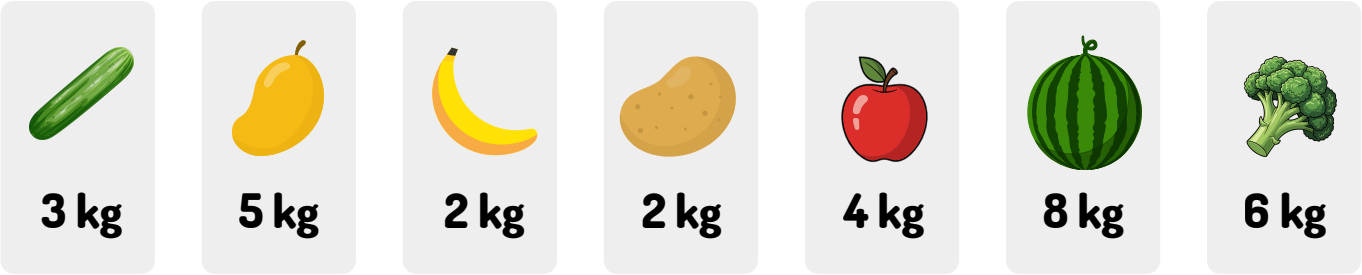

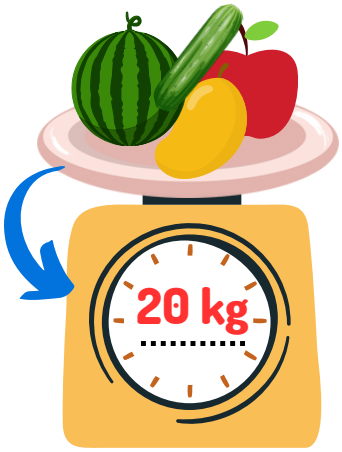

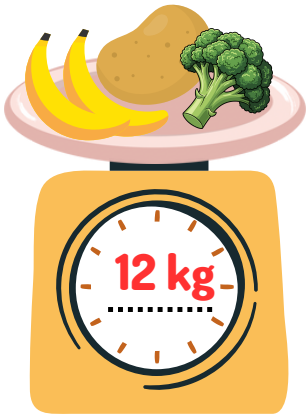

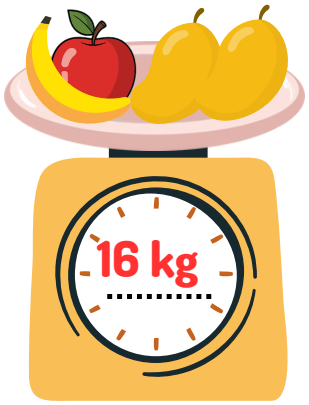

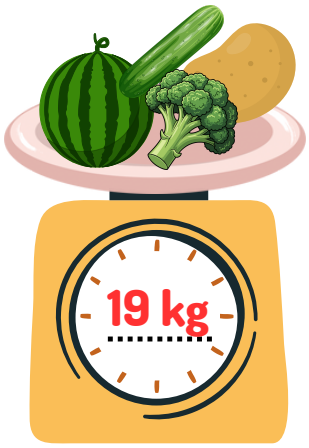

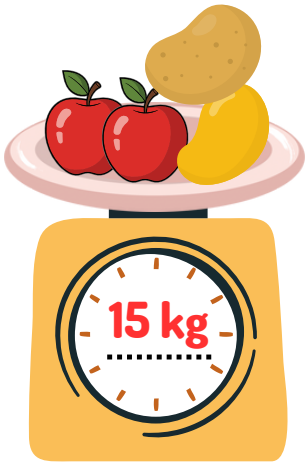

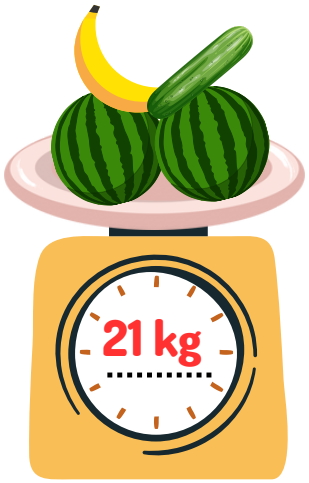

Calculate the weight of the vegetables and fruits.
Write the total weight in kilograms in the scale.