Identify the Fractions

Middle Primary Beginner Maths

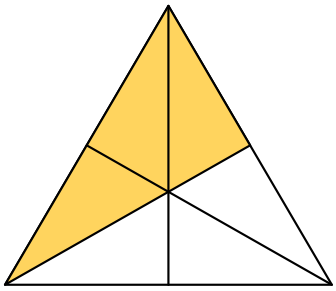

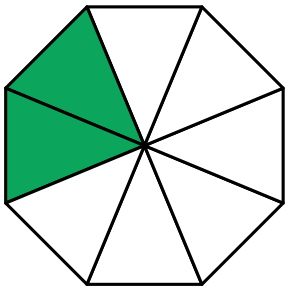

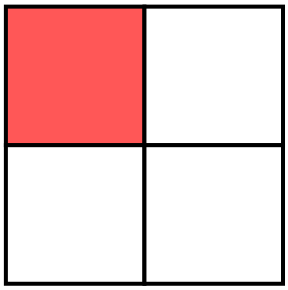

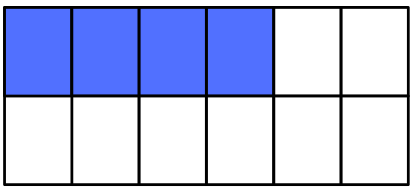

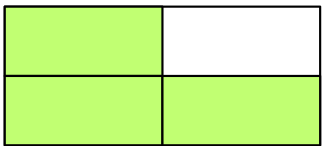

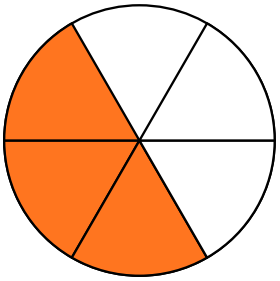

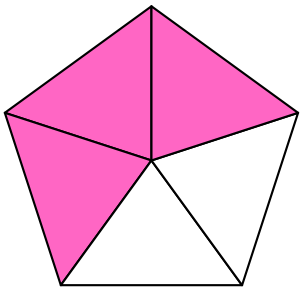

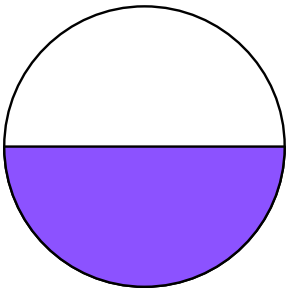

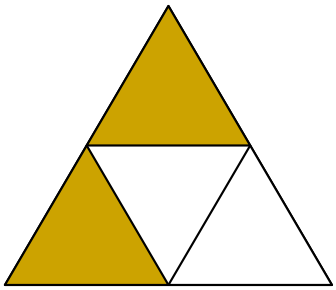

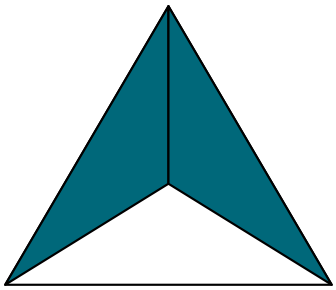

Fill in the fractions in its simplest form.

Identify the Fractions

Middle Primary Beginner Maths

Fill in the fractions in its simplest form.

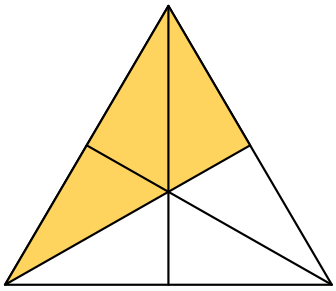

$\frac{1}{2}$

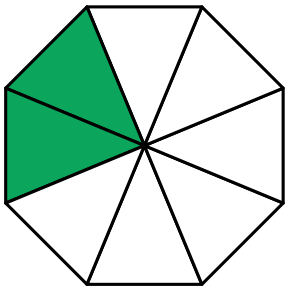

$\frac{1}{4}$

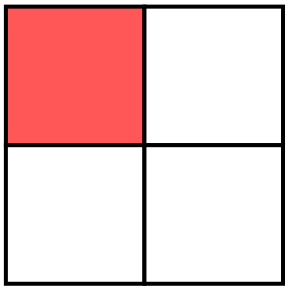

$\frac{1}{4}$

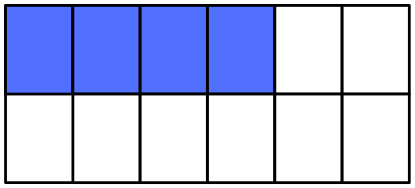

$\frac{1}{3}$

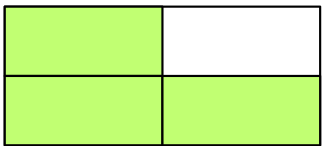

$\frac{3}{4}$

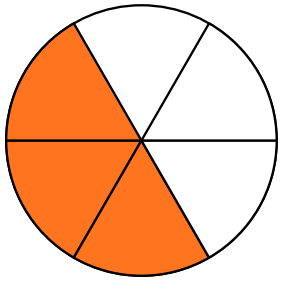

$\frac{1}{2}$

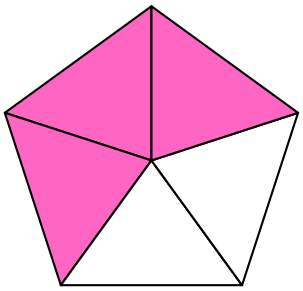

$\frac{3}{5}$

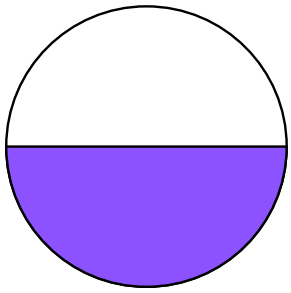

$\frac{1}{2}$

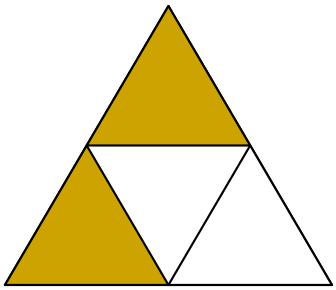

$\frac{1}{2}$

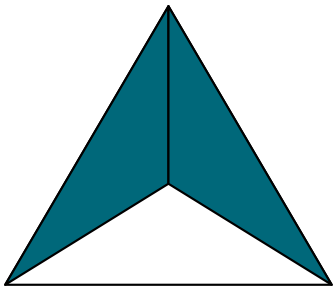

$\frac{2}{3}$