Our
Learning
Community

PRE PRIMARY

Advance Maths

E-Booklet
Part 2

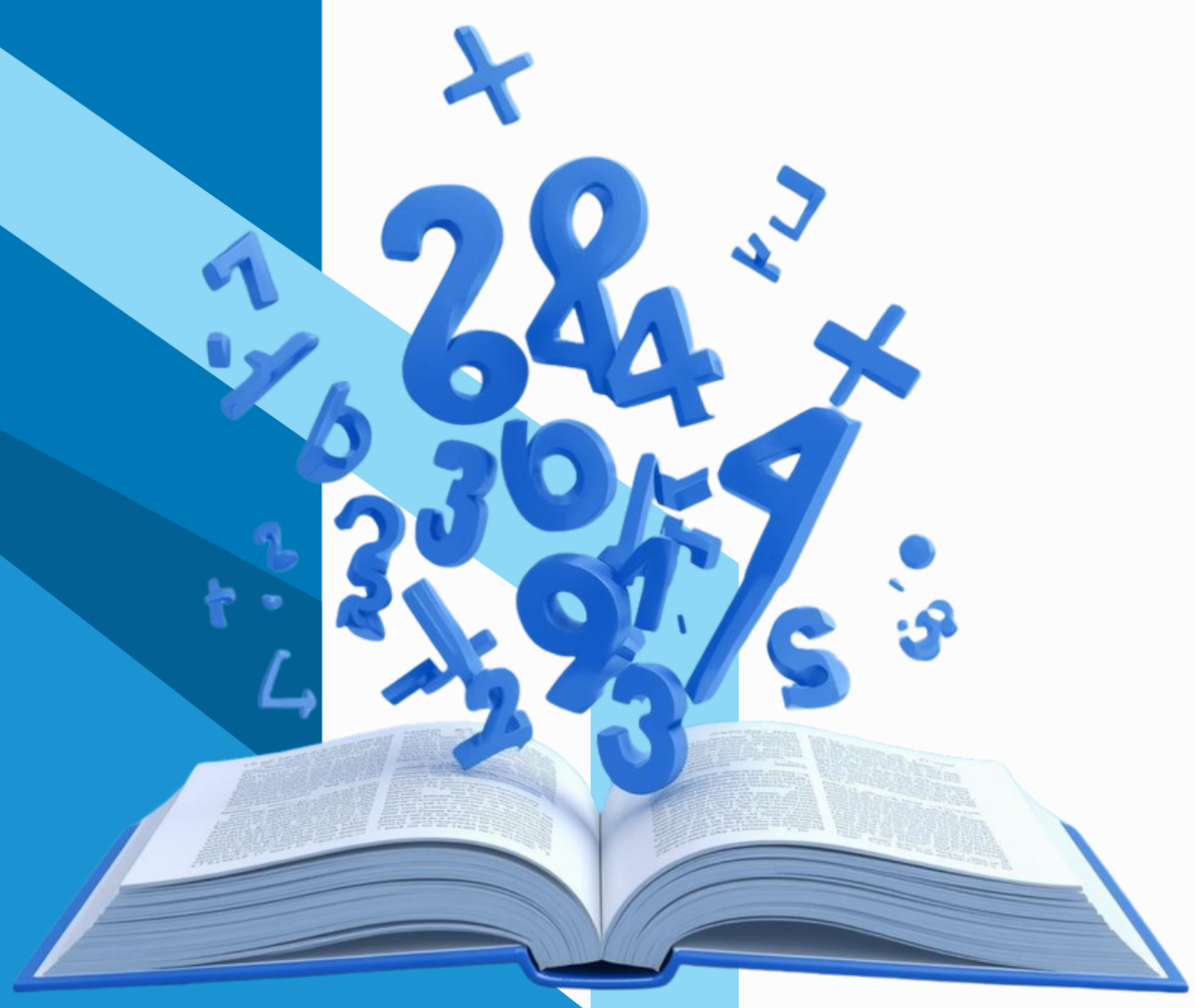

Subtraction

Cross out the subtracted items. Write the answer inside the box.

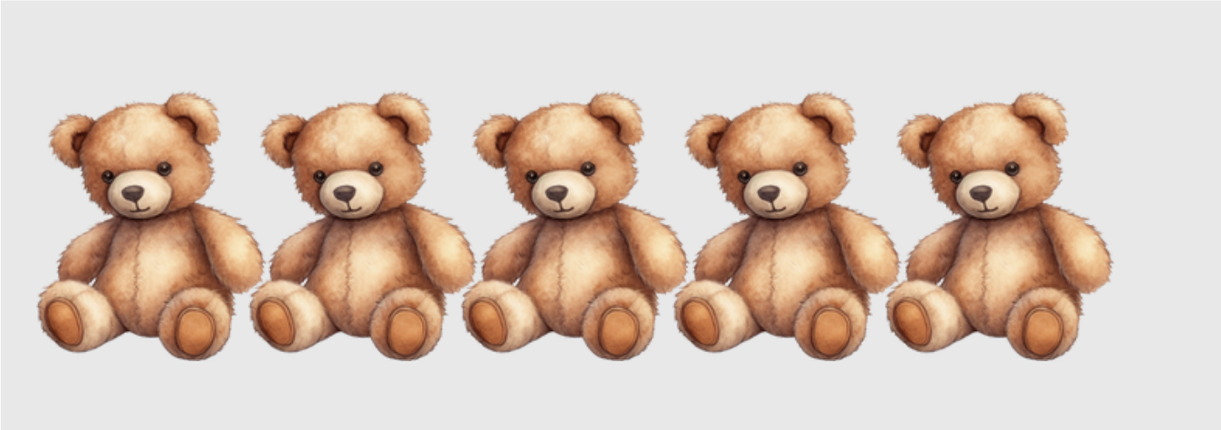

5 - 2 =

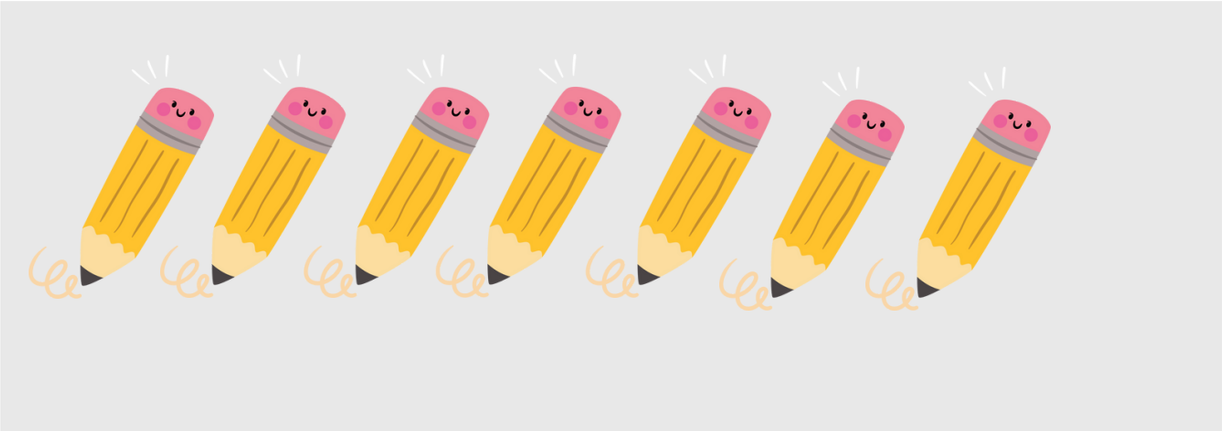

7 - 4 =

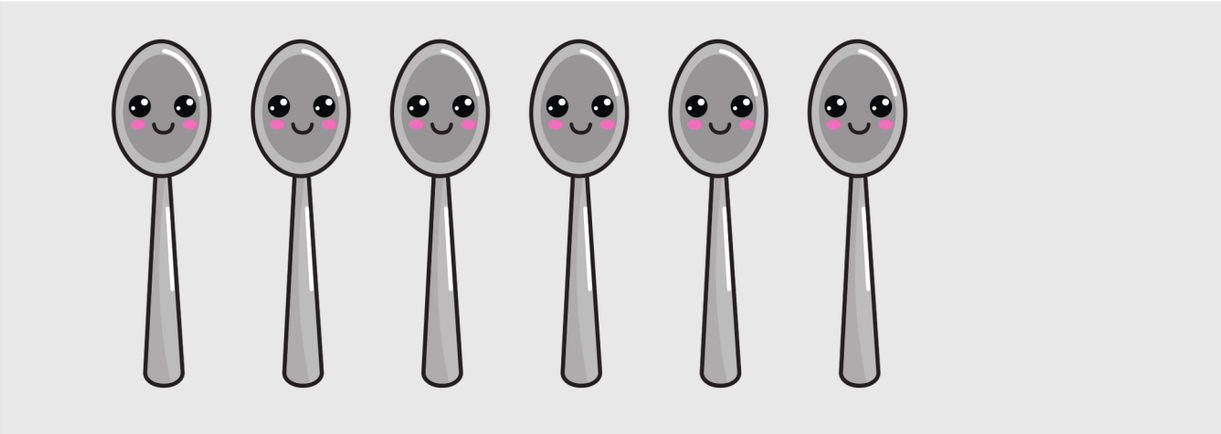

6 - 1 =

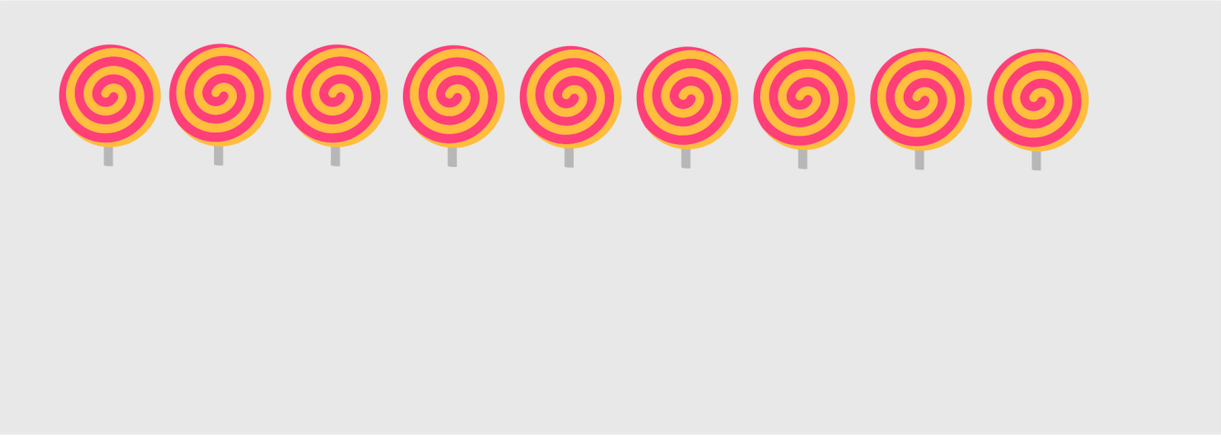

9 - 3=

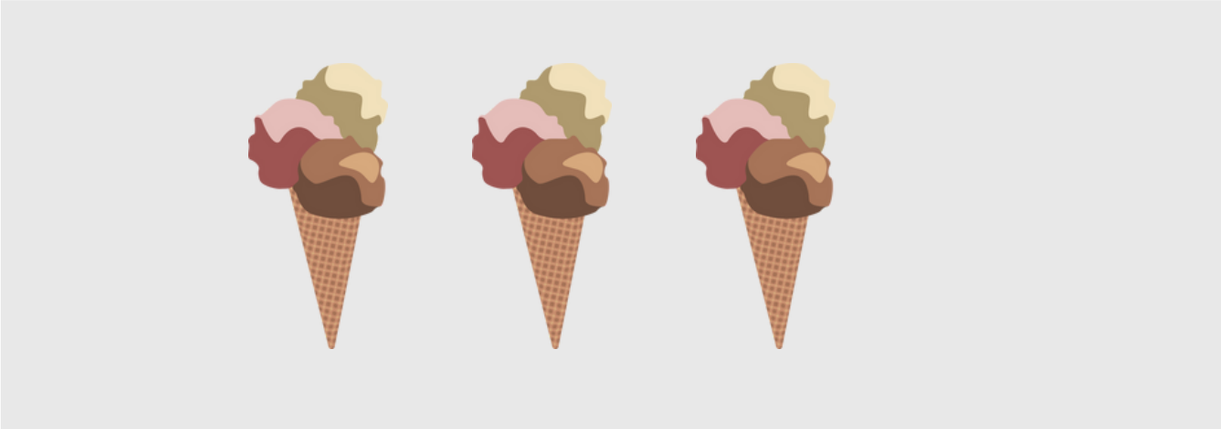

3 - 3=

Subtraction - Solutions

Cross out the subtracted items. Write the answer inside the box.

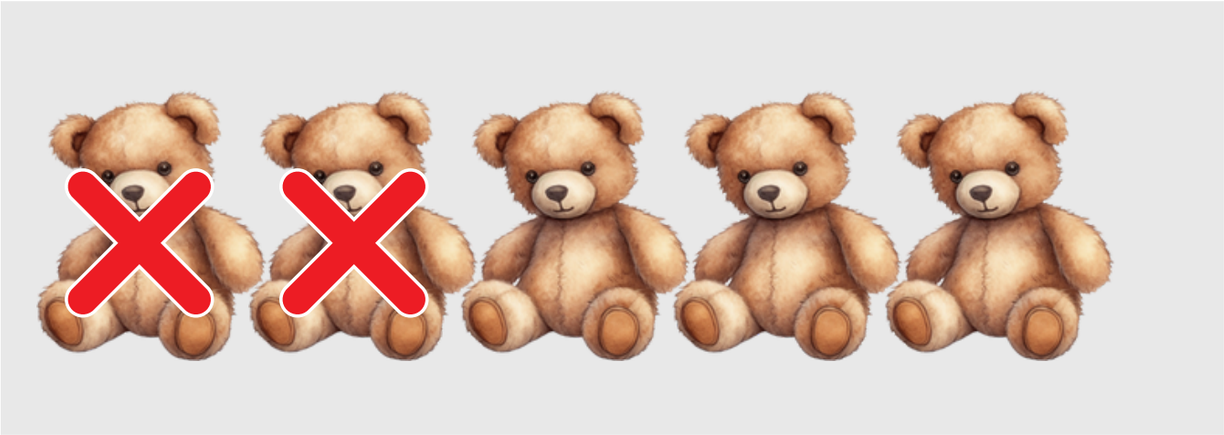

5 - 2 = 3

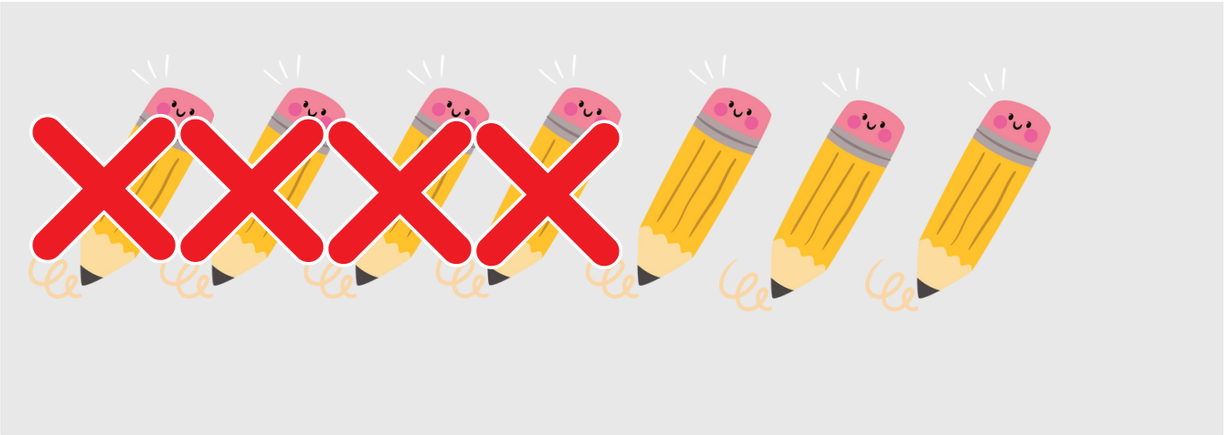

7 - 4 = 3

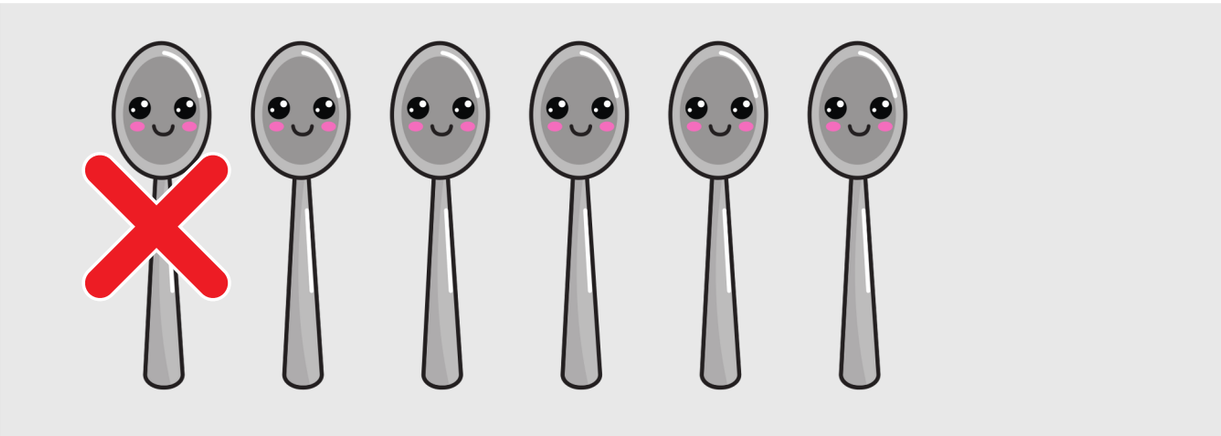

6 - 1 = 5

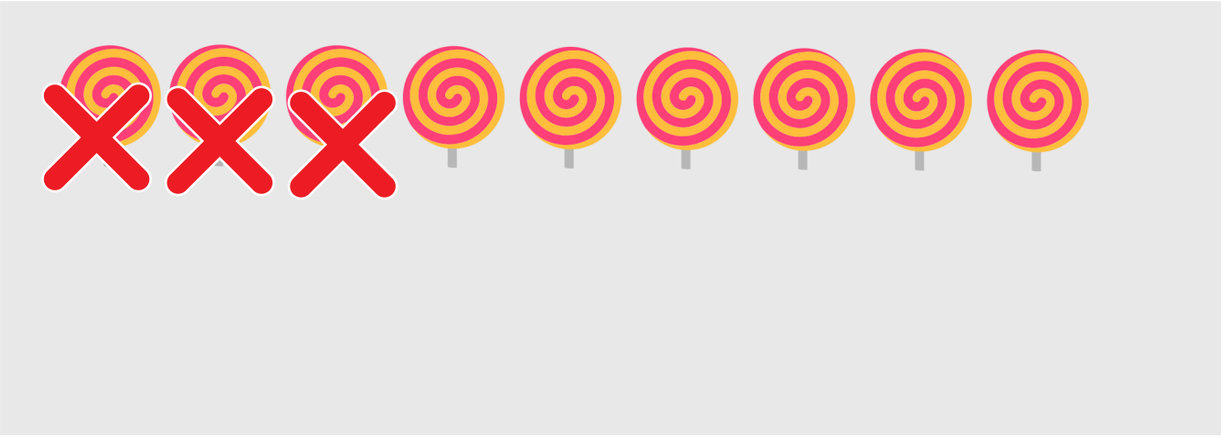

9 - 3= 6

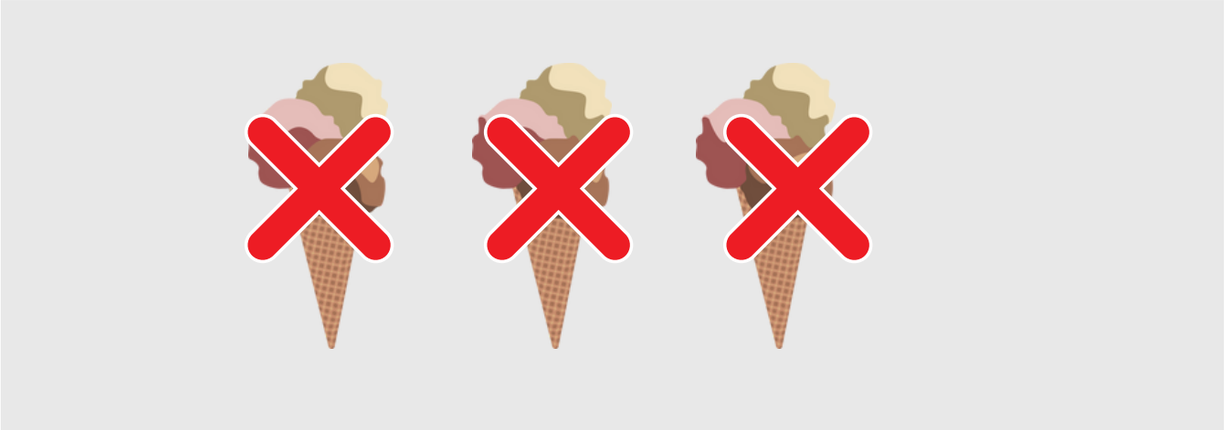

3 - 3= 0

Shapes

Look at the pictures and circle the correct words

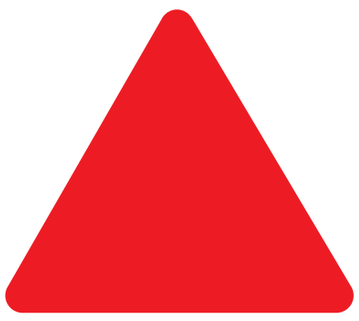

RECTANGLE

TRIANGLE

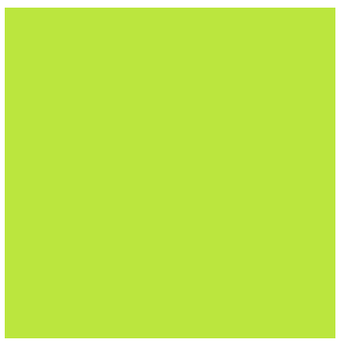

SQUARE

RECTANGLE

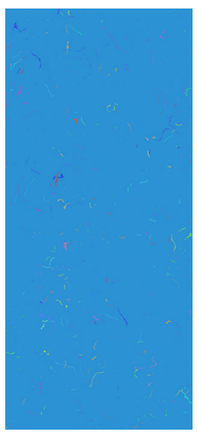

SQUARE

RECTANGLE

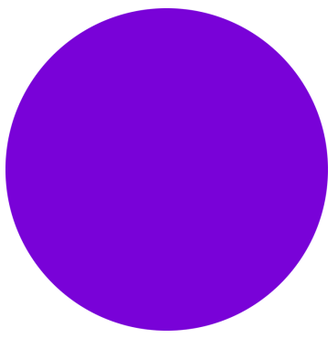

CIRCLE

OVAL

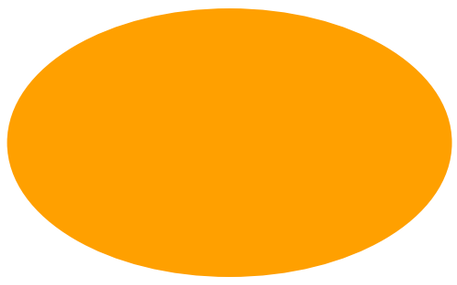

SQUARE

OVAL

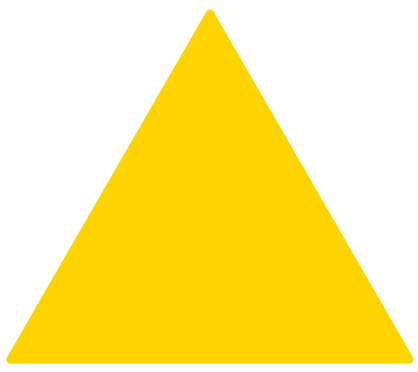

SQUARE

TRIANGLE

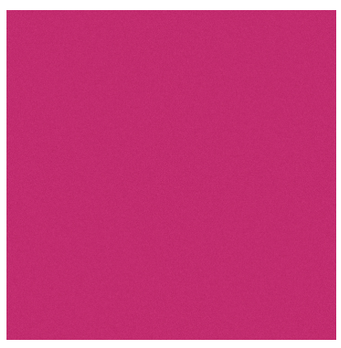

SQUARE

RECTANGLE

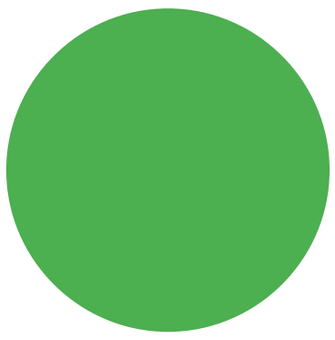

CIRCLE

OVAL

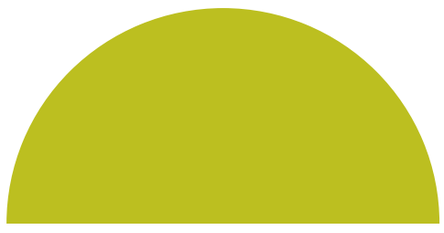

SEMICIRCLE

OVAL

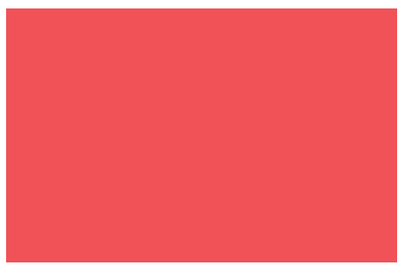

SEMICIRCLE

RECTANGLE

Shapes - Solutions

Look at the pictures and circle the correct words

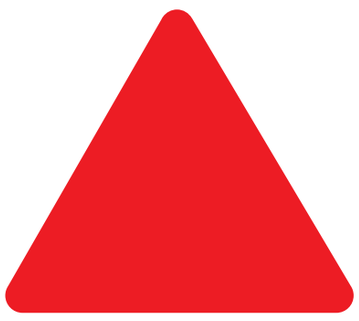

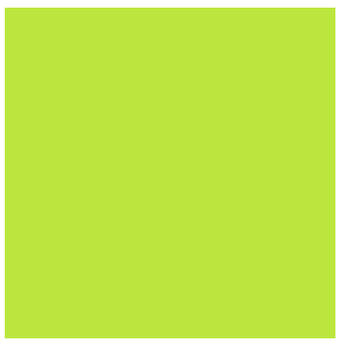

RECTANGLE

✓ TRIANGLE

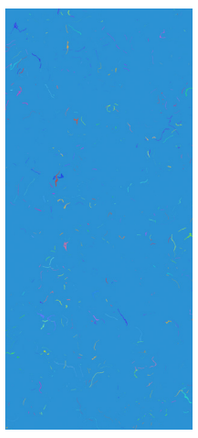

✓ SQUARE

RECTANGLE

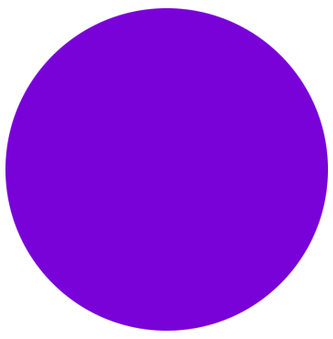

SQUARE

✓ RECTANGLE

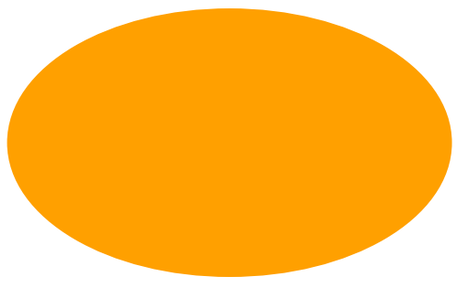

✓ CIRCLE

OVAL

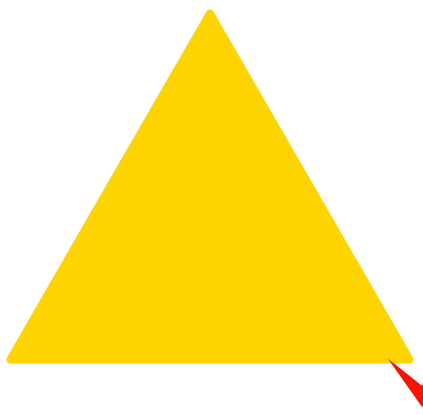

SQUARE

✓ OVAL

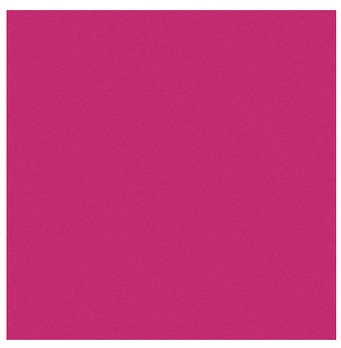

SQUARE

✓ TRIANGLE

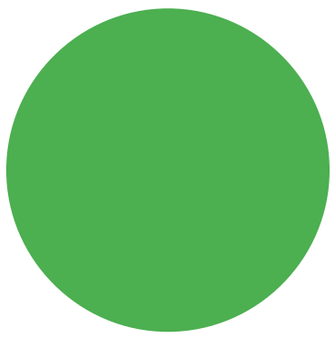

✓ SQUARE

RECTANGLE

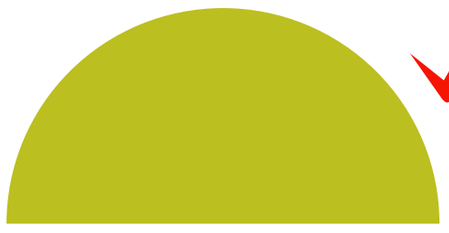

✓ CIRCLE

OVAL

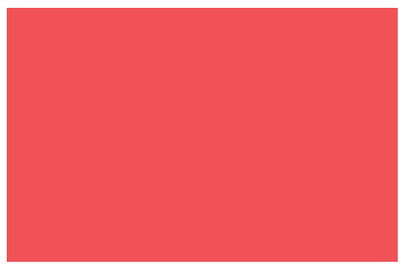

✓ SEMICIRCLE

OVAL

SEMICIRCLE

✓ RECTANGLE

Count to 20

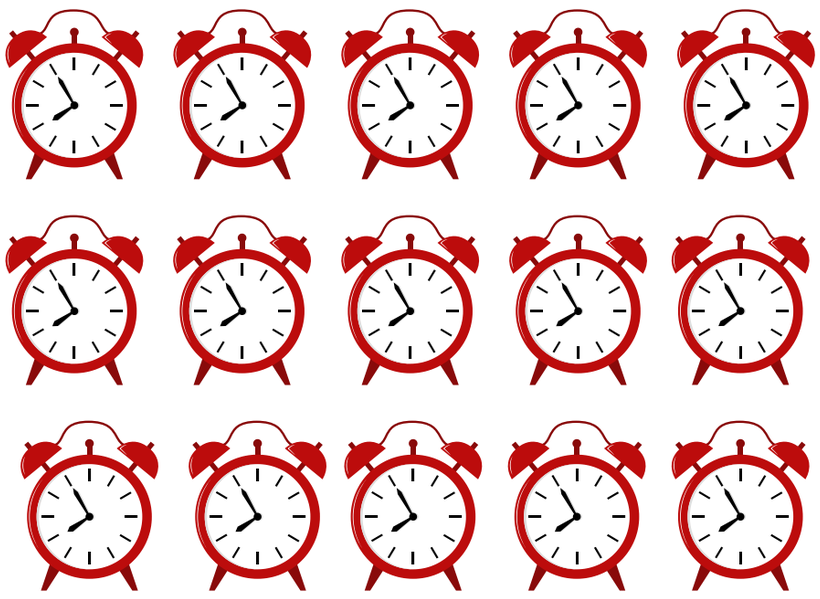

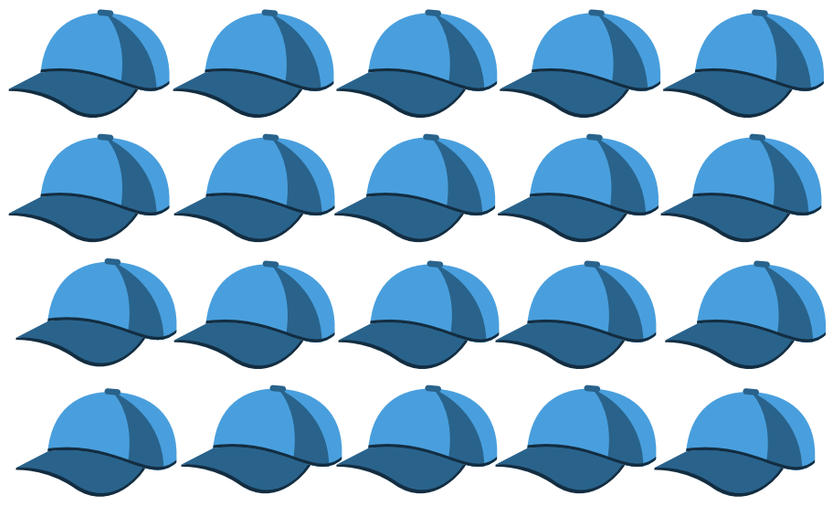

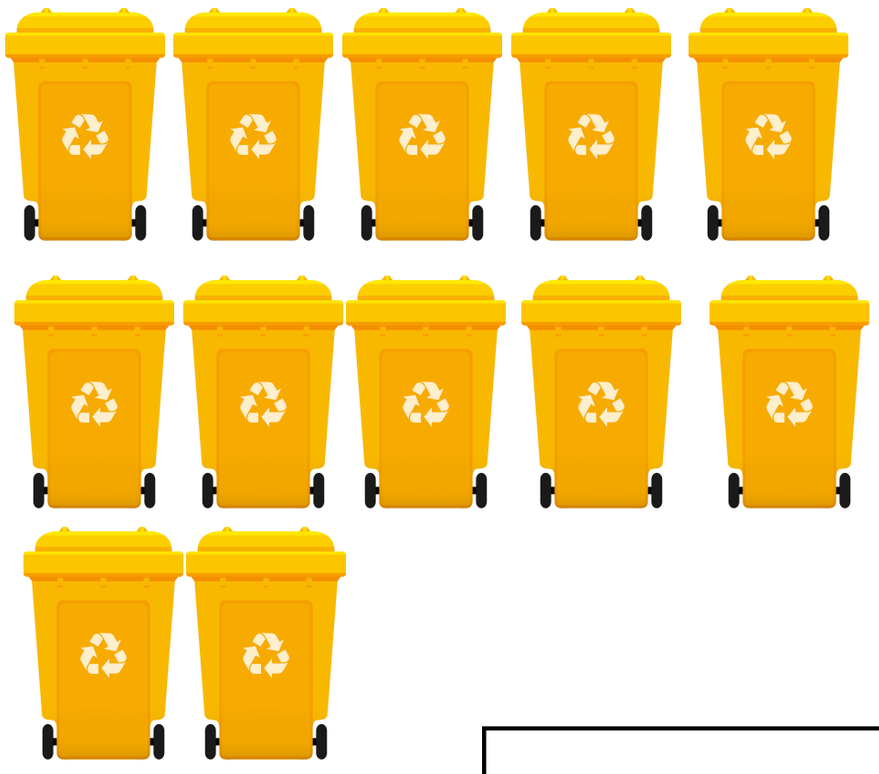

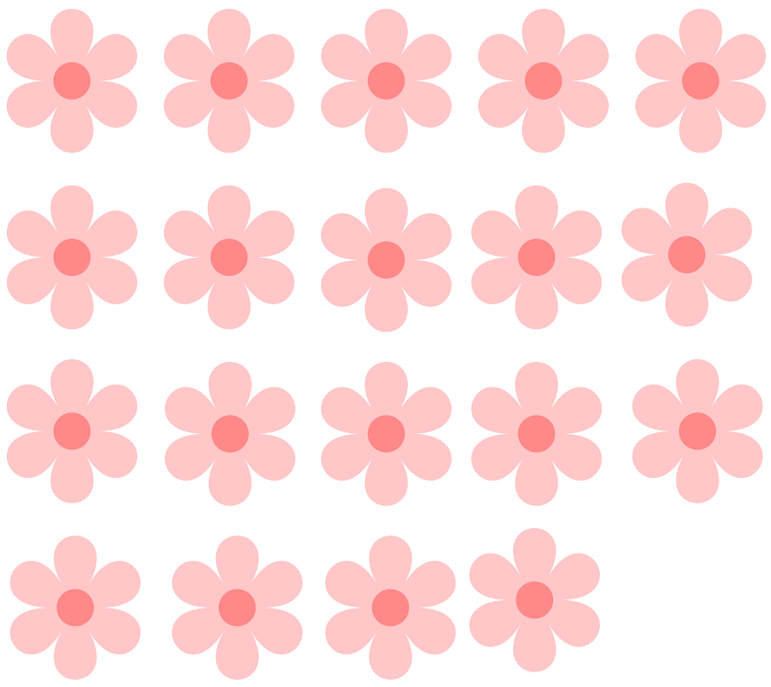

How many items do you see in each box? Write the number.

Count to 20

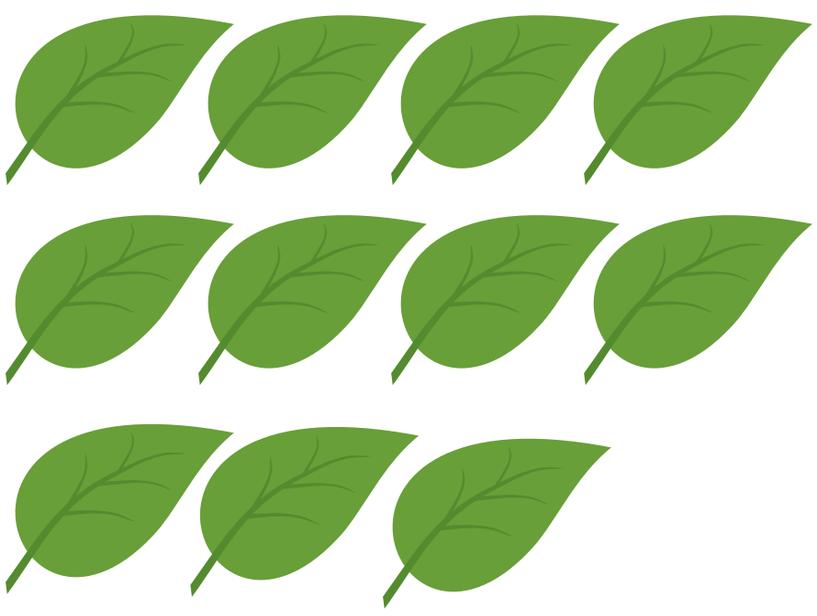

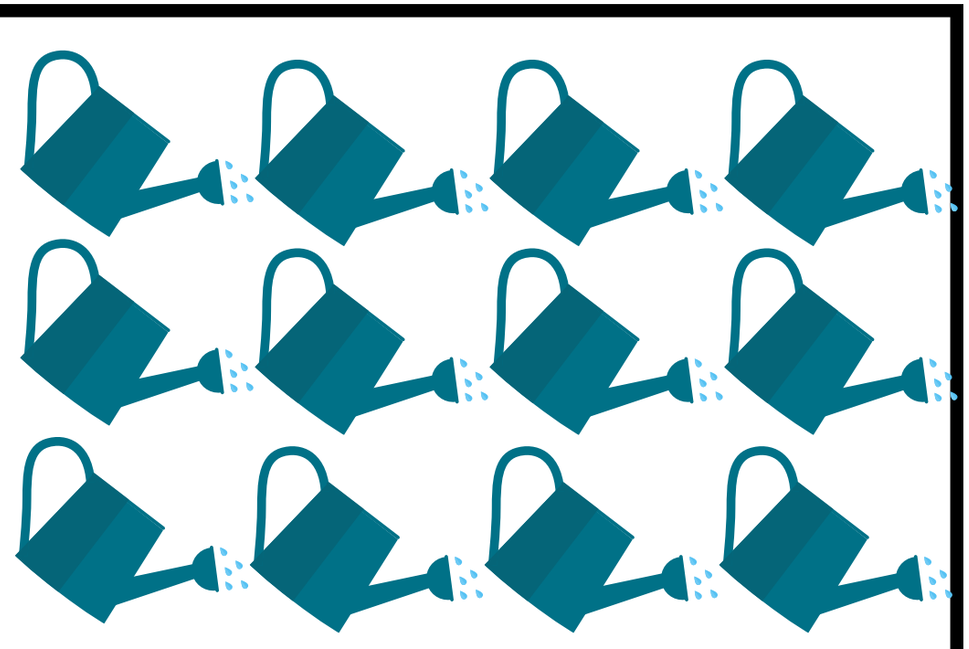

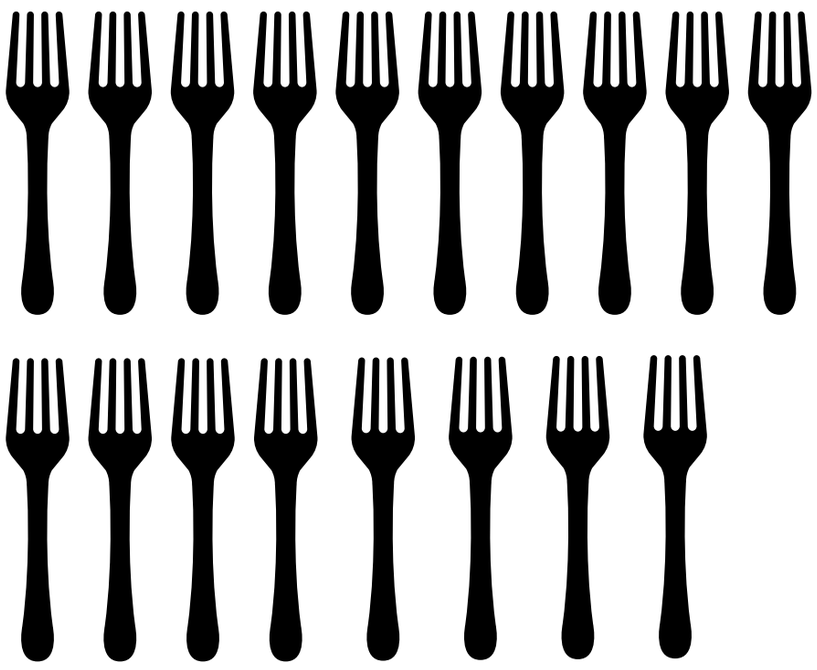

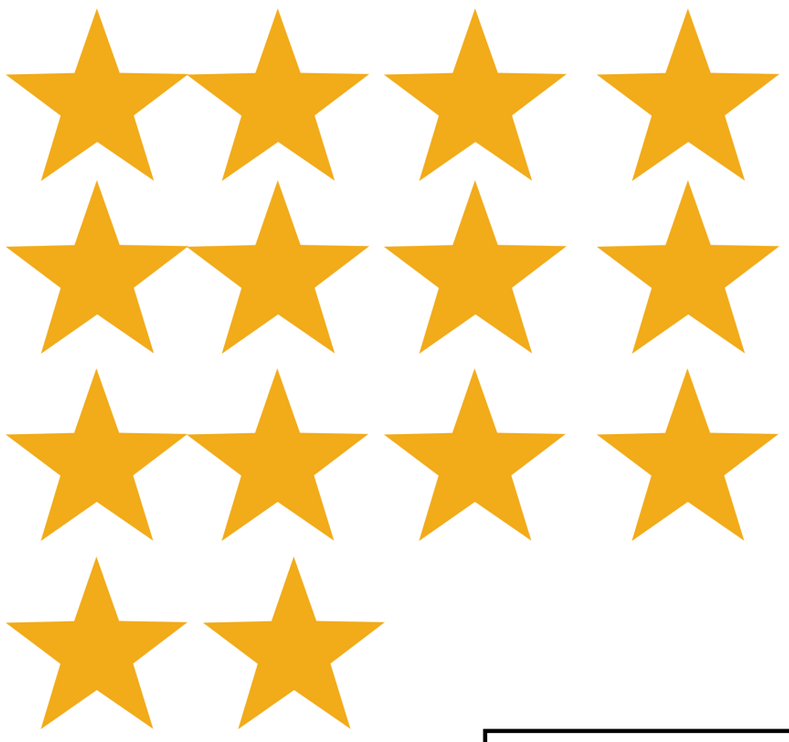

How many items do you see in each box? Write the number.

Count to 20

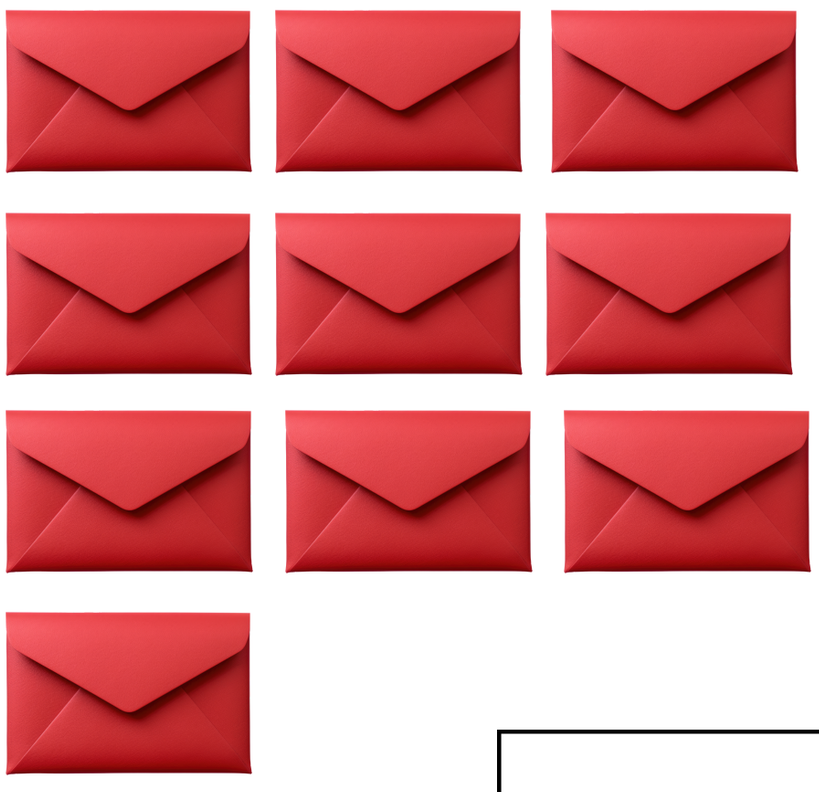

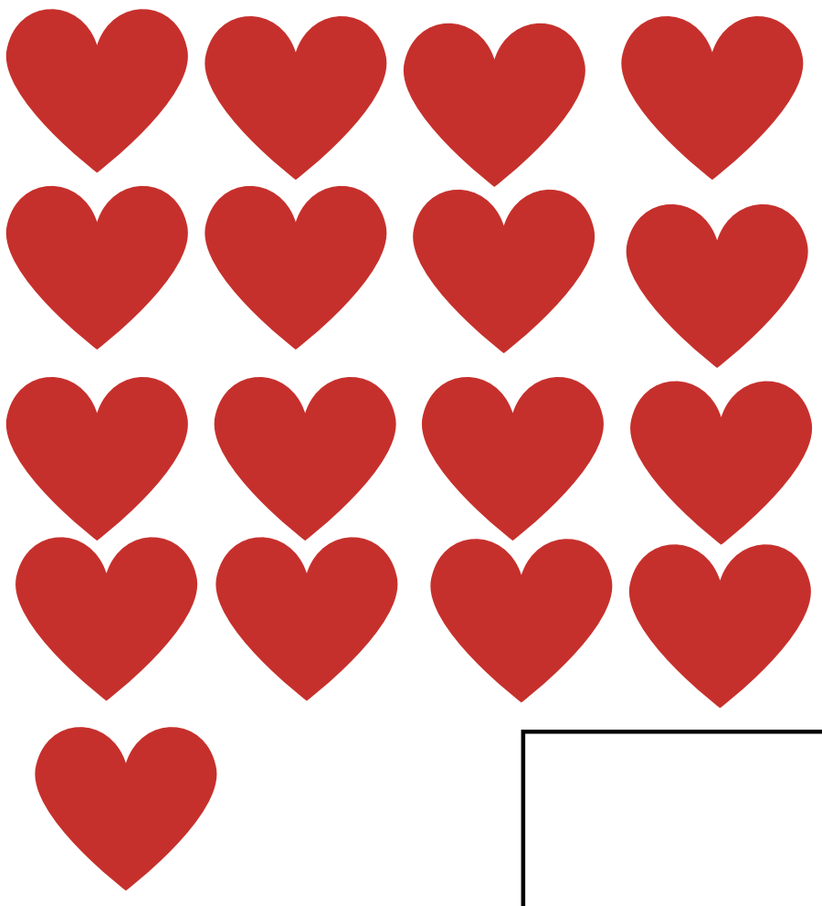

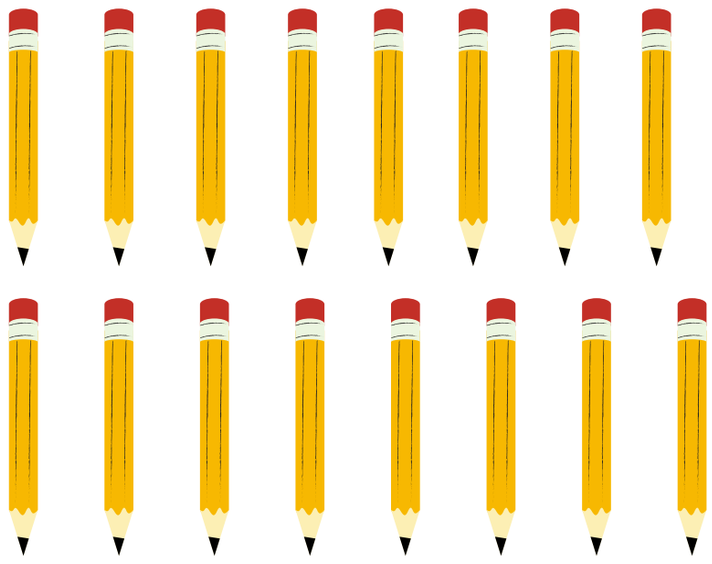

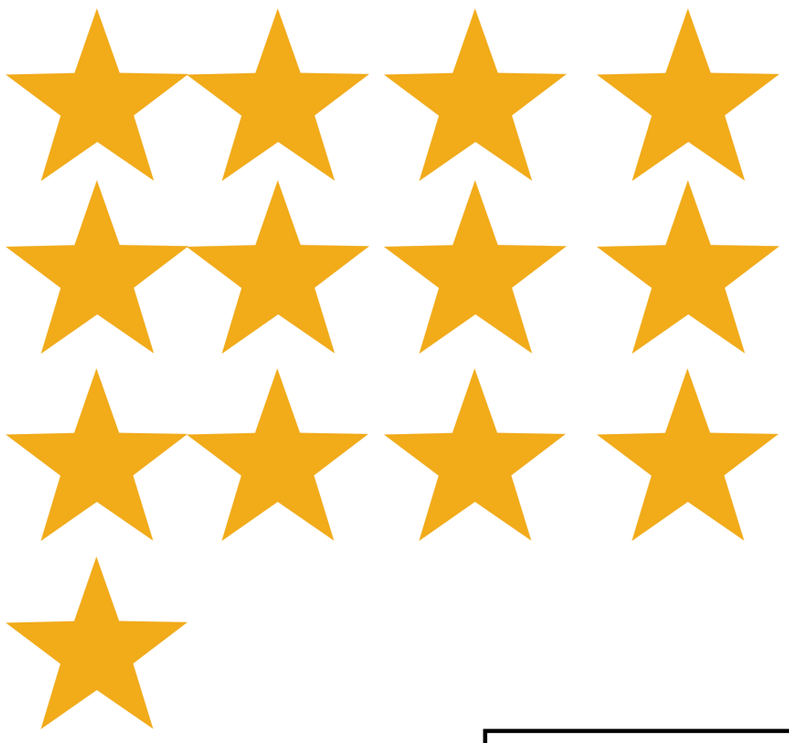

How many items do you see in each box? Write the number.

Count to 20 - Solutions

How many items do you see in each box? Write the number.

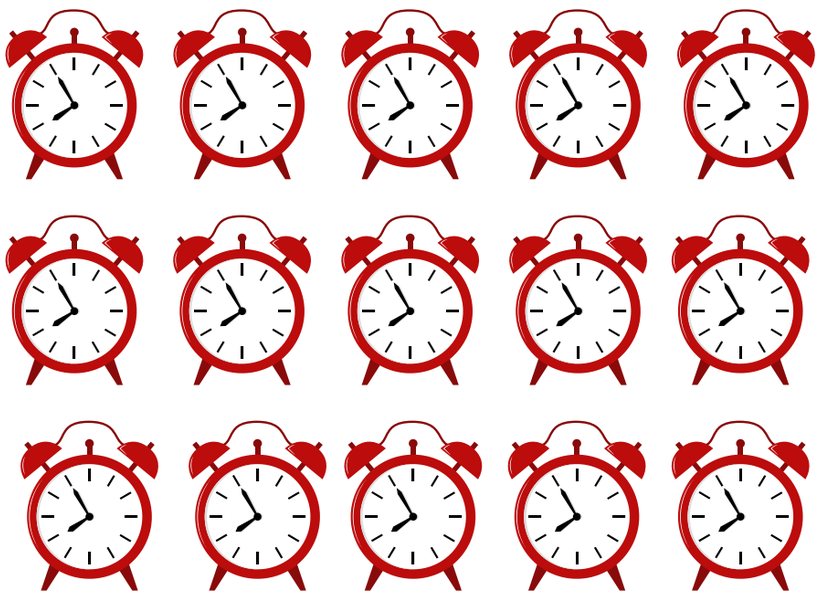

15

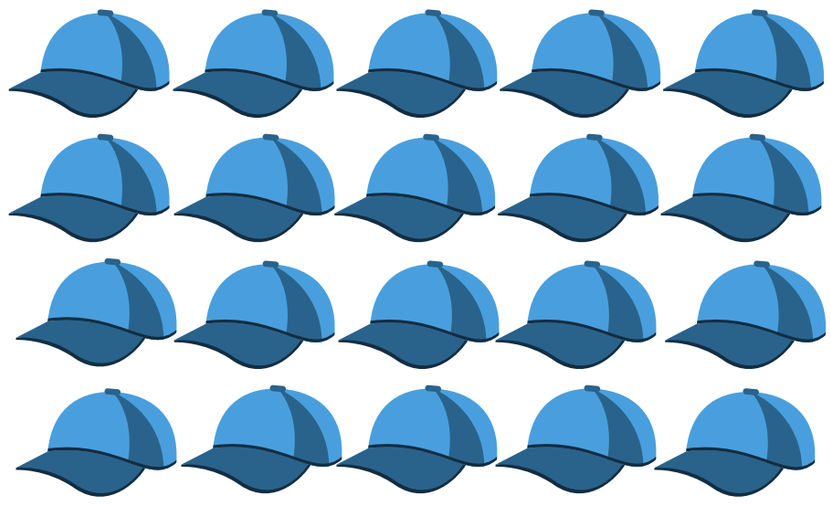

20

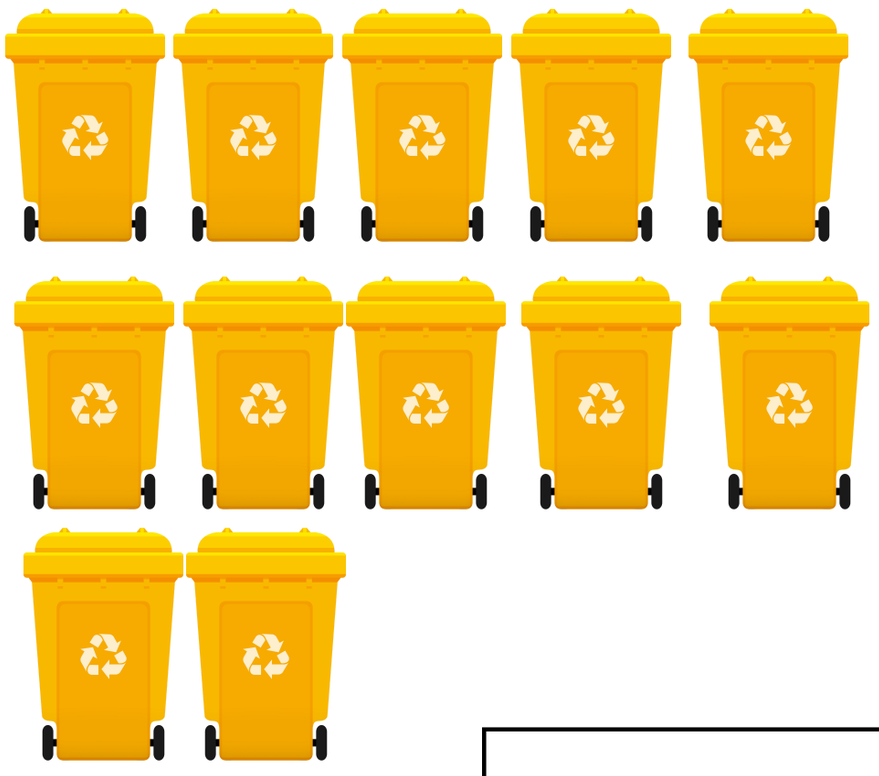

12

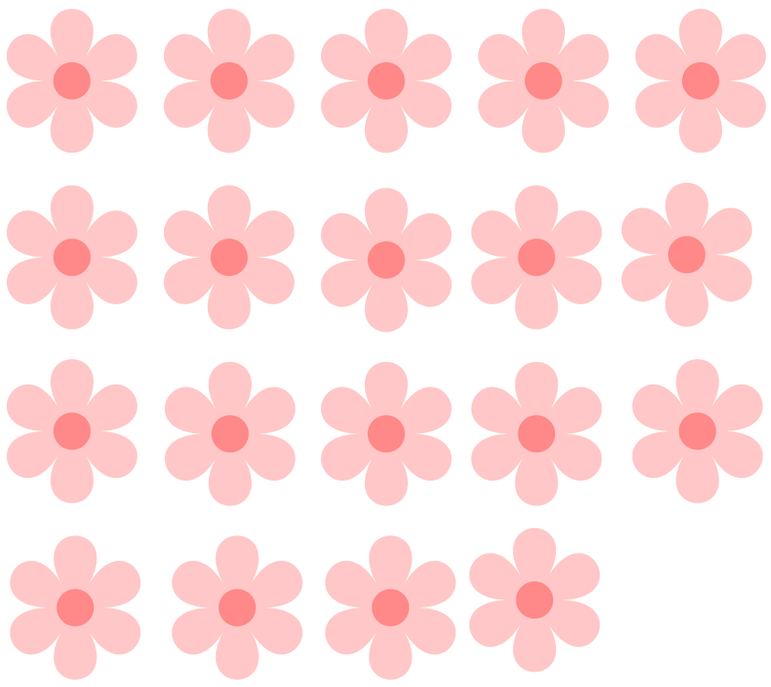

19

Count to 20 - Solutions

How many items do you see in each box? Write the number.

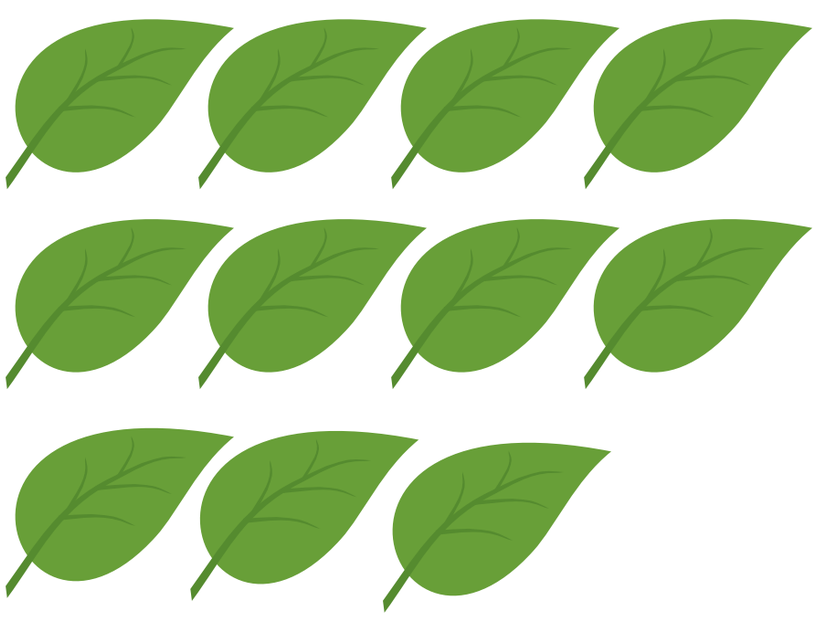

11

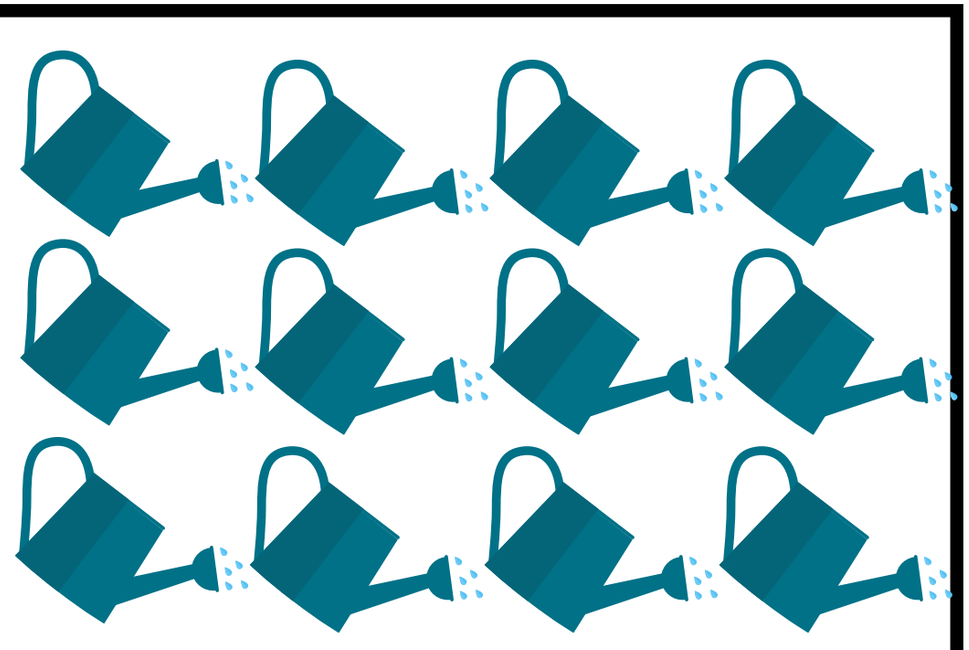

12

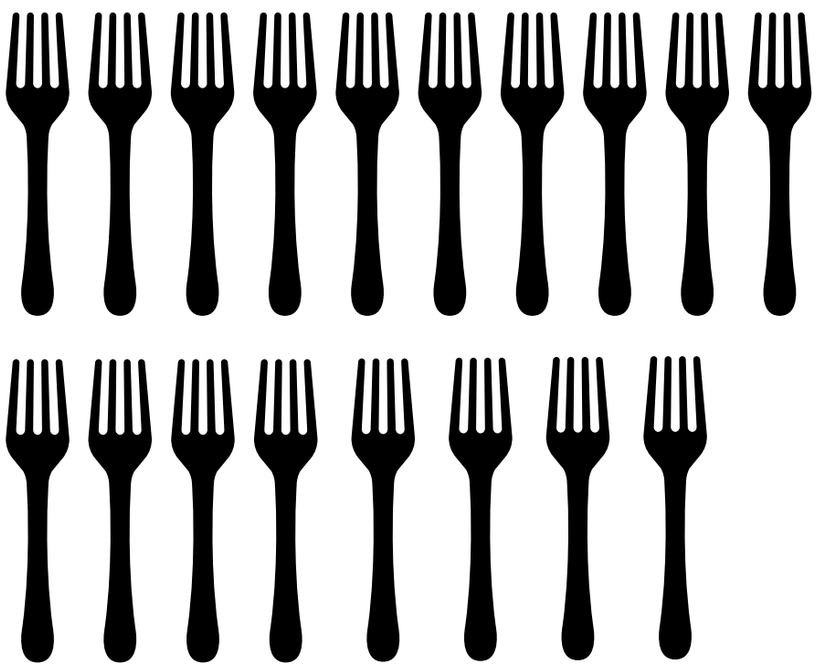

18

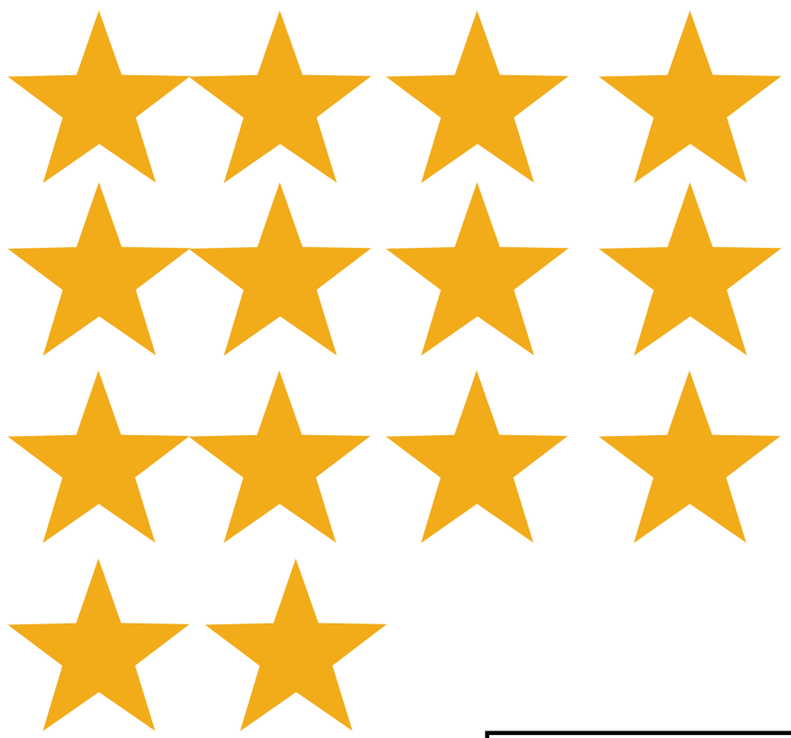

14

Count to 20 - Solutions

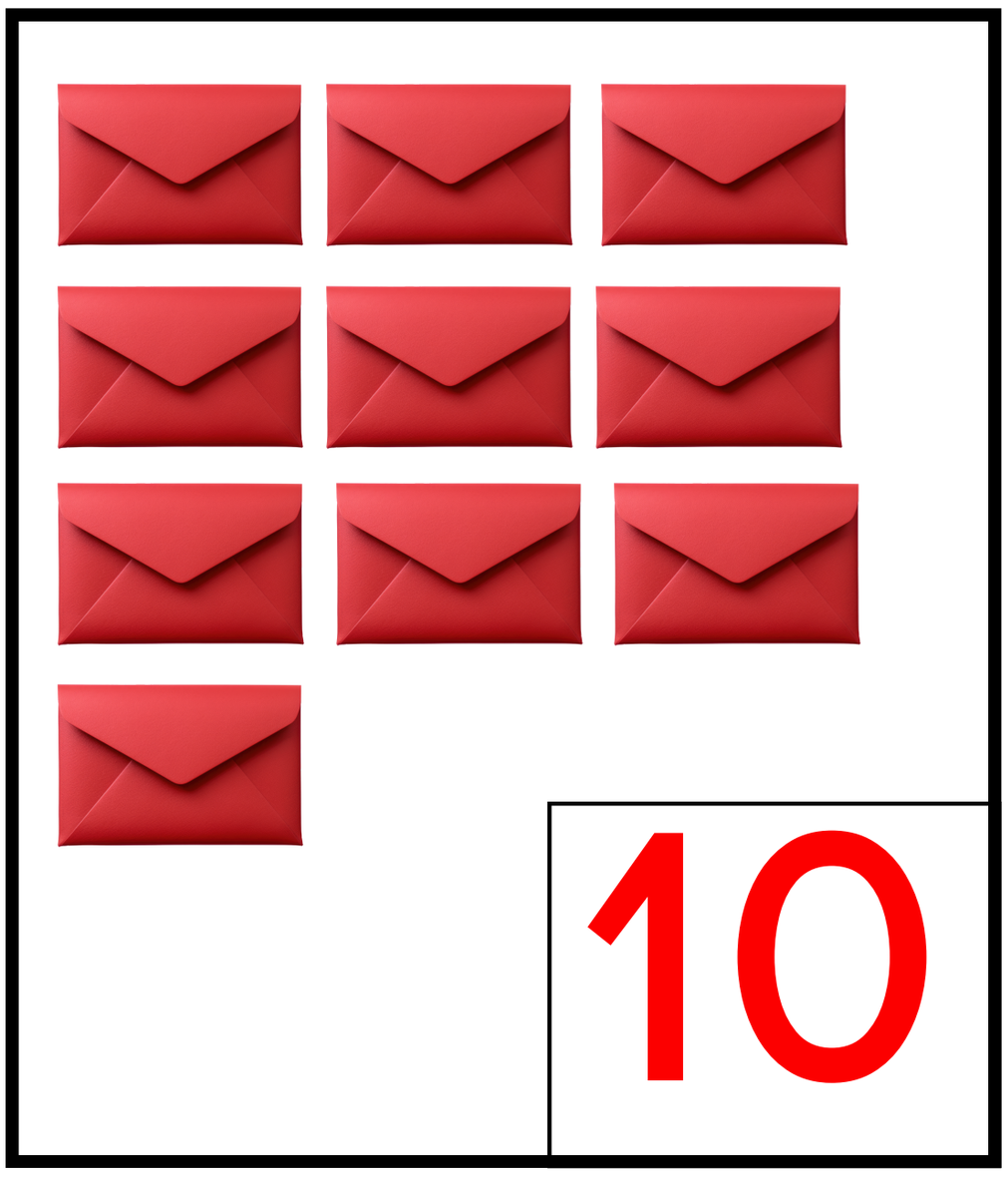

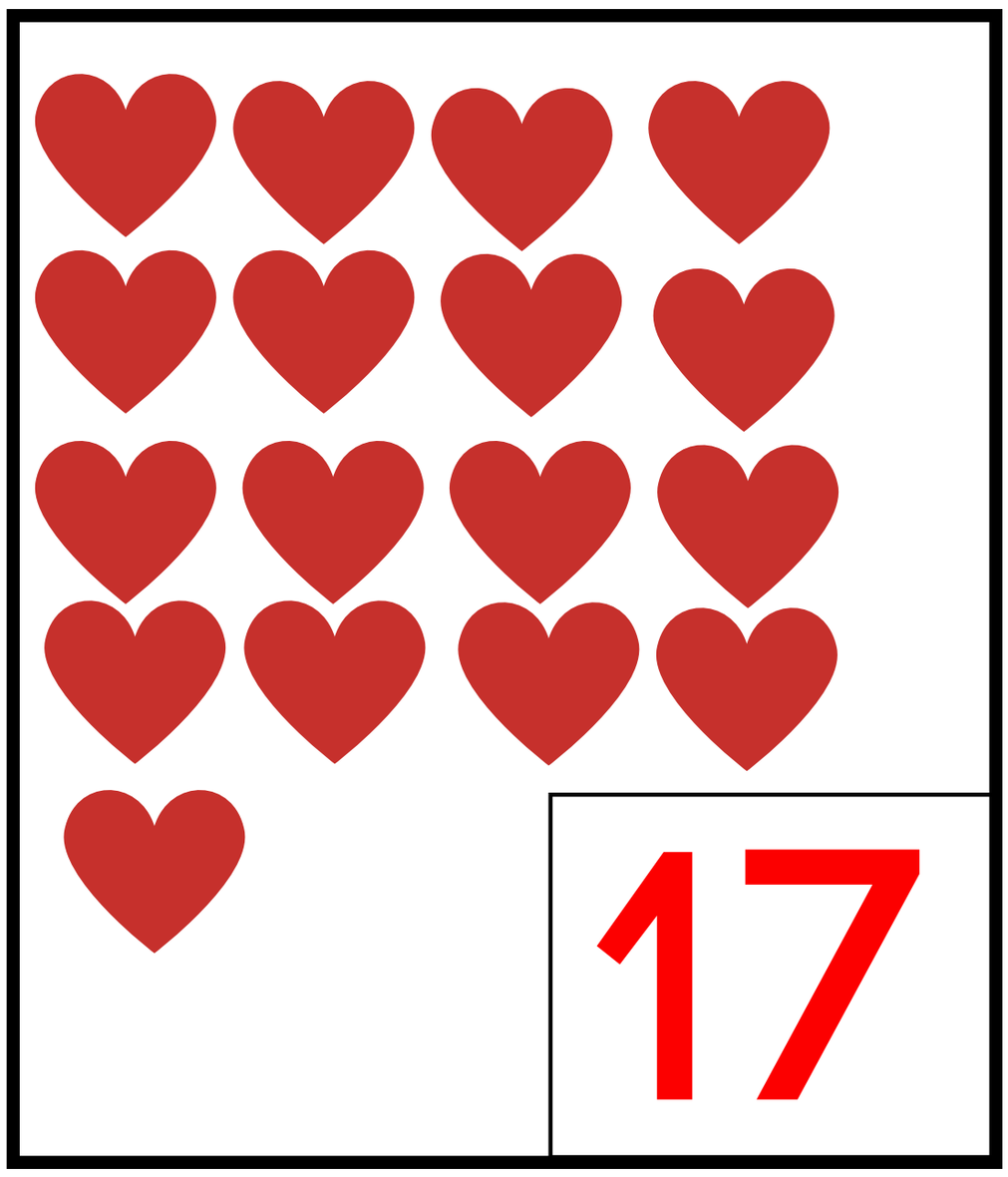

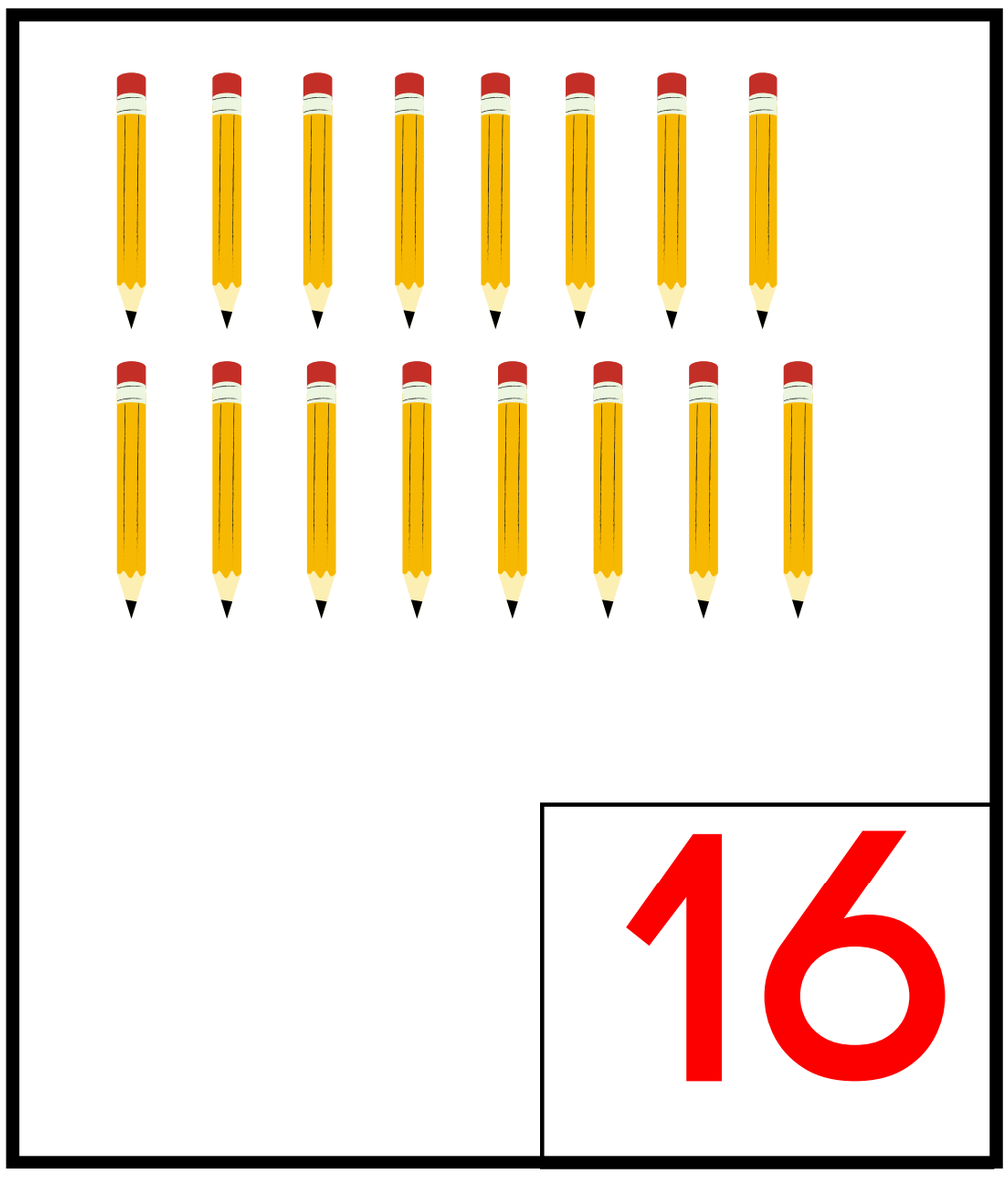

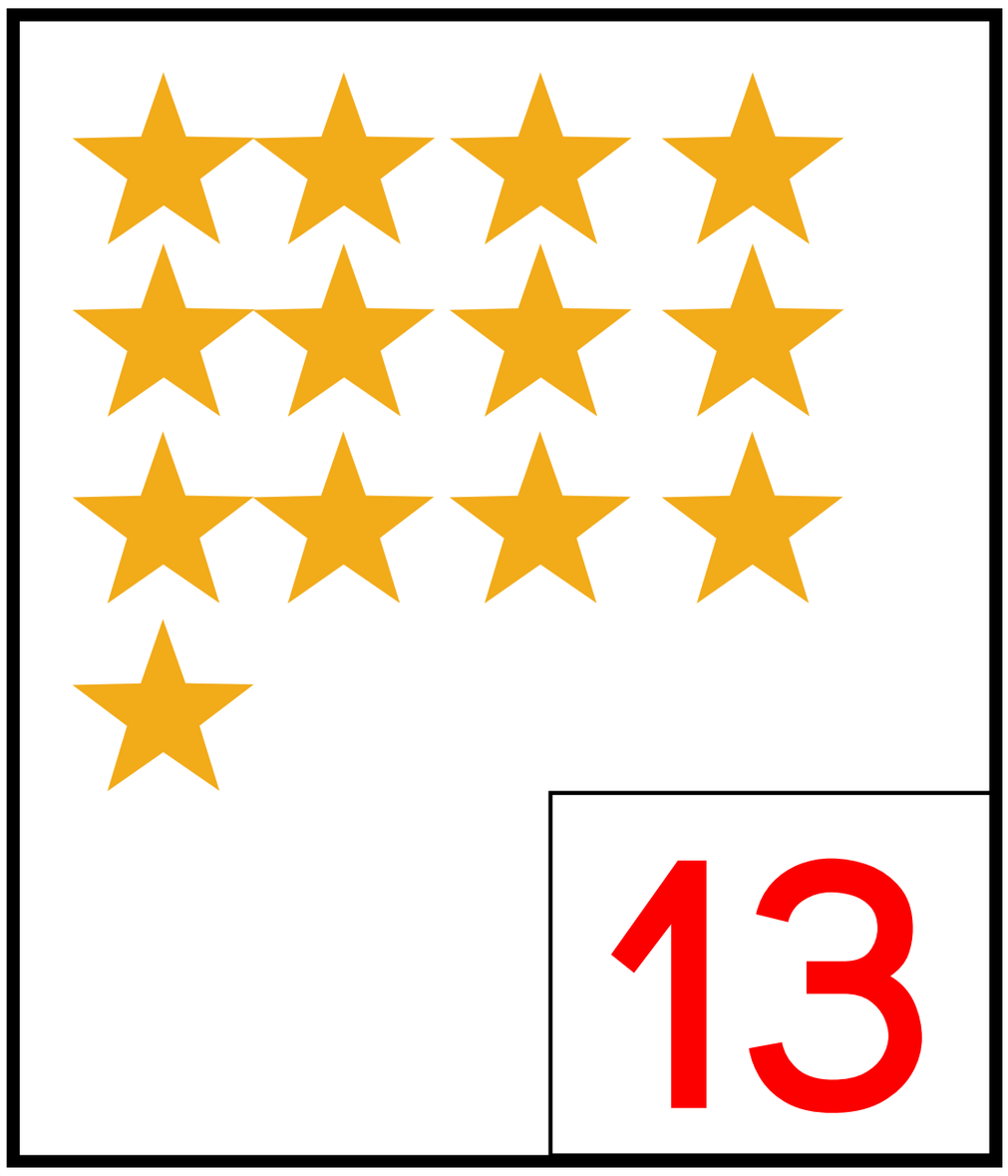

How many items do you see in each box? Write the number.