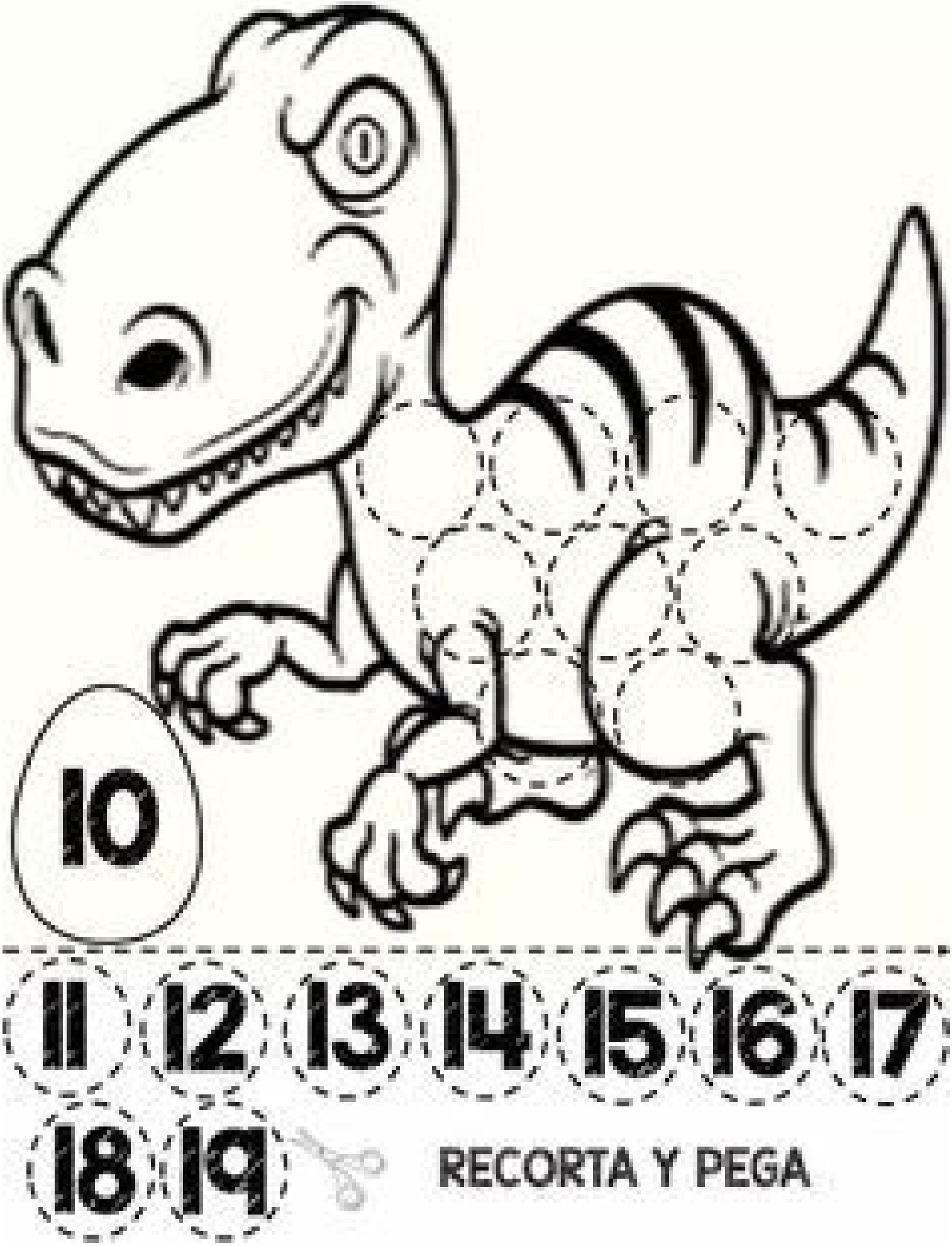
10
11
12
13
14
15
16
17
18
19
RECORTA Y PEGA

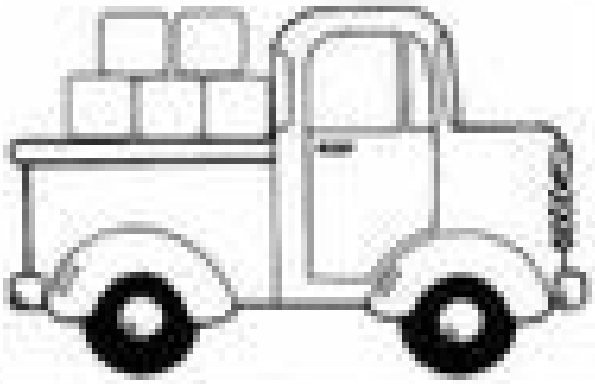

2	6	4	5

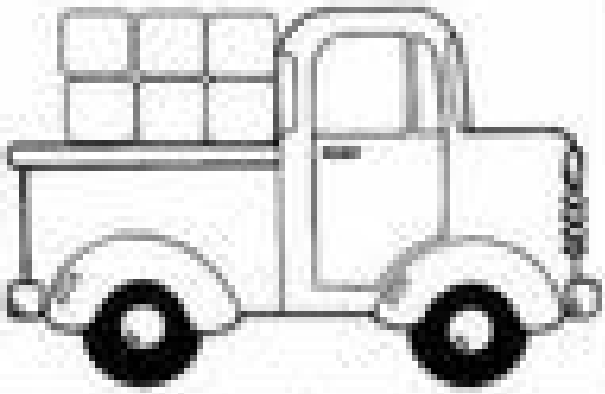

4	1	5	6

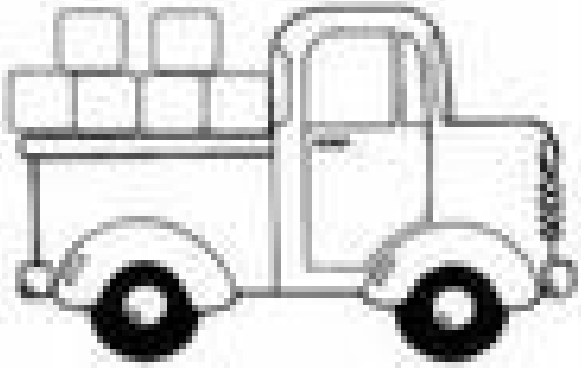

8	6	7	5

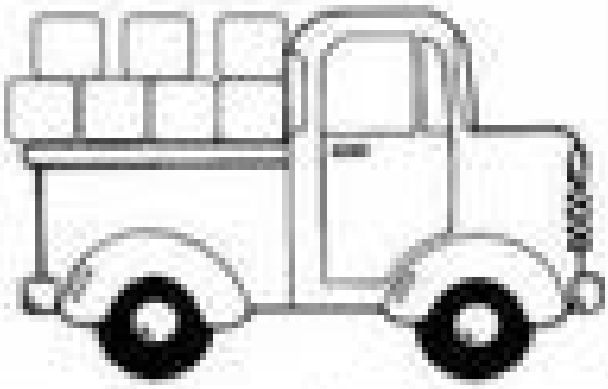

4	7	8	6

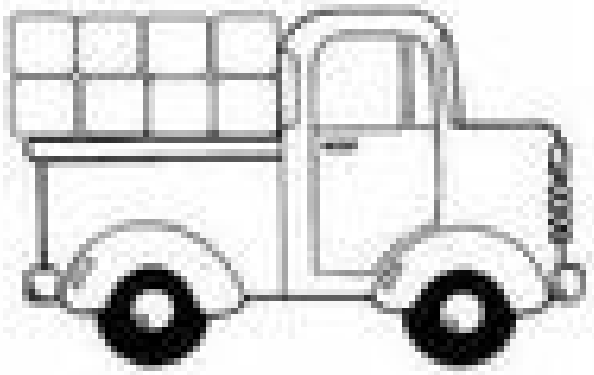

9	10	8	7

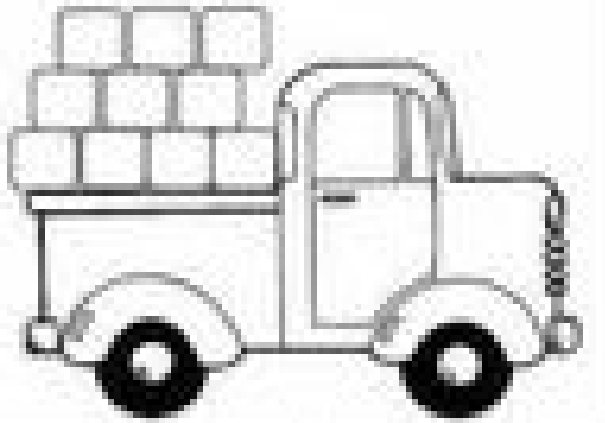

8	6	10	7

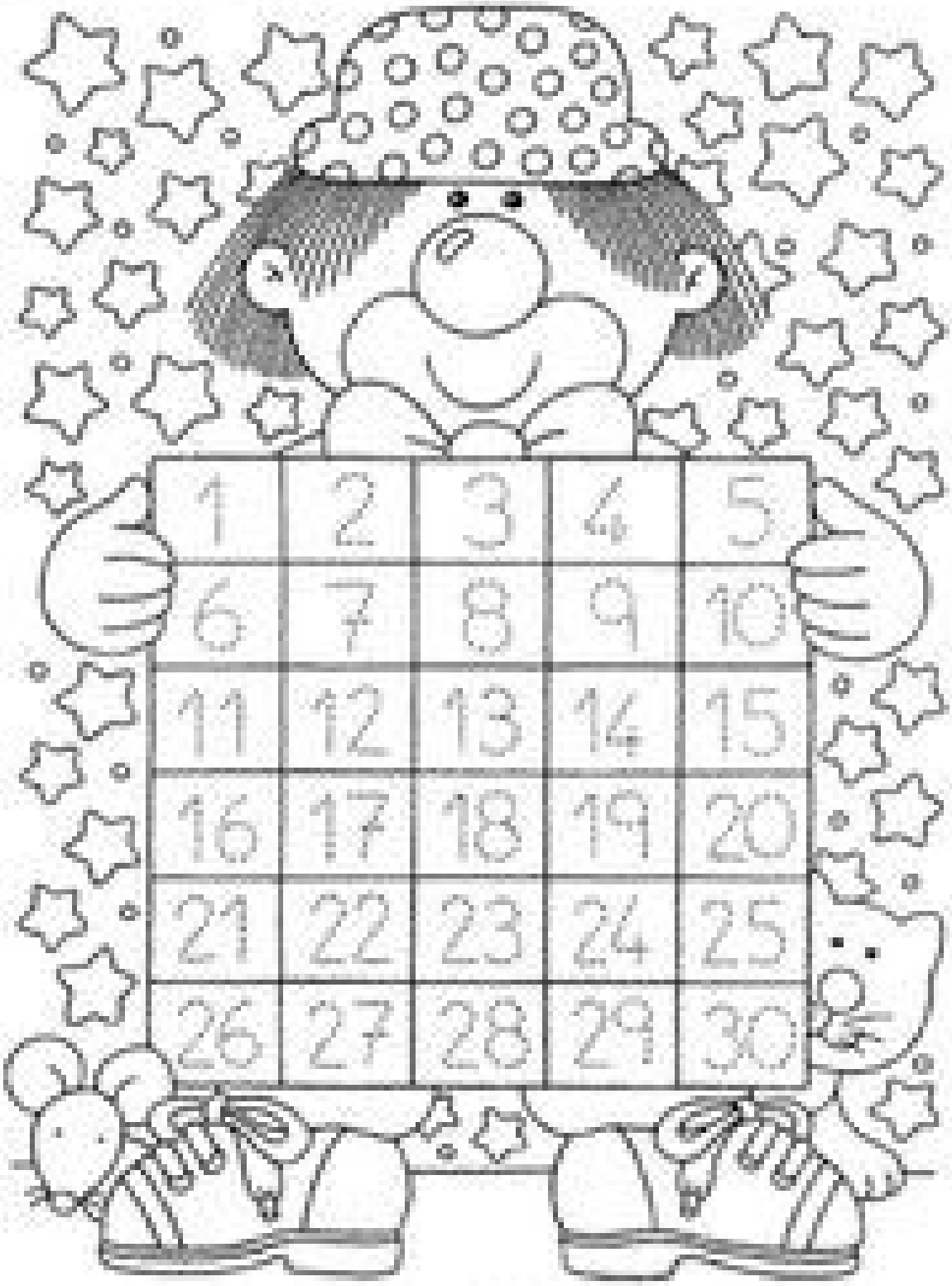

- DELINEA CON DISTINTOS COLORES LOS NÚMEROS DEL CARTEL.
- ¿TE ANIMAS A LEERLOS MIENTRAS LOS ESCRIBES?
- EL NÚMERO MÁS GRANDE DEL CARTEL ES EL _____.

ANIMALINÚMEROS

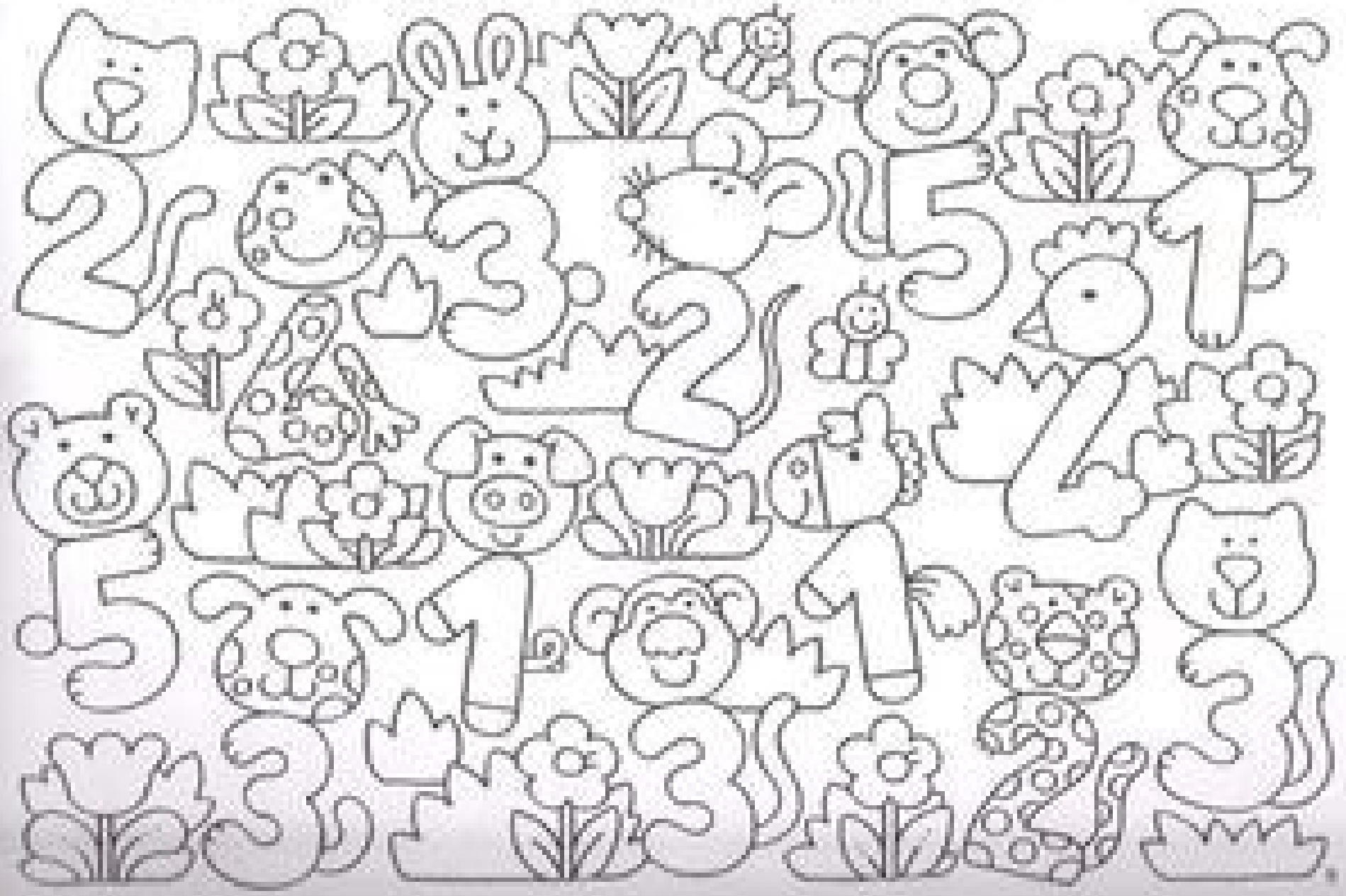

BUSCA Y COLOREA LOS NÚMEROS ESCONDIDOS EN ESTE DIBUJO. USA EL MISMO COLOR PARA LOS NÚMEROS REPETIDOS.
COLOREA LA IMAGEN COMO MÁS TE GUSTE. ¿QUÉ NÚMERO APARECE MÁS VECES?

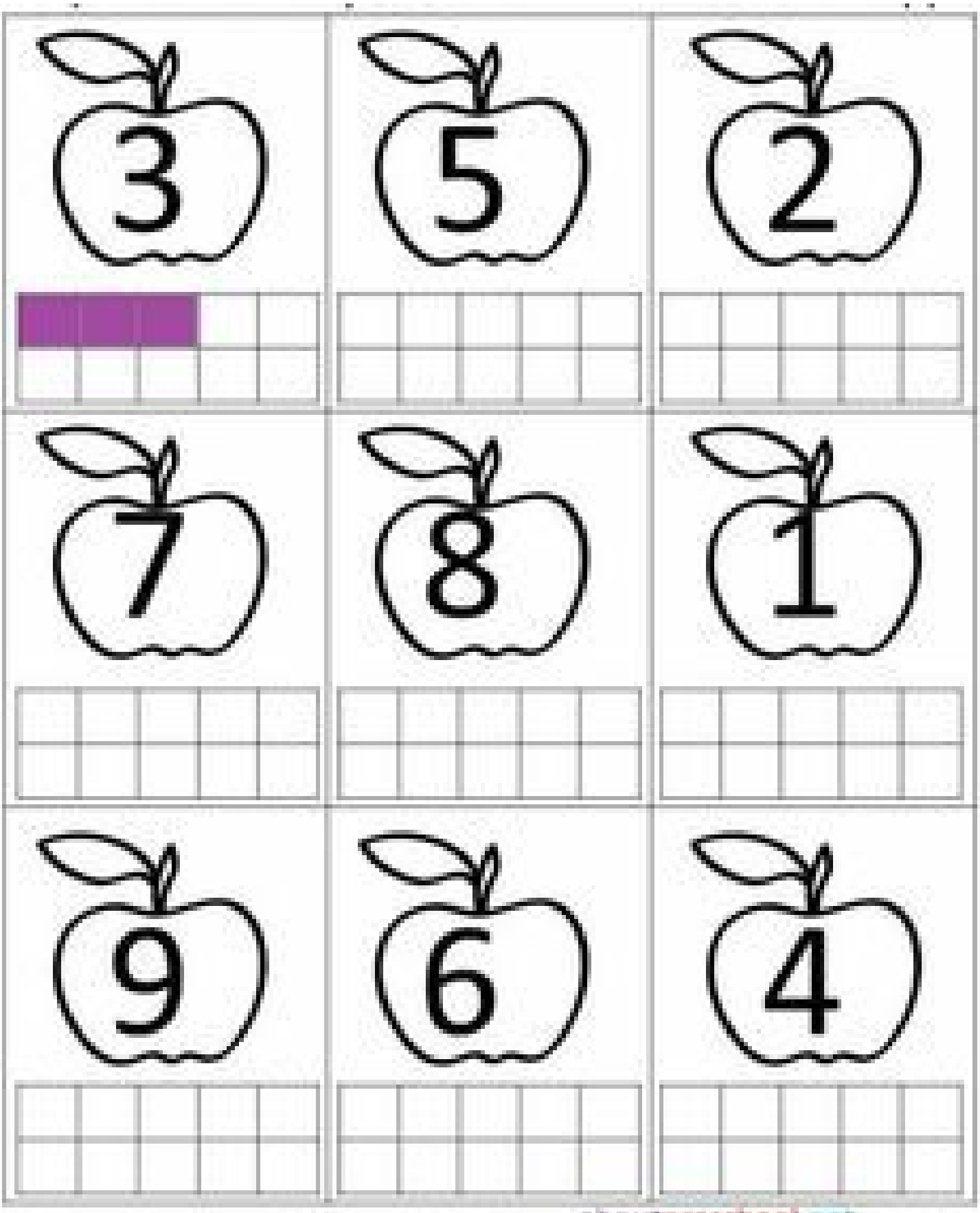

aboutpreschool.net

Colorear la cantidad de cuadros indicado en cada manzana

Kleur evenveel potloden

5	
2	
7	
1	
9	
3	
6	
8	

www.juffmarije.nl

ESCOLA _____

NOME: _____

DATA: ____/____/_____

PINTANDO E REPRESENTANDO

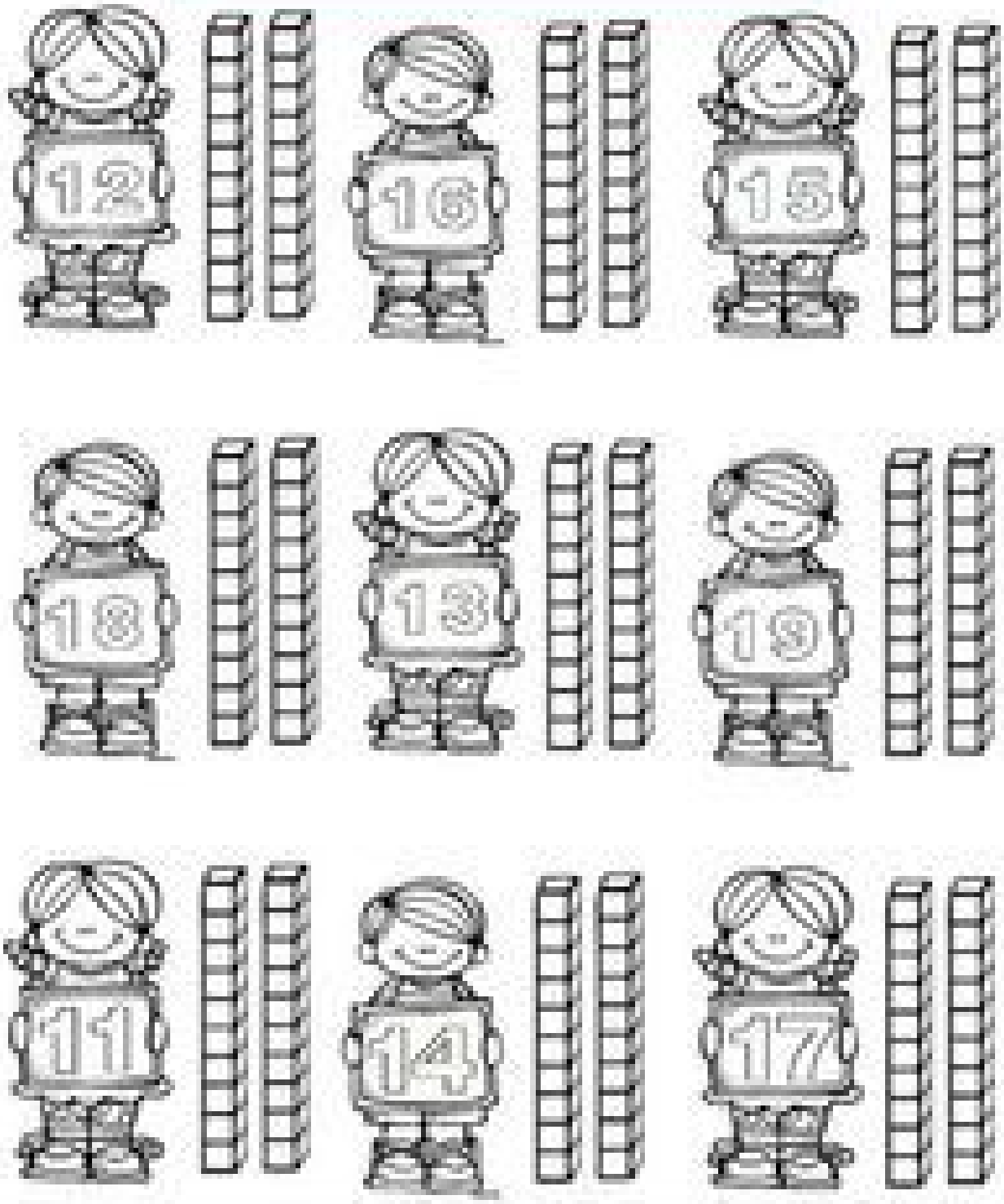

Familia del 20

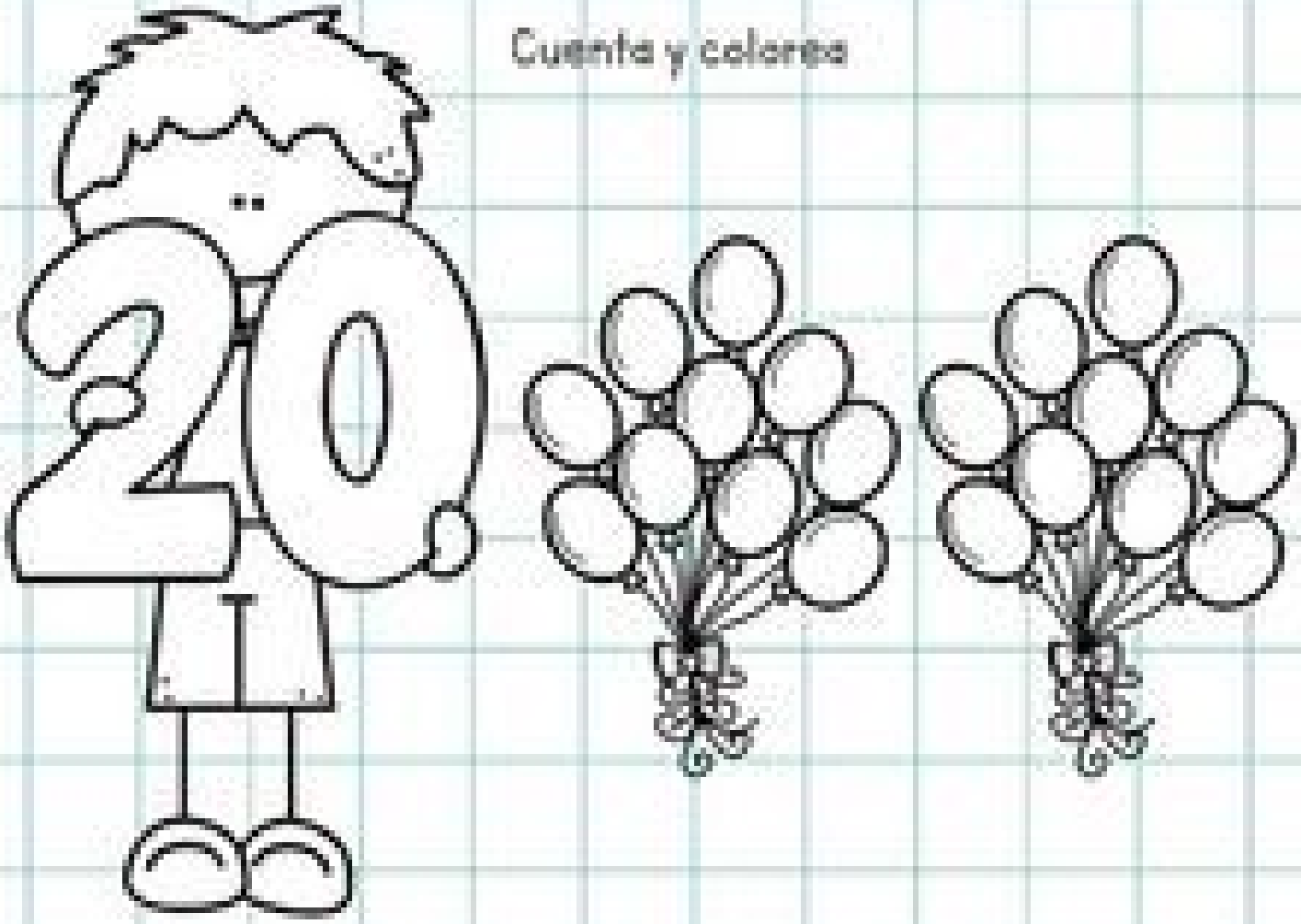

Cuenta y colorea

20 - 21 - 22 - 23

24 - 25 - 26 - 27

28 - 29

Nesneleri sayalım doğru kutucuğu bulup boyayalım.

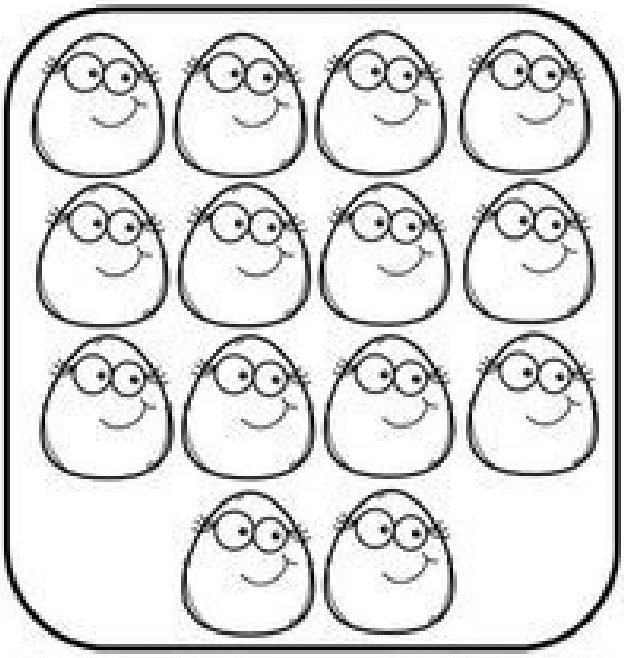

14	11	12

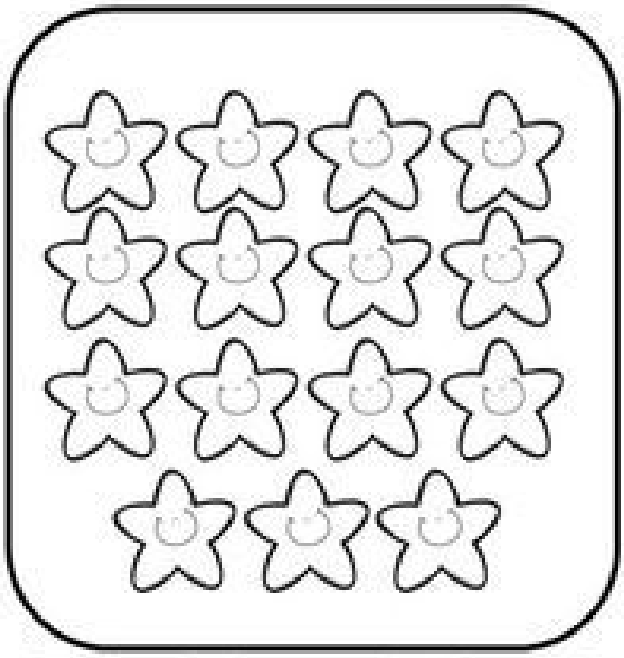

12	15	13

BÜŞRA TEACHER

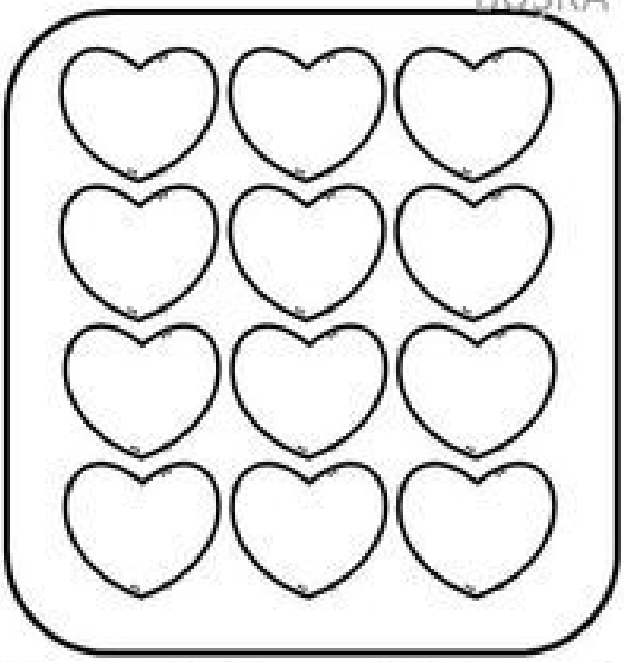

14	13	12

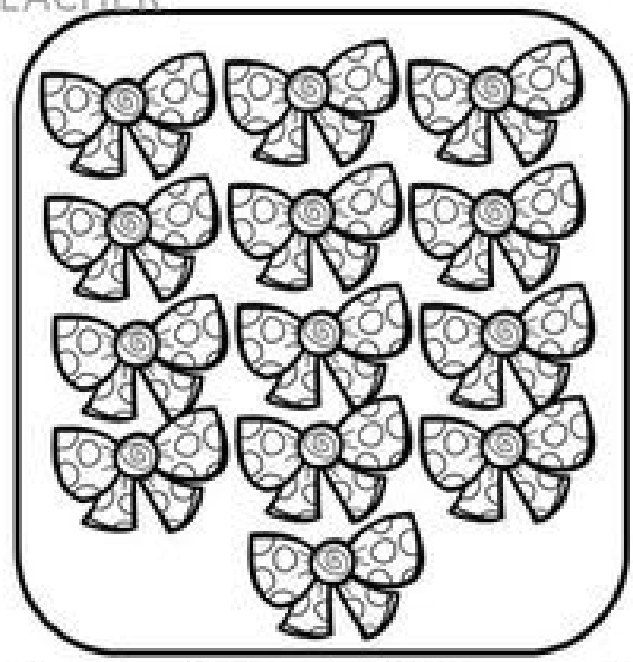

15	13	12

ninos.myinfolab.site

Elma

Tarih ..../..../2026

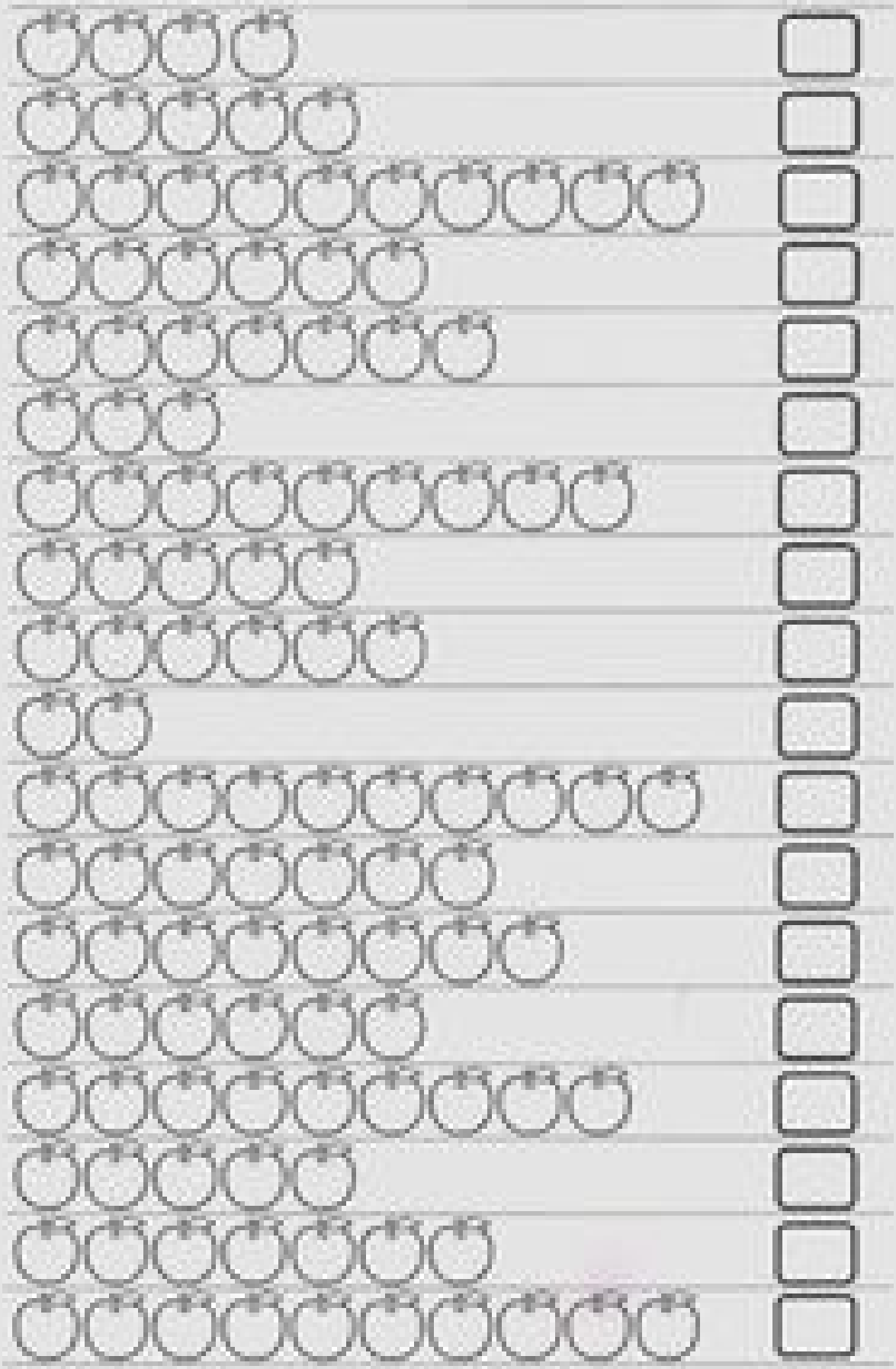

Melisa kaç tane Elma var

Elma içine sayı yaz.

kleuren op code

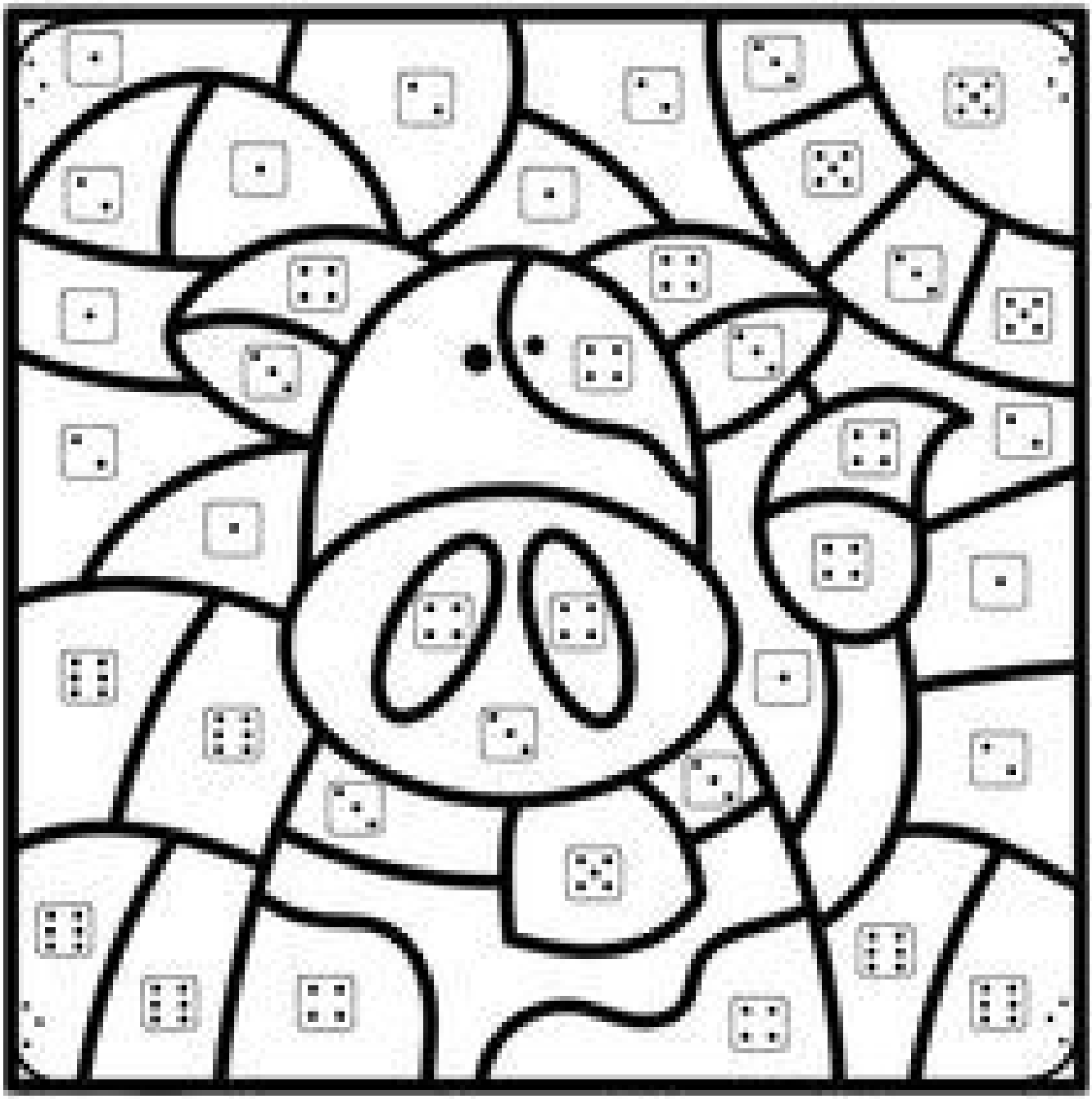

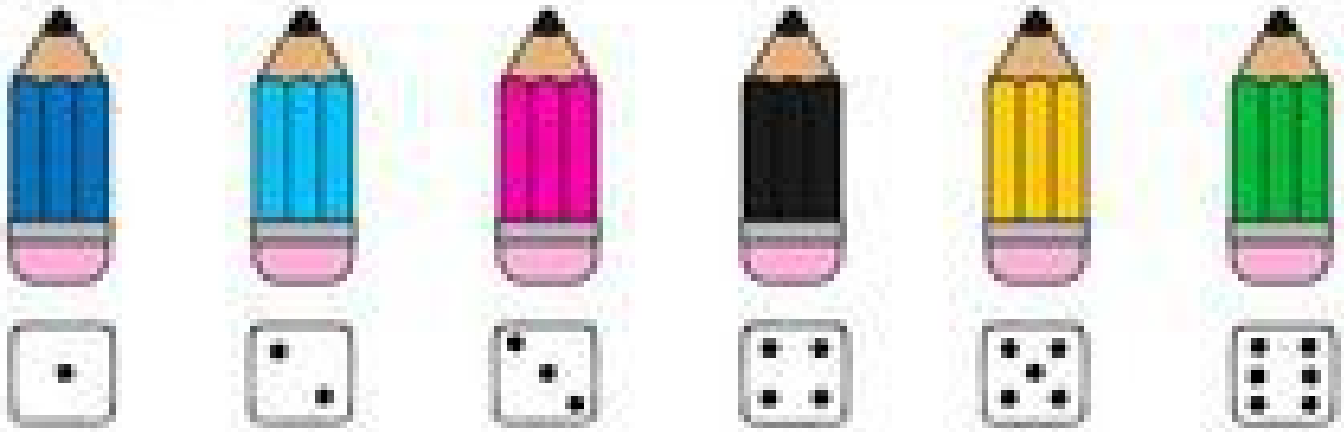

UMA CASA

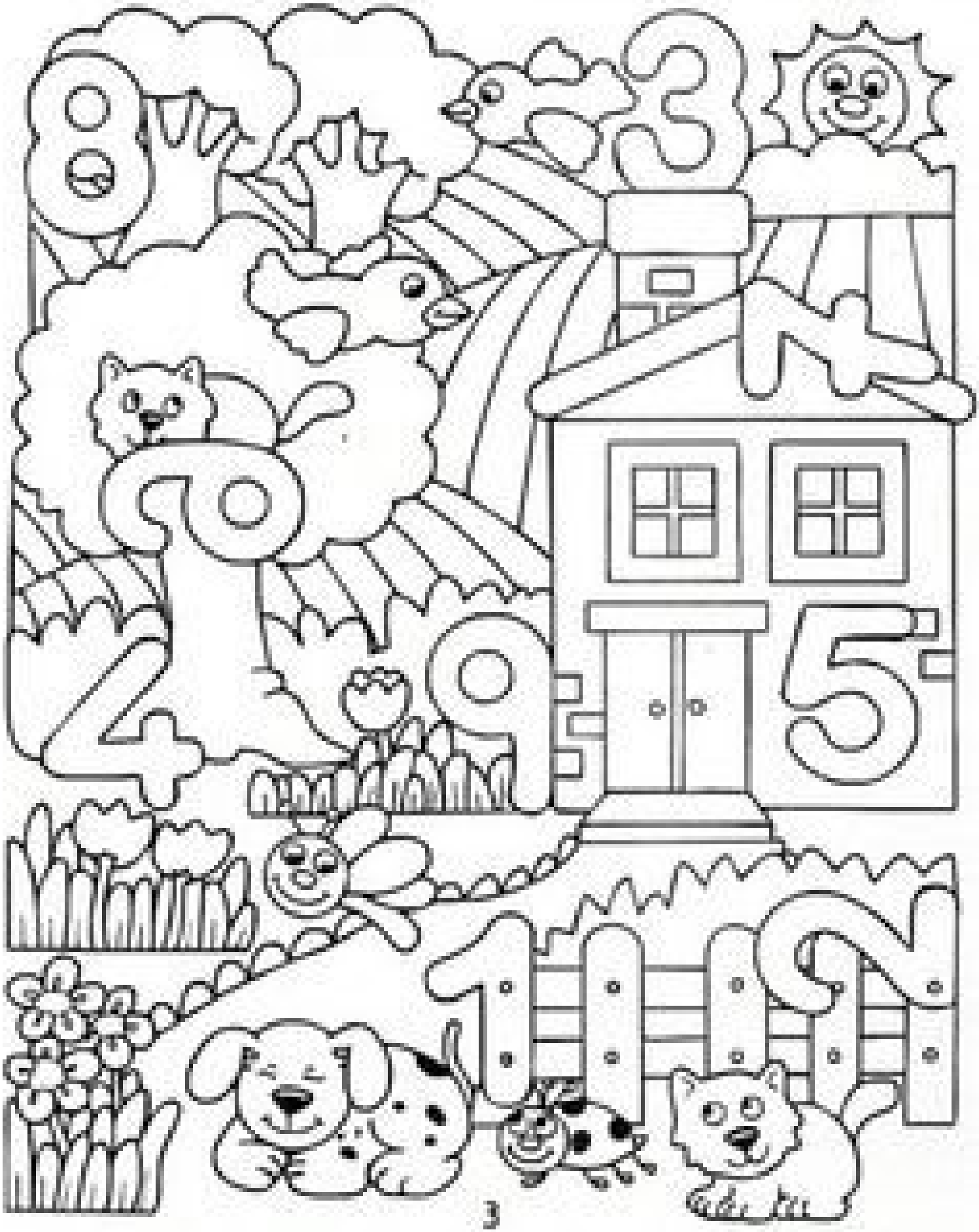

VAMOS COLORIR TODOS OS NÚMEROS ESCONDIDOS.
DIGA O NOME DE CADA UM DELES.

Write each missing number.

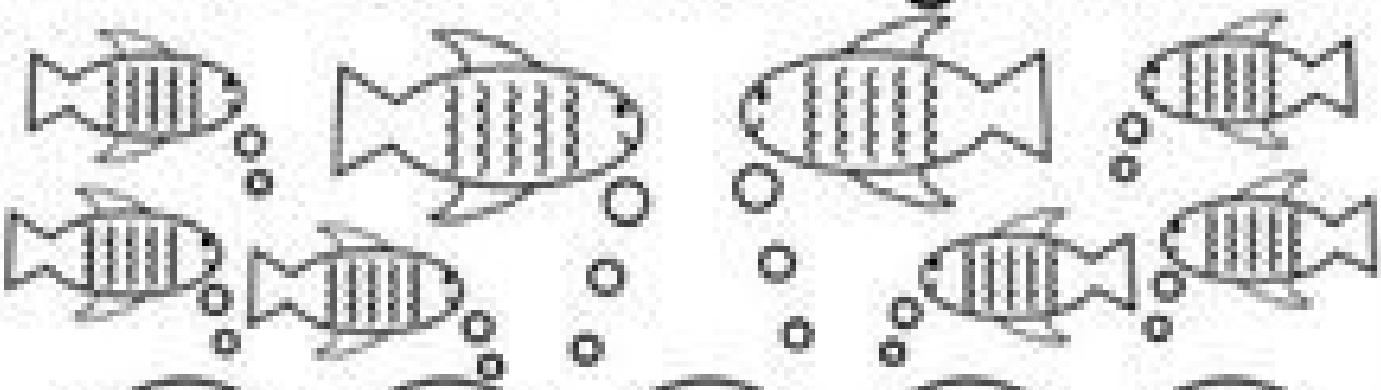

1				5
6				10
11				15
16				20
21				25
26				30

ADDITION WORKSHEET

Name: _____

Date: _____

EXAMPLE:

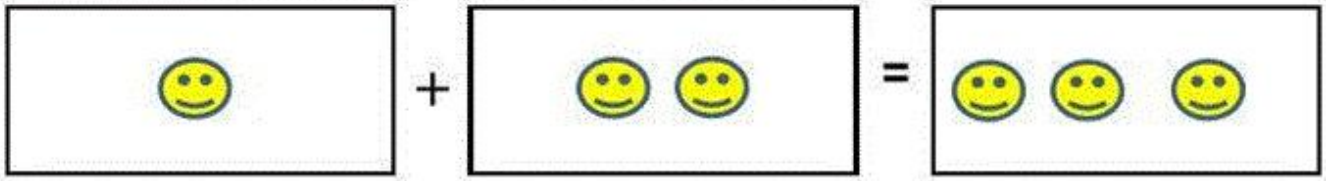

1 + 2 = 3

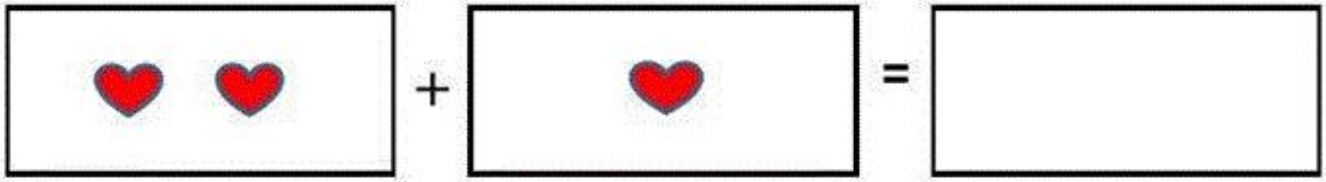

_____ + _____ = _____

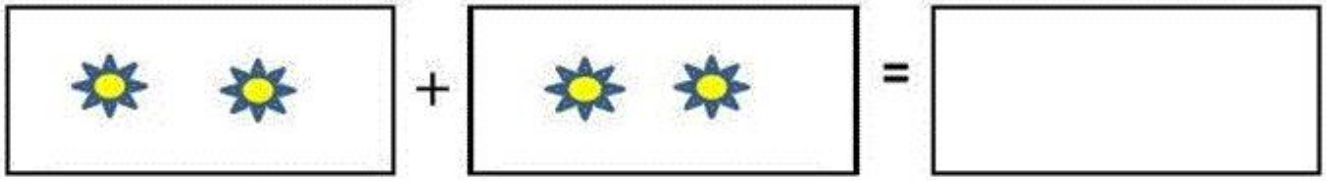

_____ + _____ = _____

7 8 9 10

4 + 5

2 + 6

3 + 4

9 + 1

1 + 6

8 + 2

2 + 7

6 + 2

4 + 4

2 + 5

6 + 4

5 + 4

3 + 7

1 + 8

5 + 3

4 + 3

NOMBRE:_____

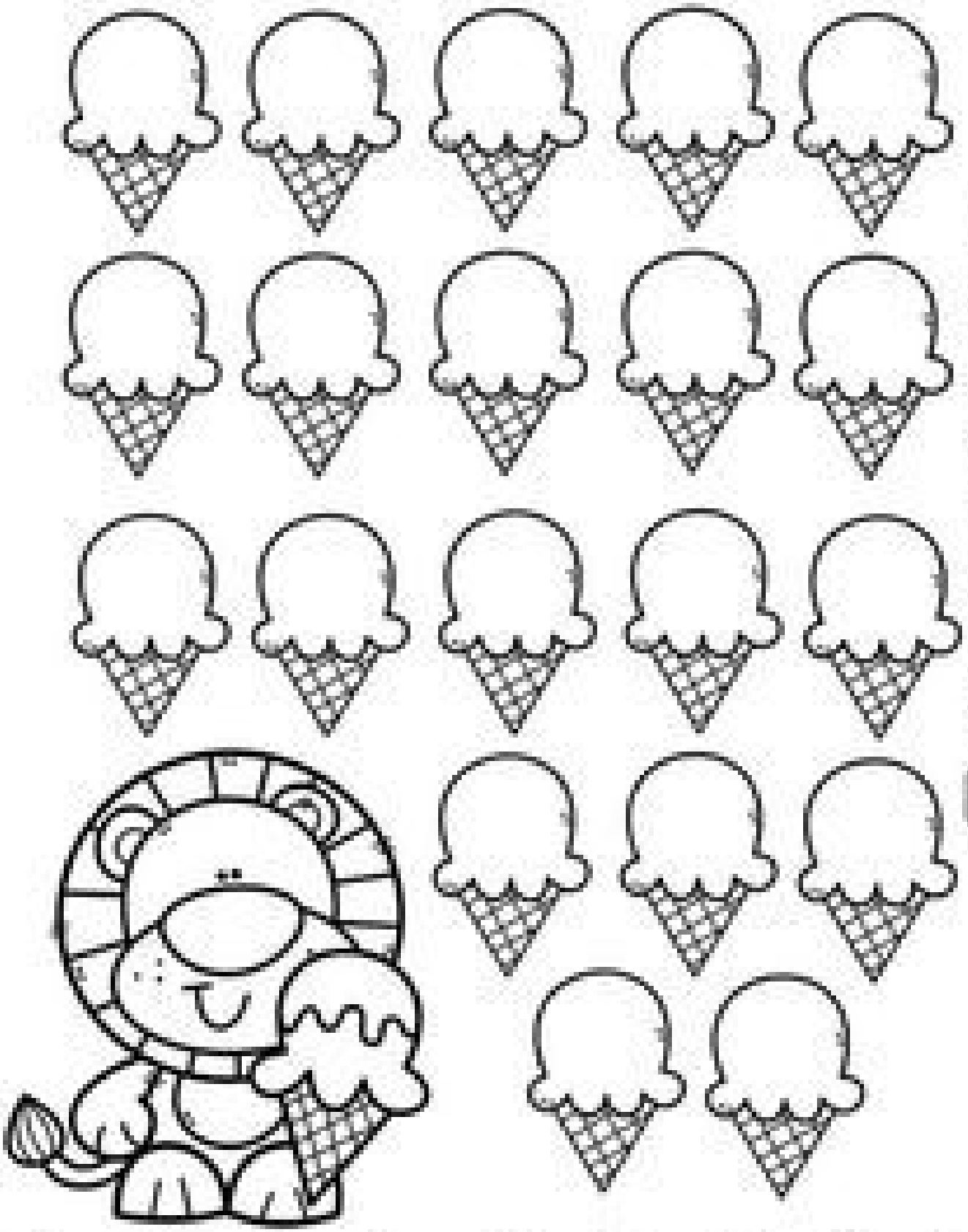

Enumera y colorea los helados del 1 al 20

Maternales Preescolar/Mira Jardanía

fundaprendizajeeducativos.com

CONOZCO LOS NÚMEROS

TRAZA

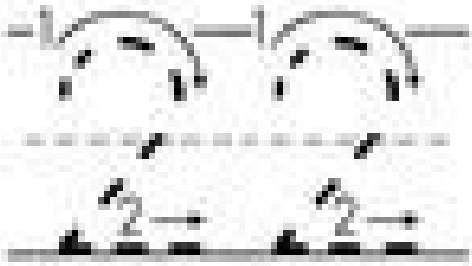

COLOREA

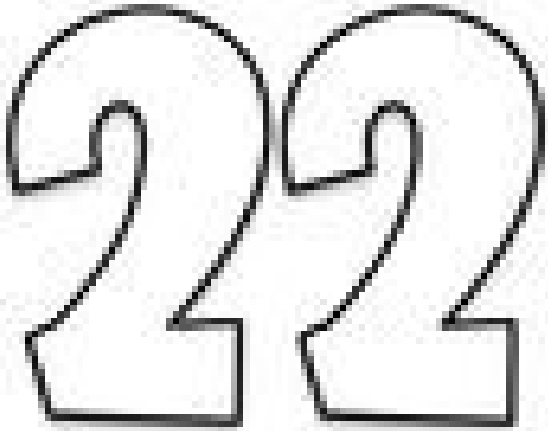

Escribe anterior y posterior

___ 22 ___

REPASA

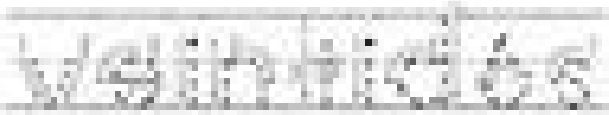

ESCRIBE

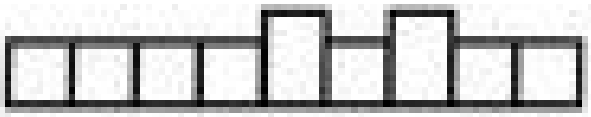

REPASA Y COLOREA

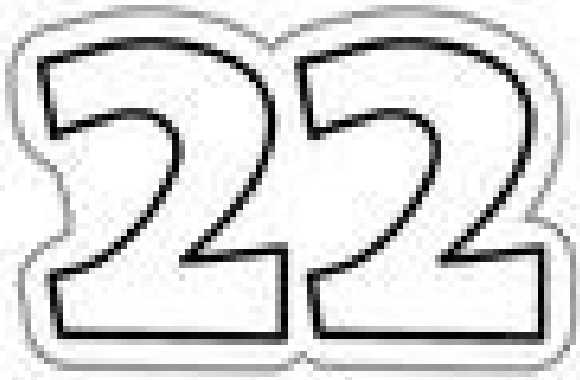

CUENTA Y MARCA

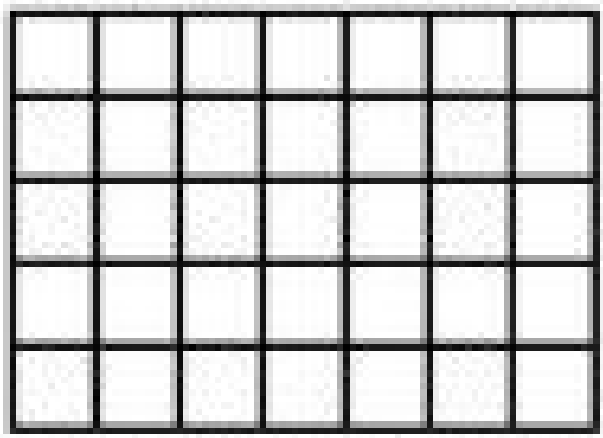

MATH WORKSHEETS

Name: _____ Grade: _____

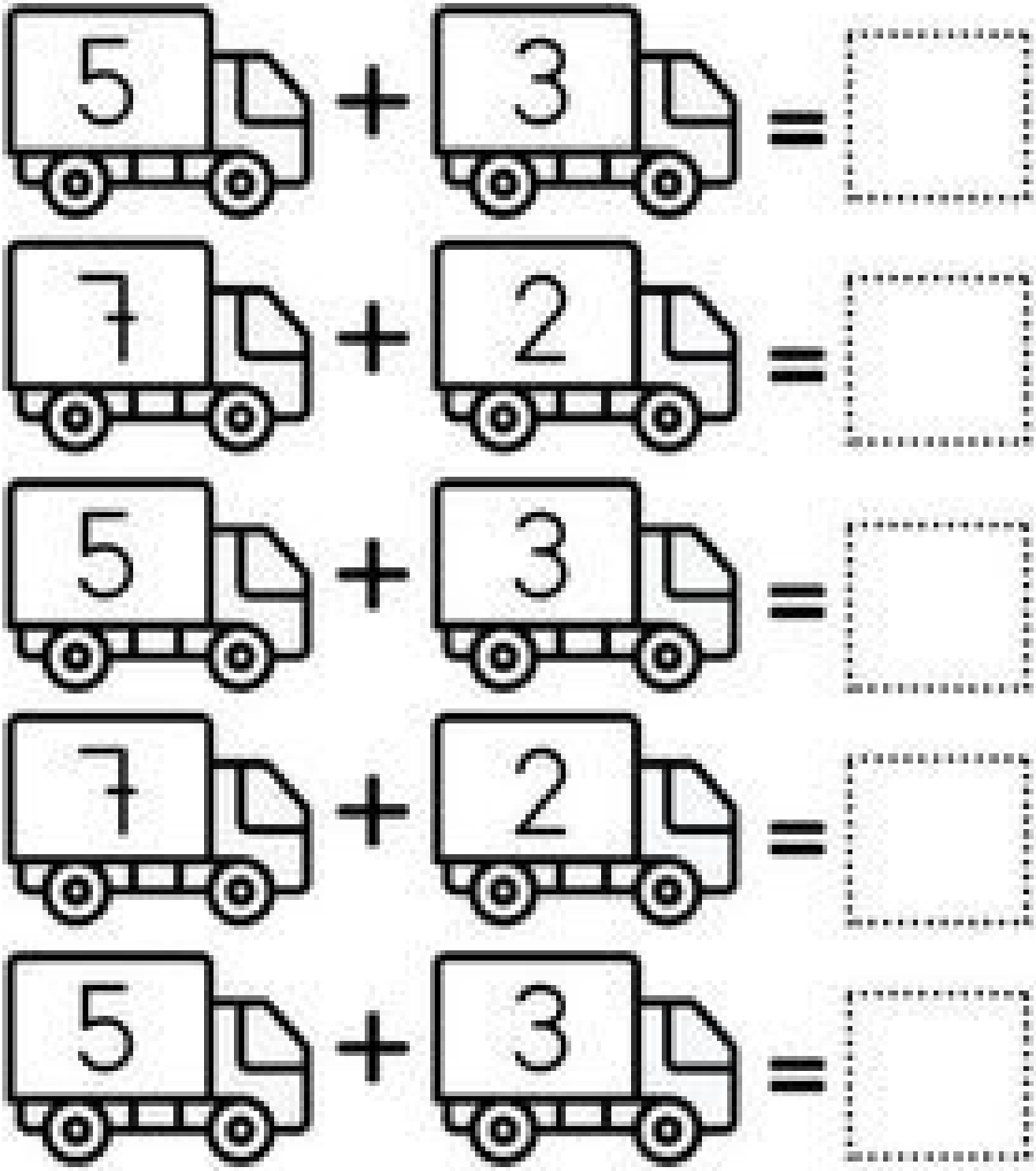

WWW.PROFERECURSOS.COM

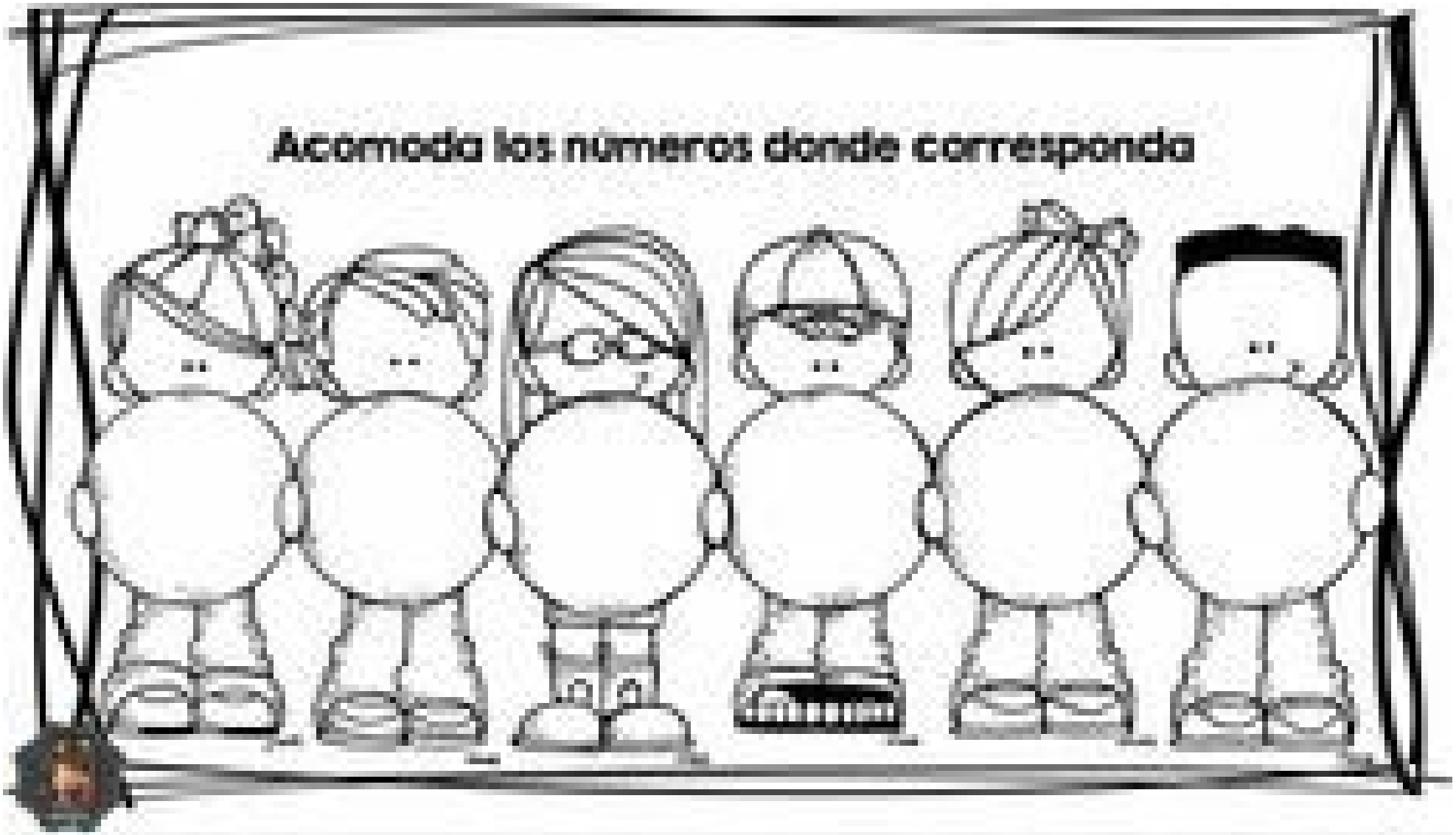

Acomoda los números donde corresponda

2 5 1 3 6 4

Nombre: _____

EL PROFE

FAMILIA DEL 10

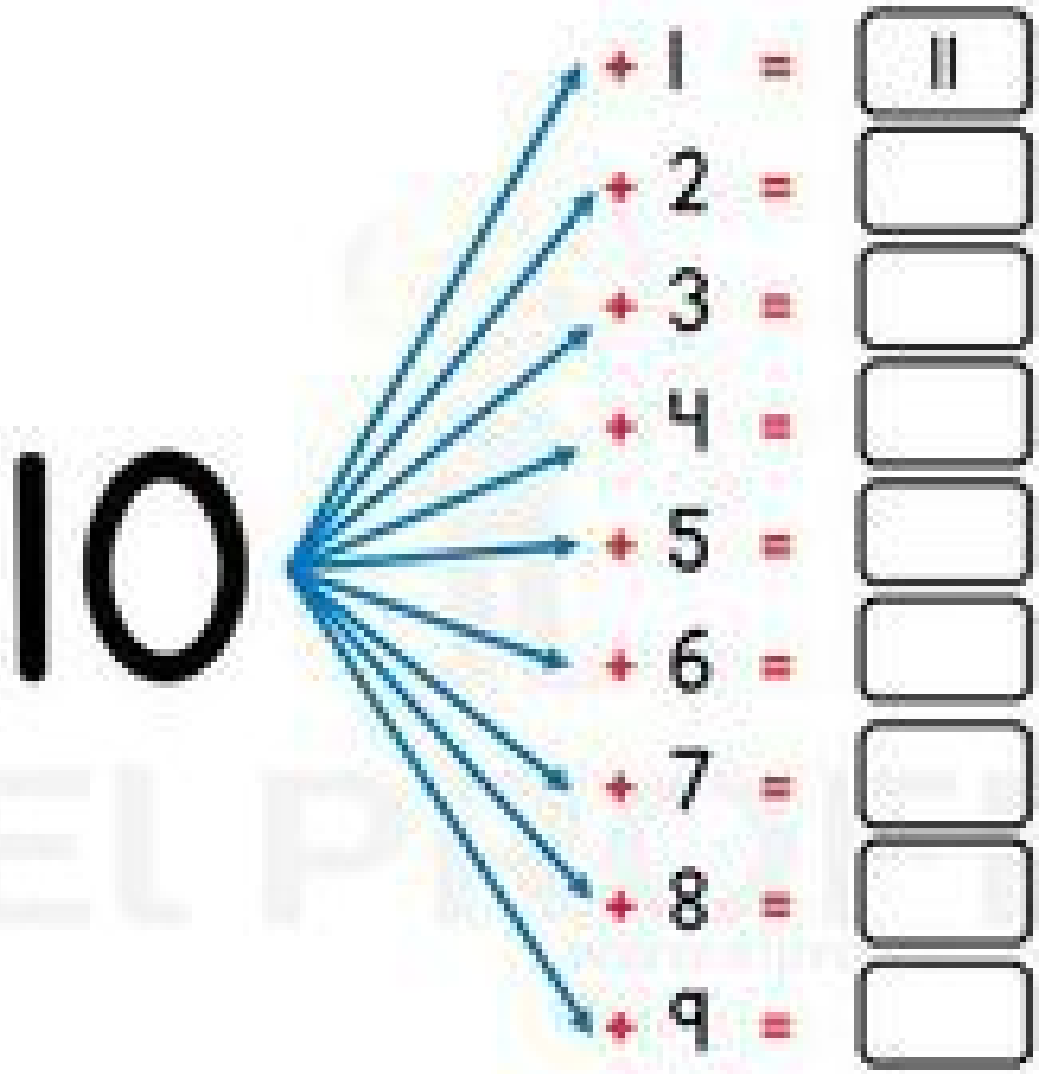

Completa según corresponde.

10									

www.elprofe20.com
Material Gratuito

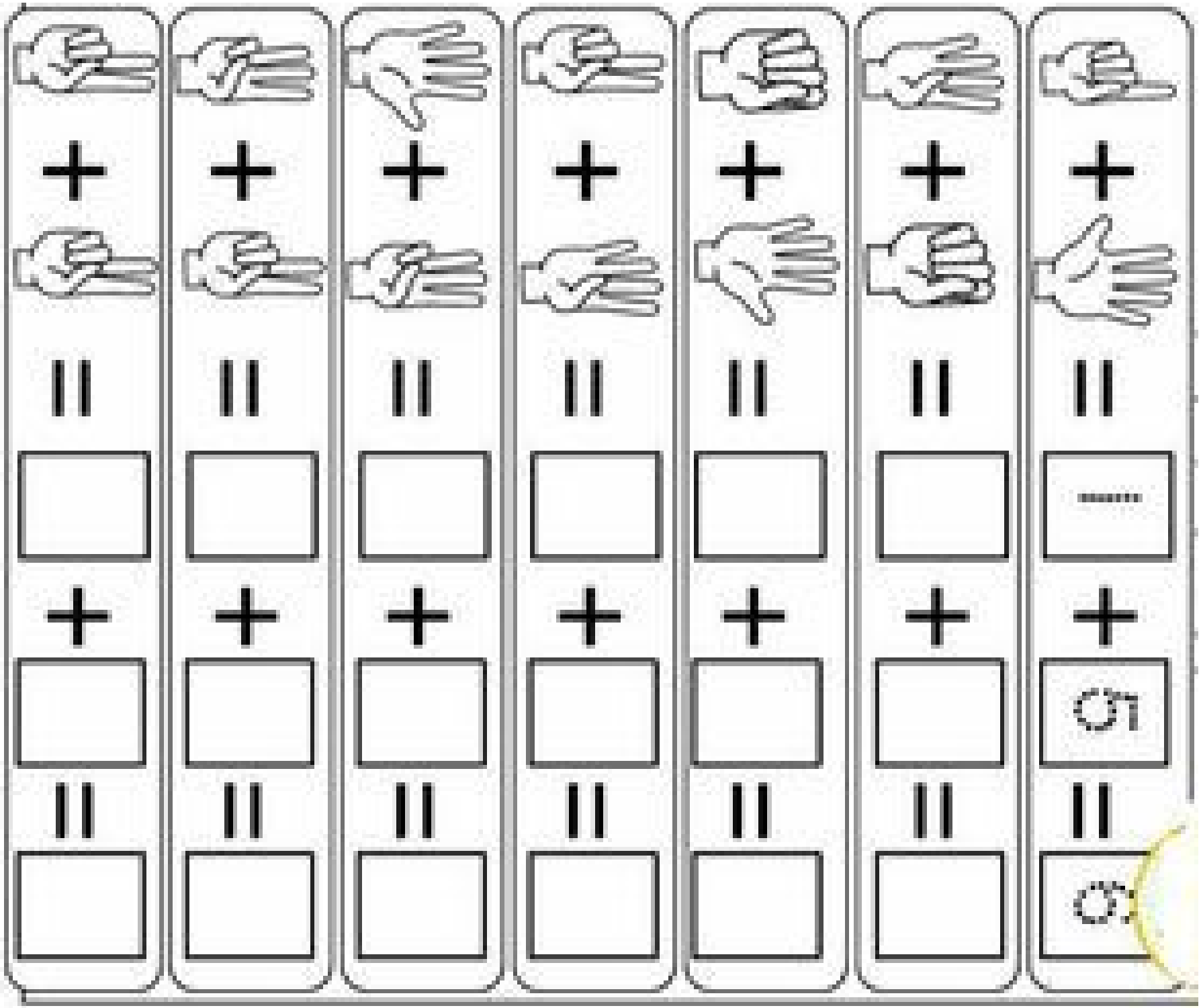
on
or

Say ve Boya

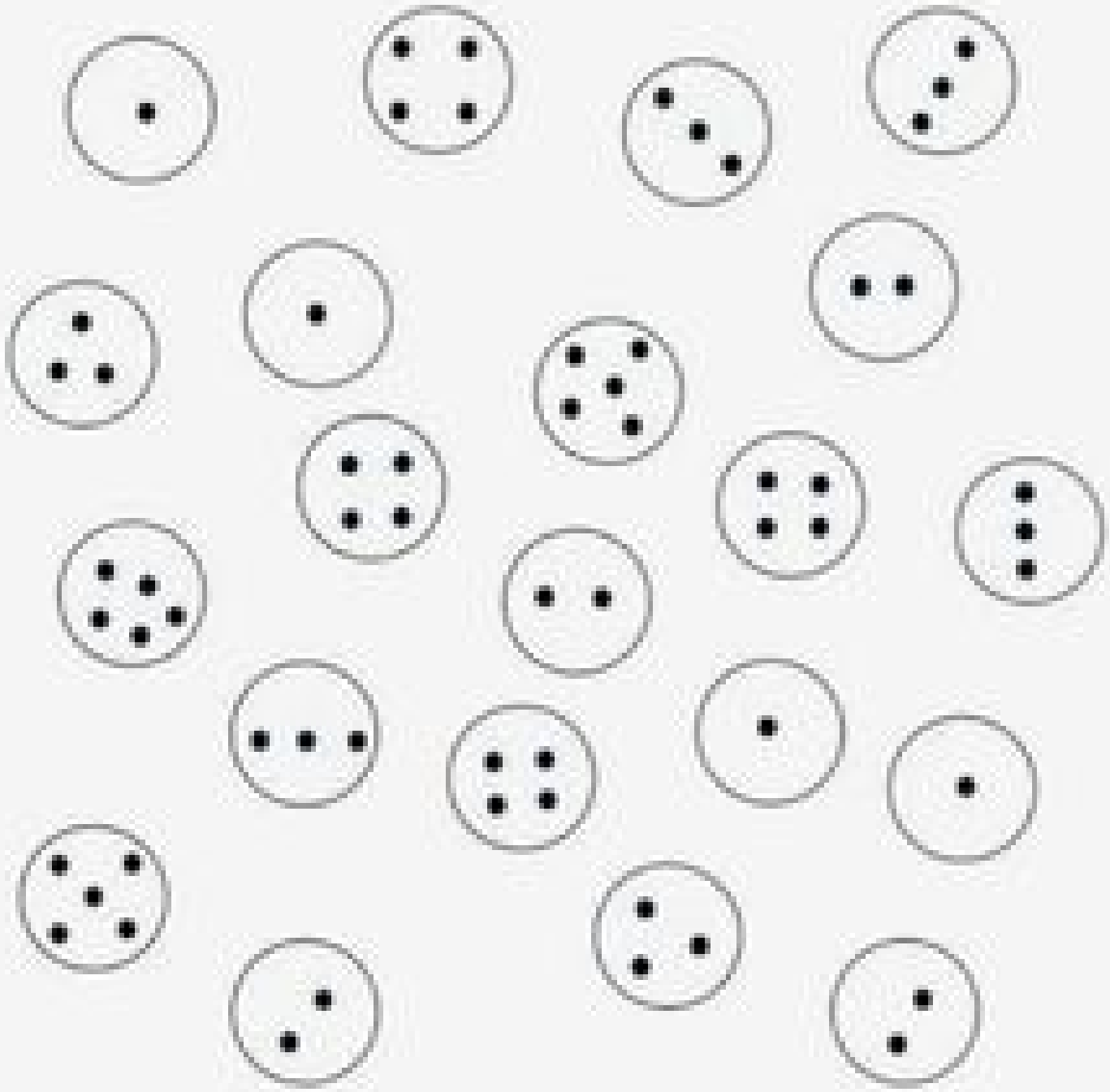

1	2	3	4	5

FAMÍLIA DOS NÚMEROS

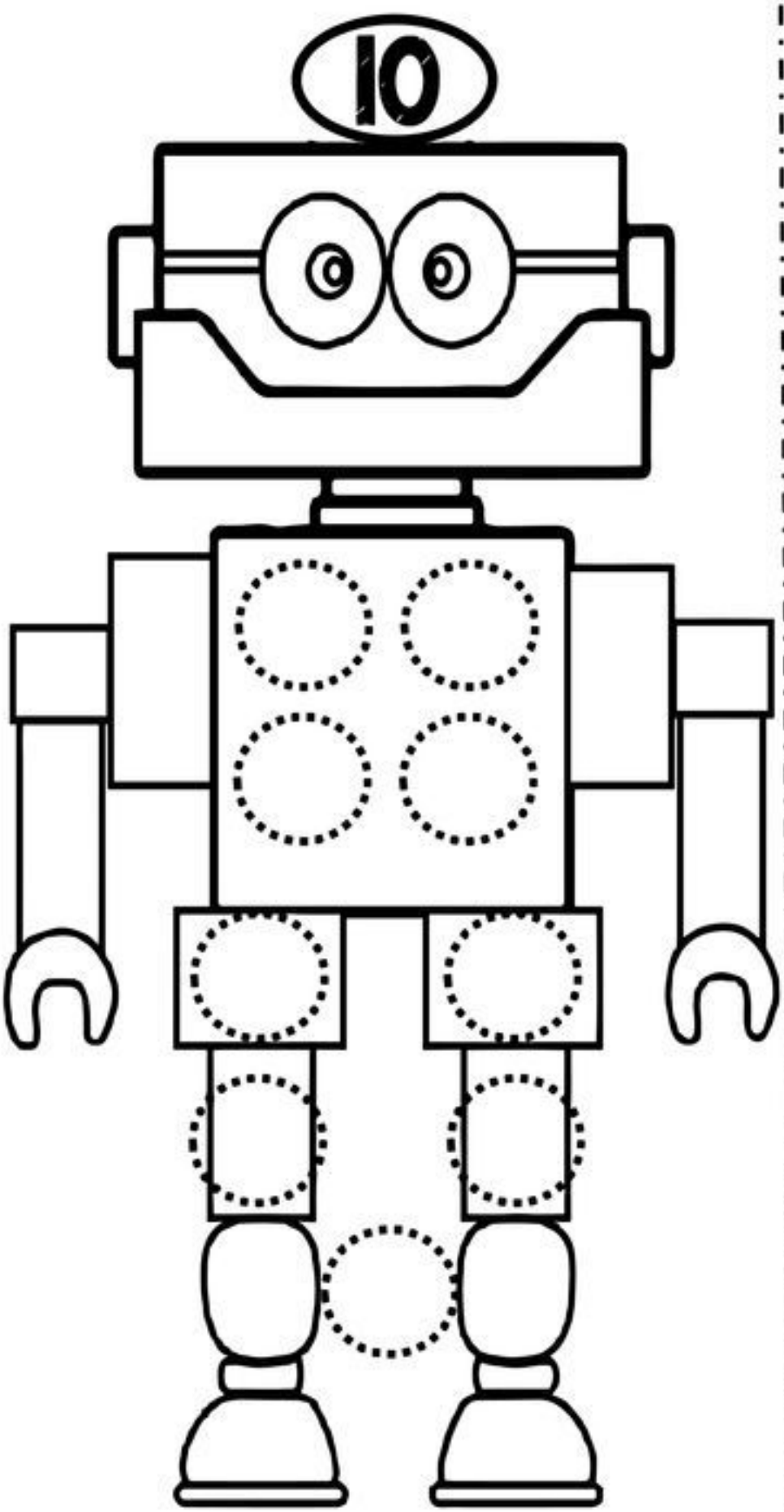

RECORTE E COLE:

11 12

13 14

15 16

17 18

19

EDUCAÇÃO E TRANSFORMAÇÃO

Name _____

The Biggest Ice Cream Cone

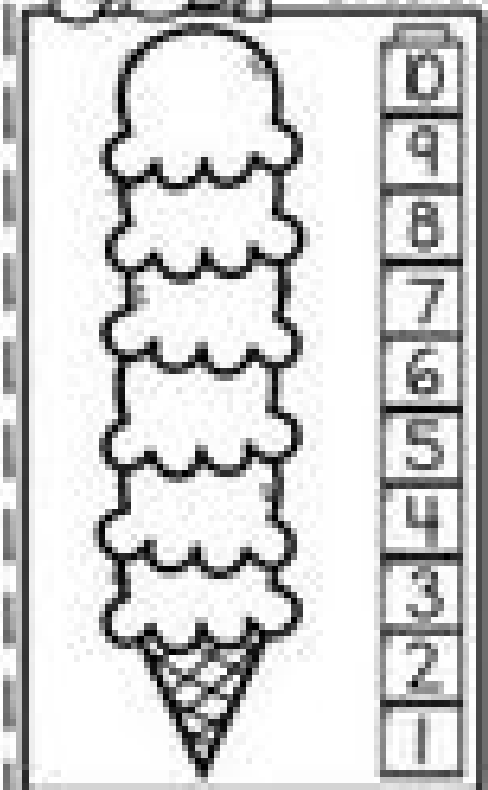

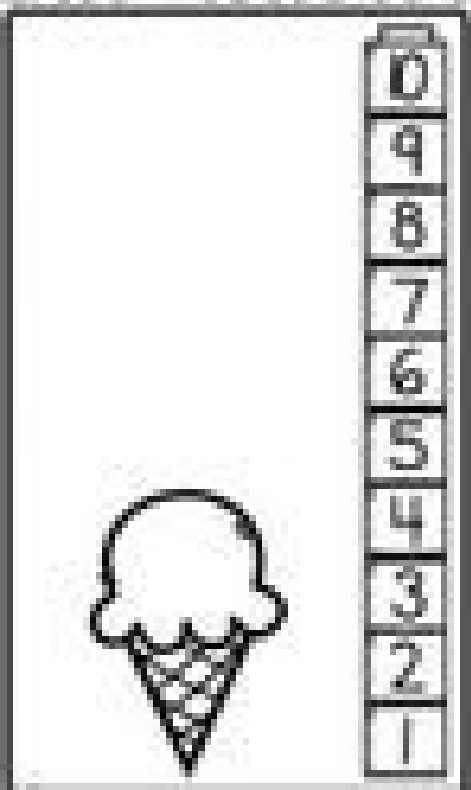

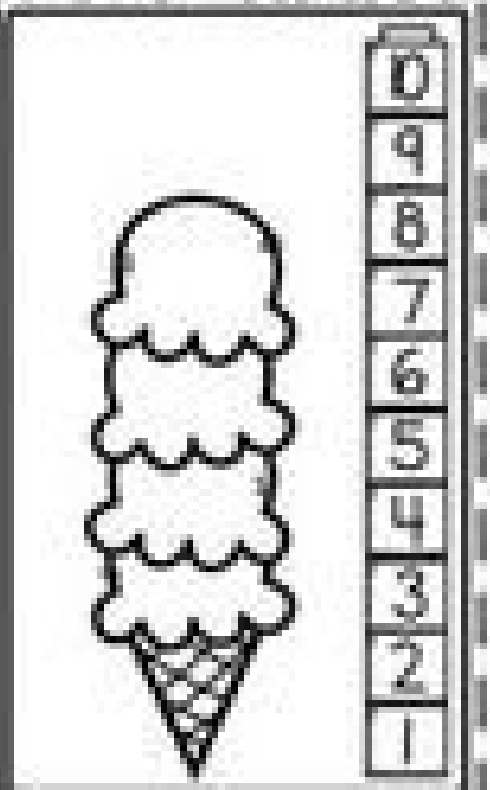

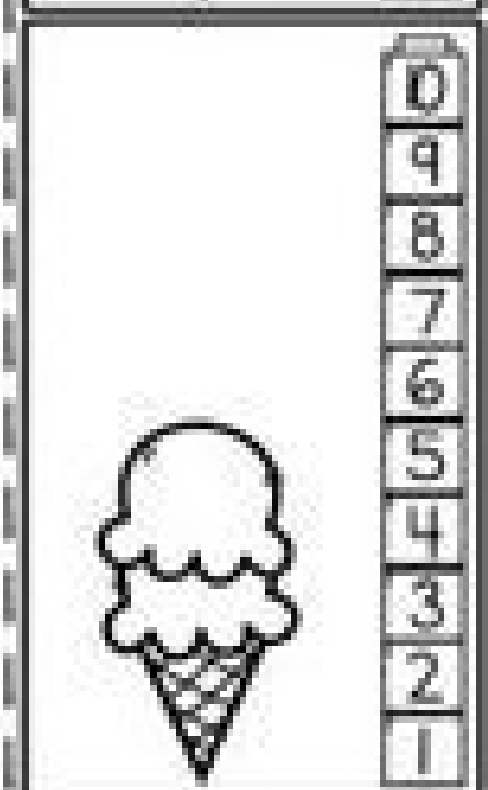

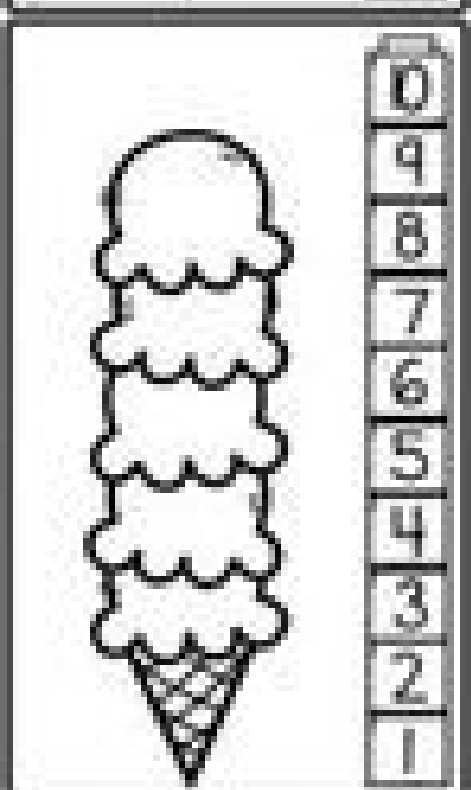

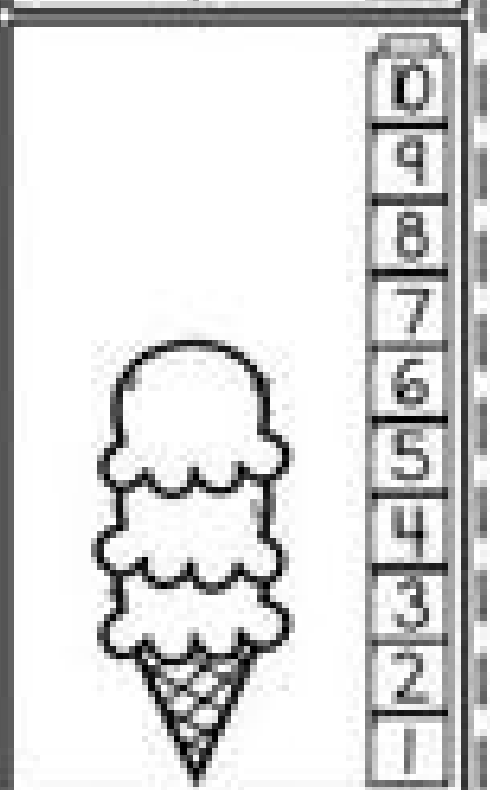

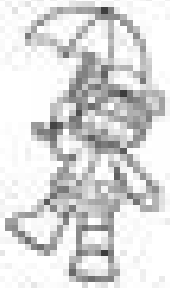

Directions: Color the blocks to show how tall the cones are.

Números del 1 al 10

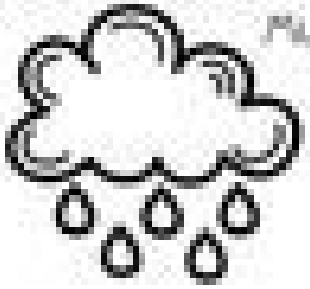

Mundo ABC

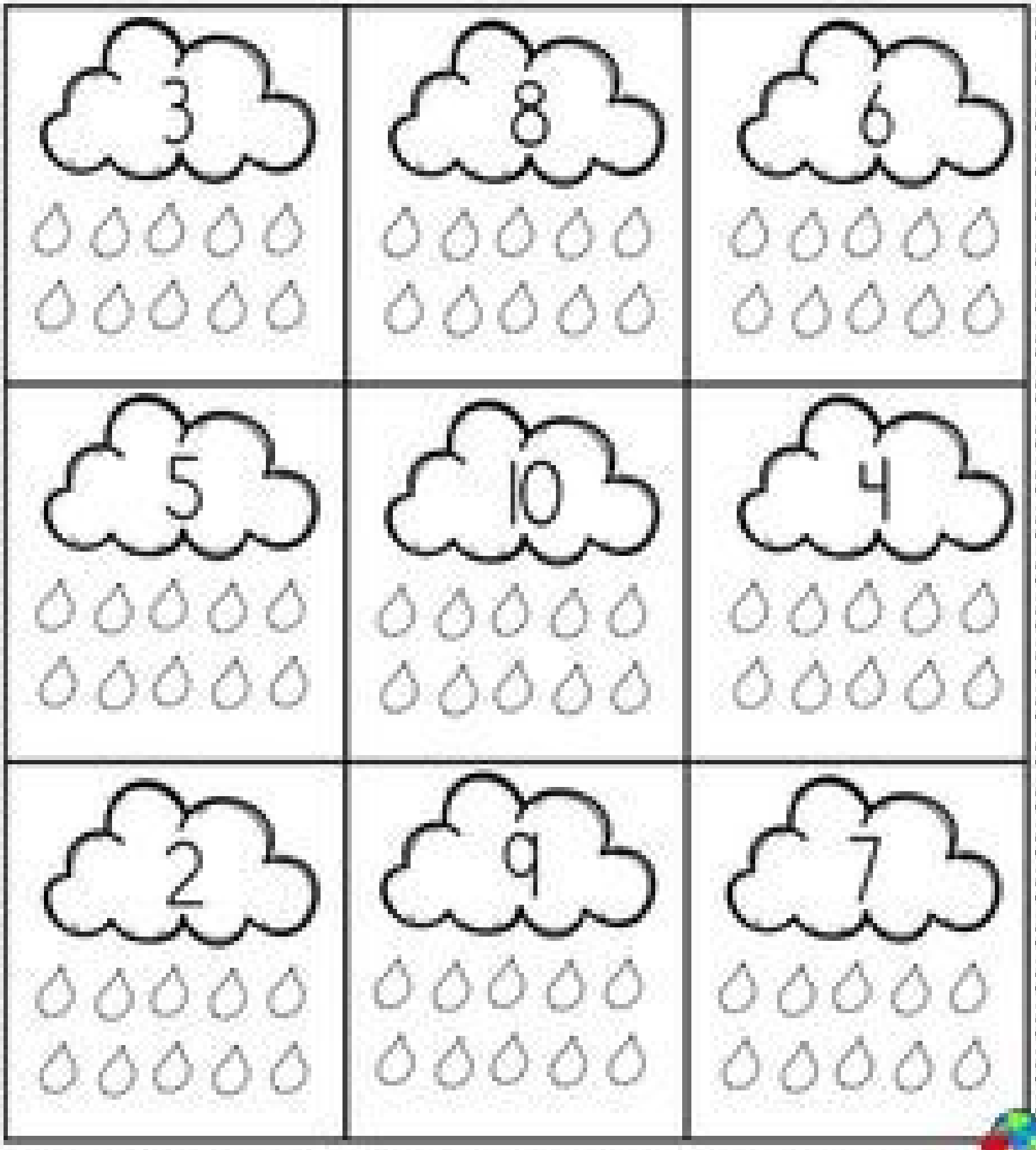

Instrucciones: Colorea el número correcto de gotas

Número Anterior		Número Posterior
	11	
	15	
	13	
	14	
	19	
	16	
	18	
	17	

1	2	3	4	5

1	4
3	5

2	5
4	1

3	2
5	4

4	3
1	2

5	1
2	3

1	2
5	4

3	5
2	1

2	4
3	1

3	4
5	2

Mundo ABC

Números del 1 al 20

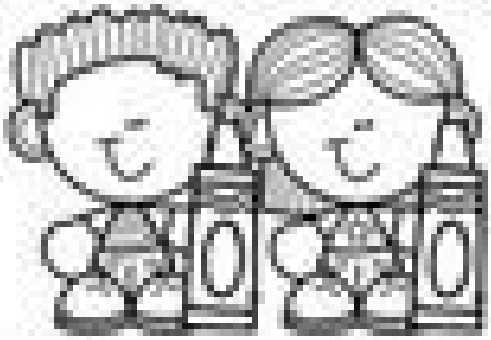

Instrucciones: Colorea la imagen siguiendo las indicaciones.

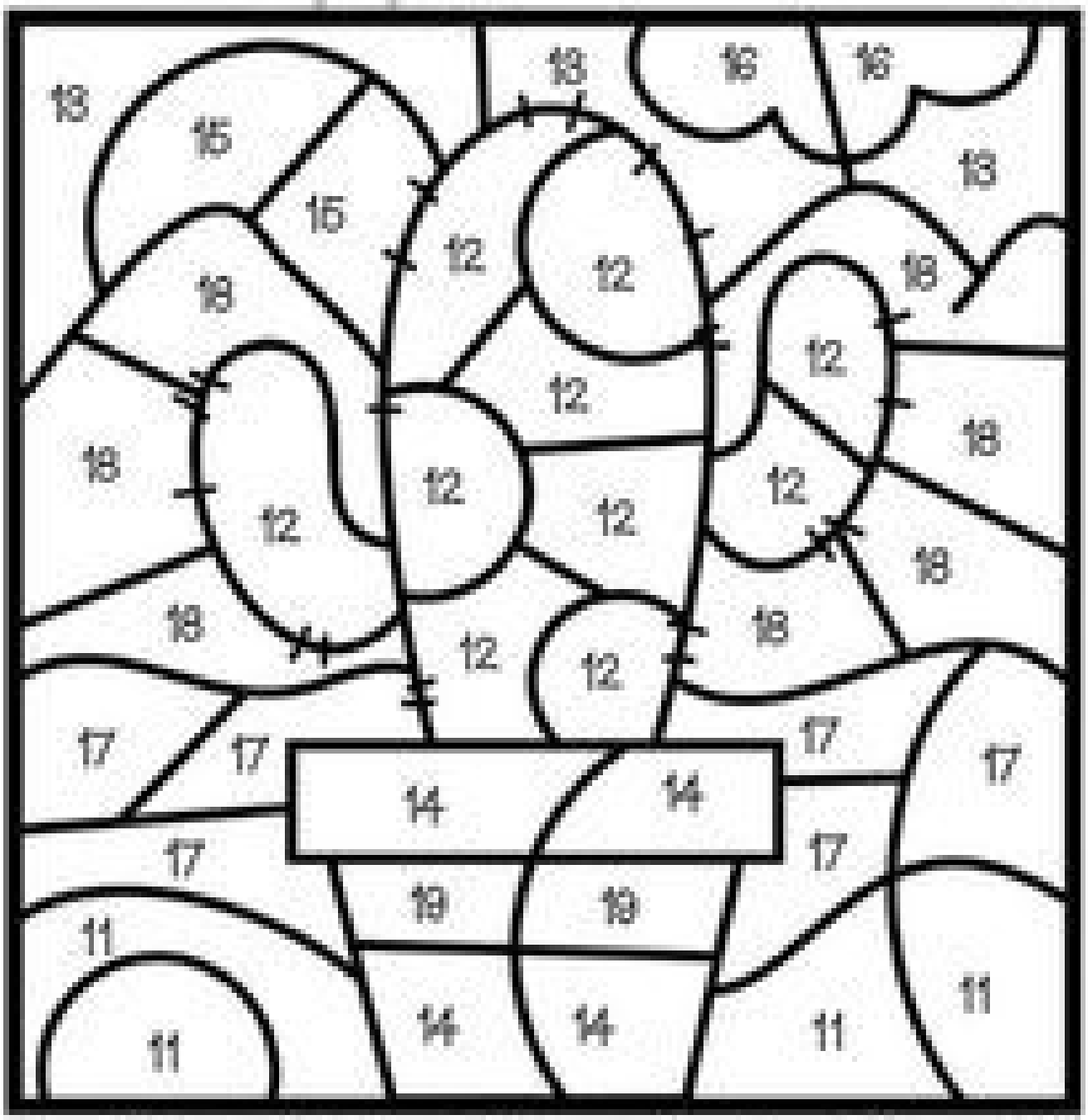

11 = gris
12 = verde
13 = azul
14 = morado
15 = amarillo
16 = blanco
17 = naranja
18 = café
19 = rosa

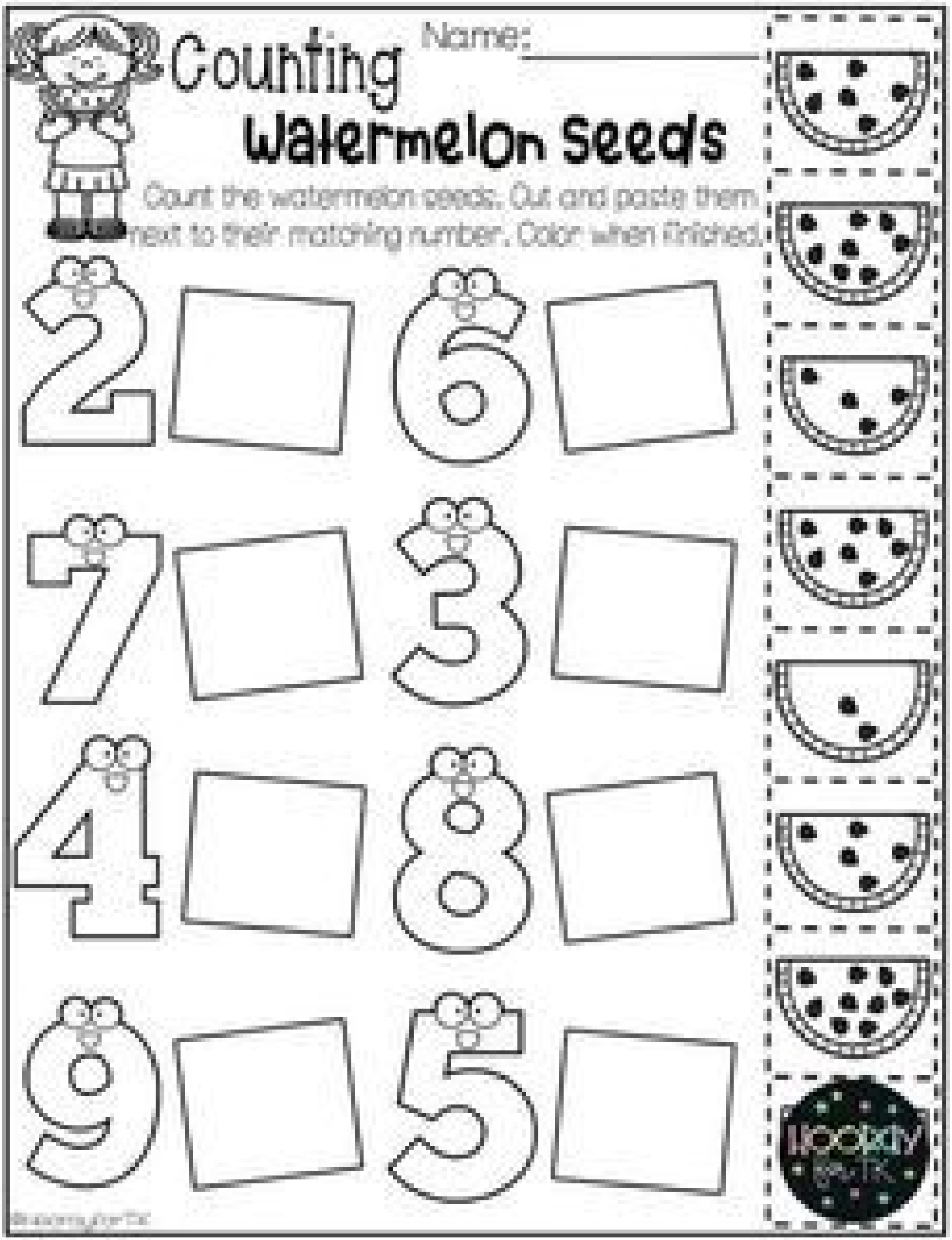
Counting
Name:
Watermelon Seeds
Count the watermelon seeds. Cut and paste them next to their matching number. Color when finished.
2
6
7
3
4
8
9
5
Hooray for TK

DESCUBRE EL NÚMERO

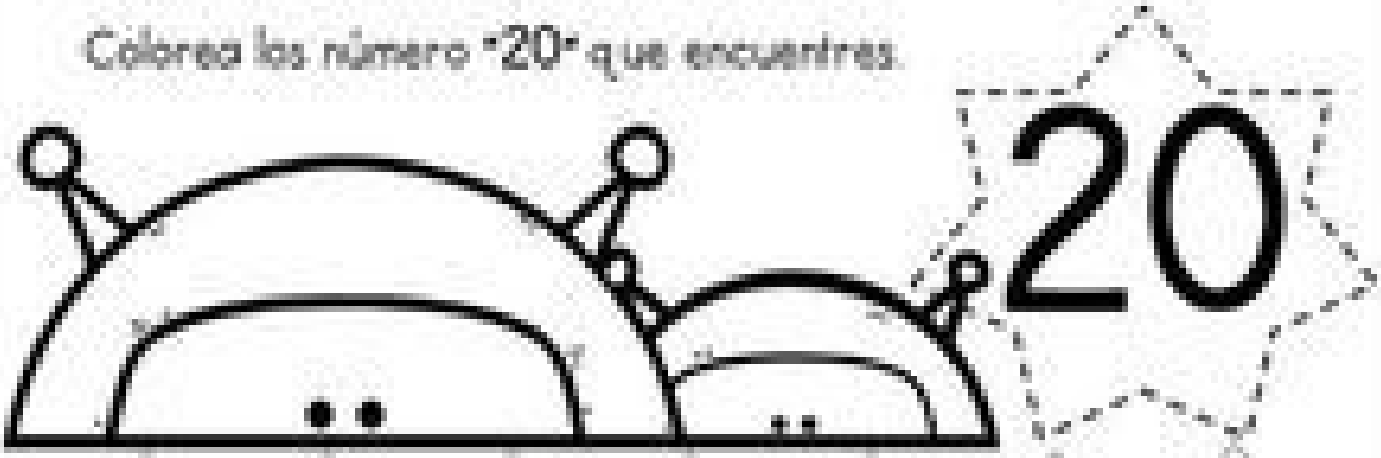

Colorea los número "20" que encuentres.

20	22	23	20	25	23	20
29	21	28	24	27	21	22
23	22	20	21	20	26	29
20	20	29	20	28	20	20
21	24	20	22	20	23	22
27	22	21	23	28	21	27
20	29	22	20	28	27	20

Material Gratuito

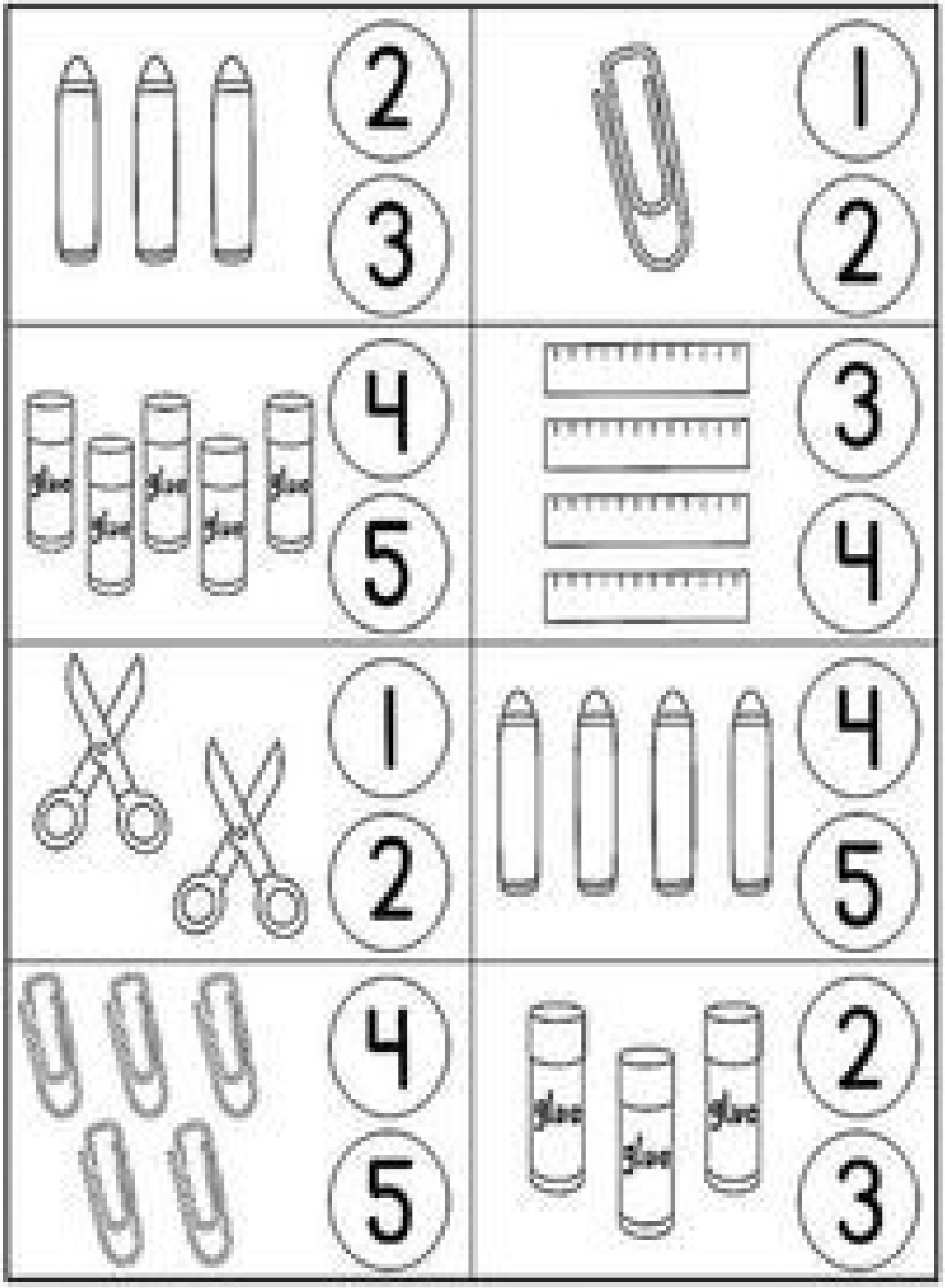

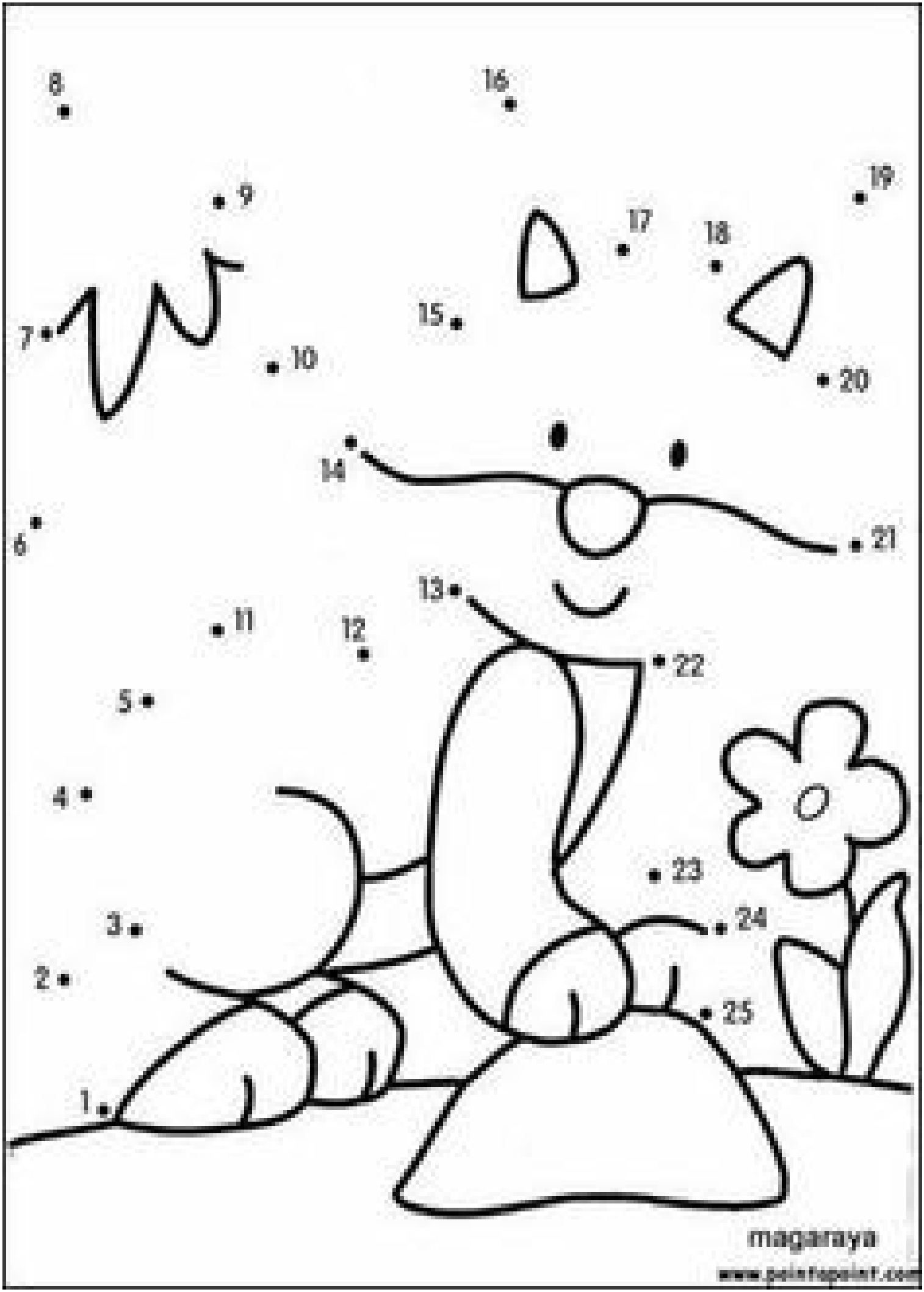

KAÇ TANE NESNE VAR SAY, BOYA.

8
16
9
19
17
18
7
15
10
20
14
6
21
13
11
12
22
5
4
23
3
24
2
25
1
magaraya
www.pointopoint.com

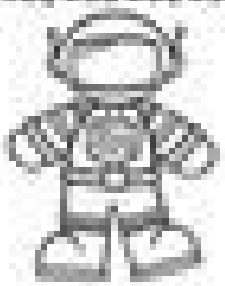

Números del 1 al 20

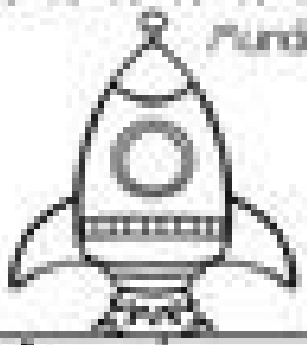

Mundo ABC

Instrucciones: Completa utilizando el material recortable

1		3	4	
6		8		
11		13		
16		18	19	

2	5	7	9	10
12	14	15	17	20

Recorta por las líneas punteadas

PARA CADA GRUPO, UN NÚMERO Y UN DADO

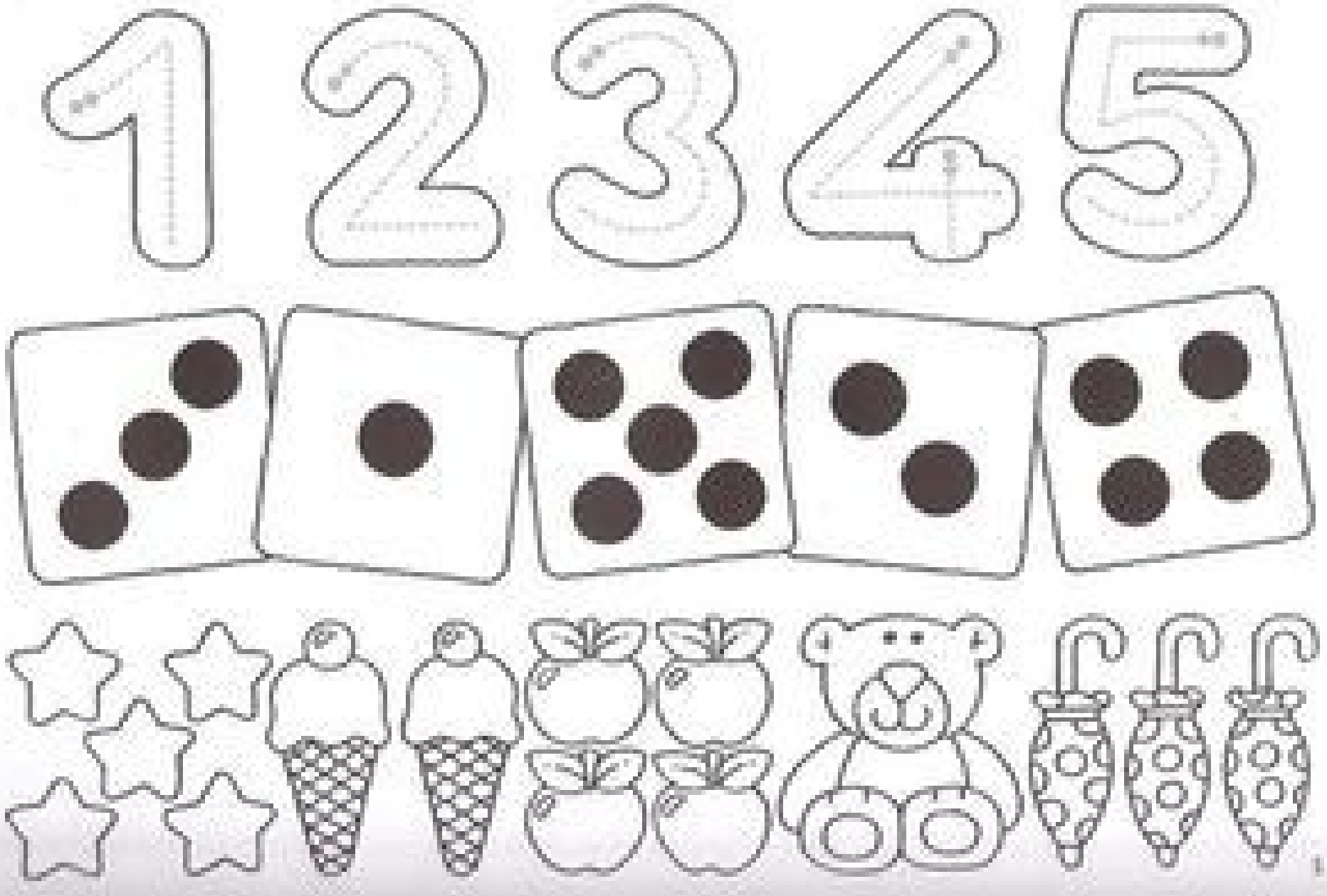

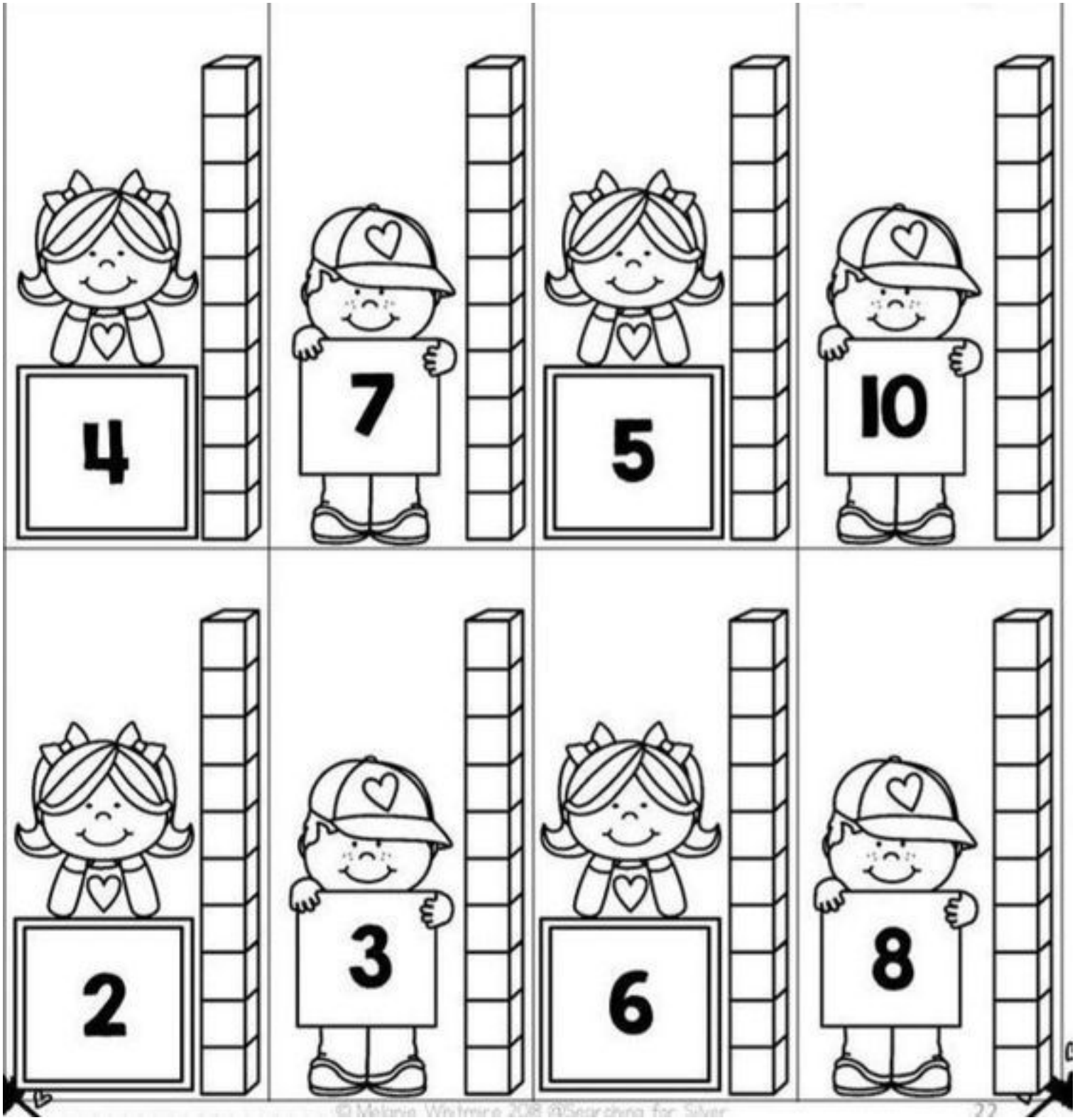

TRAZA CADA NÚMERO CON UN COLOR DISTINTO. USA ESE MISMO COLOR PARA COLOREAR LOS DADOS Y EL GRUPO DE DIBUJOS QUE CORRESPONDE POR CANTIDAD.

© Melanie Whitmire 2018 @Searching for Silver

Dikkat Çalışması

Rakamları renklerine göre boyayalım.

0 1 2 3 4 5 6 7 8 9

0 1 9 7 5 4 2 6 3 1 8 6 9 6 1 7 0 5 2 3 8 9 3 2 4 7 4 8 0 5

Traza y remarca la serie numérica

1	2	3	4	5
6	7	8	9	10
1	2	3	4	5
6	7	8	9	10

¿Qué viene después?

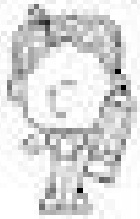

18		13		11	
2		17		20	
3		1		8	
14		19		0	
7		10		5	

¿Qué viene antes?

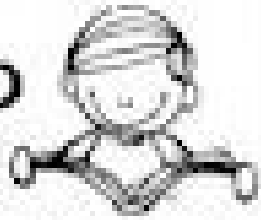

	5		15		10
	2		12		17
	8		14		6
	9		19		11
	4		3		7

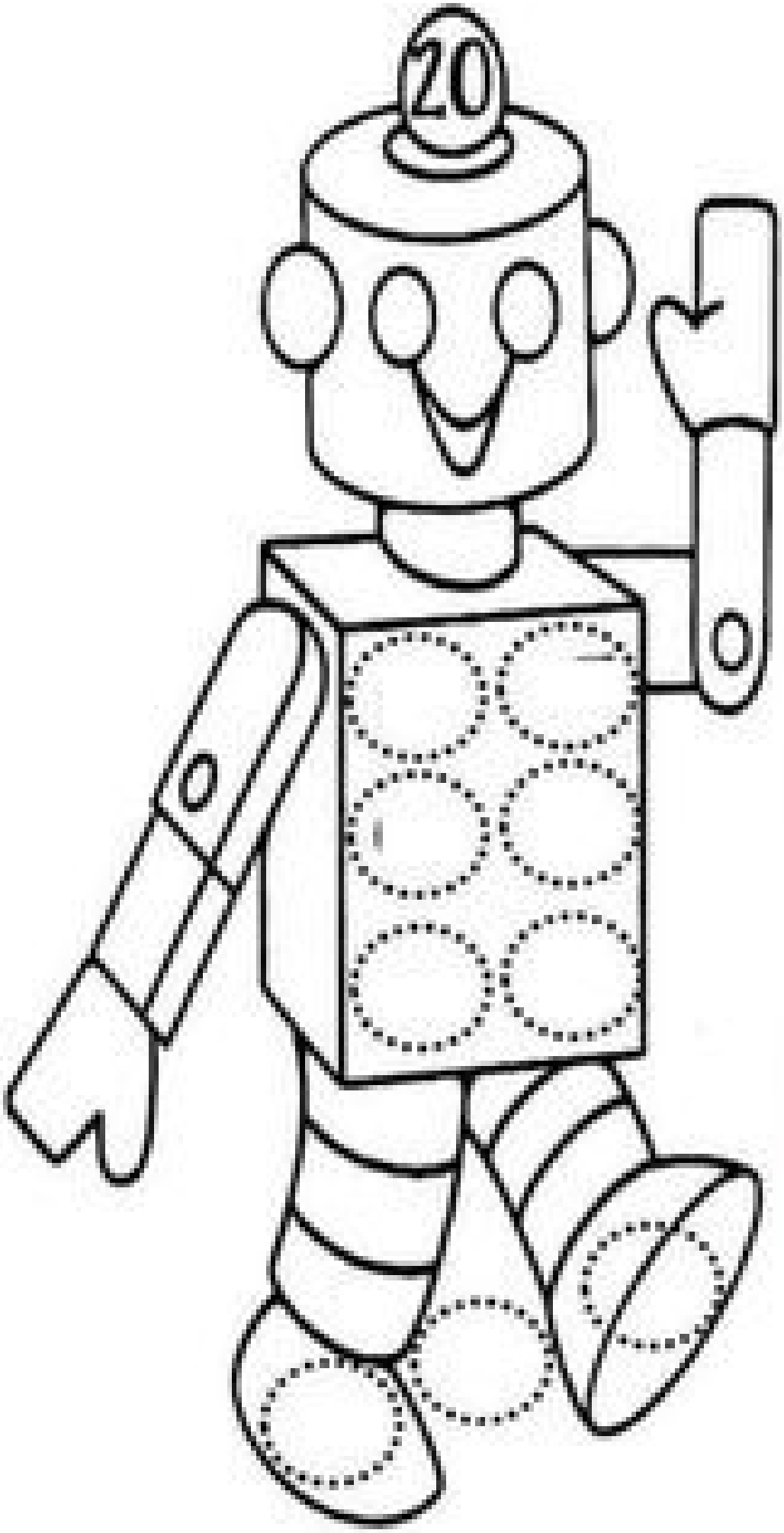

RECORTA
Y
PEGA

21 22

23 24

25 26

27 28

29

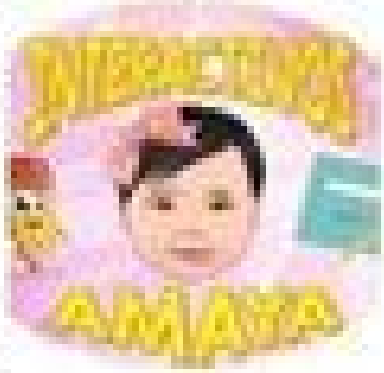

Dot or paint the numbers according to the color code

1	2	3	4	5
6	7	8	9	10

1	4	2	5	2	6	10
6	8	7	1	10	9	8
8	9	10	4	8	3	4
3	1	6	2	4	7	1
10	7	2	8	9	10	8
4	9	6	4	6	5	3
1	3	10	2	3	9	7
8	5	9	7	5	1	2

Çikolata damlalarını sayın ait olduğu kurabiyeye yapıştırın

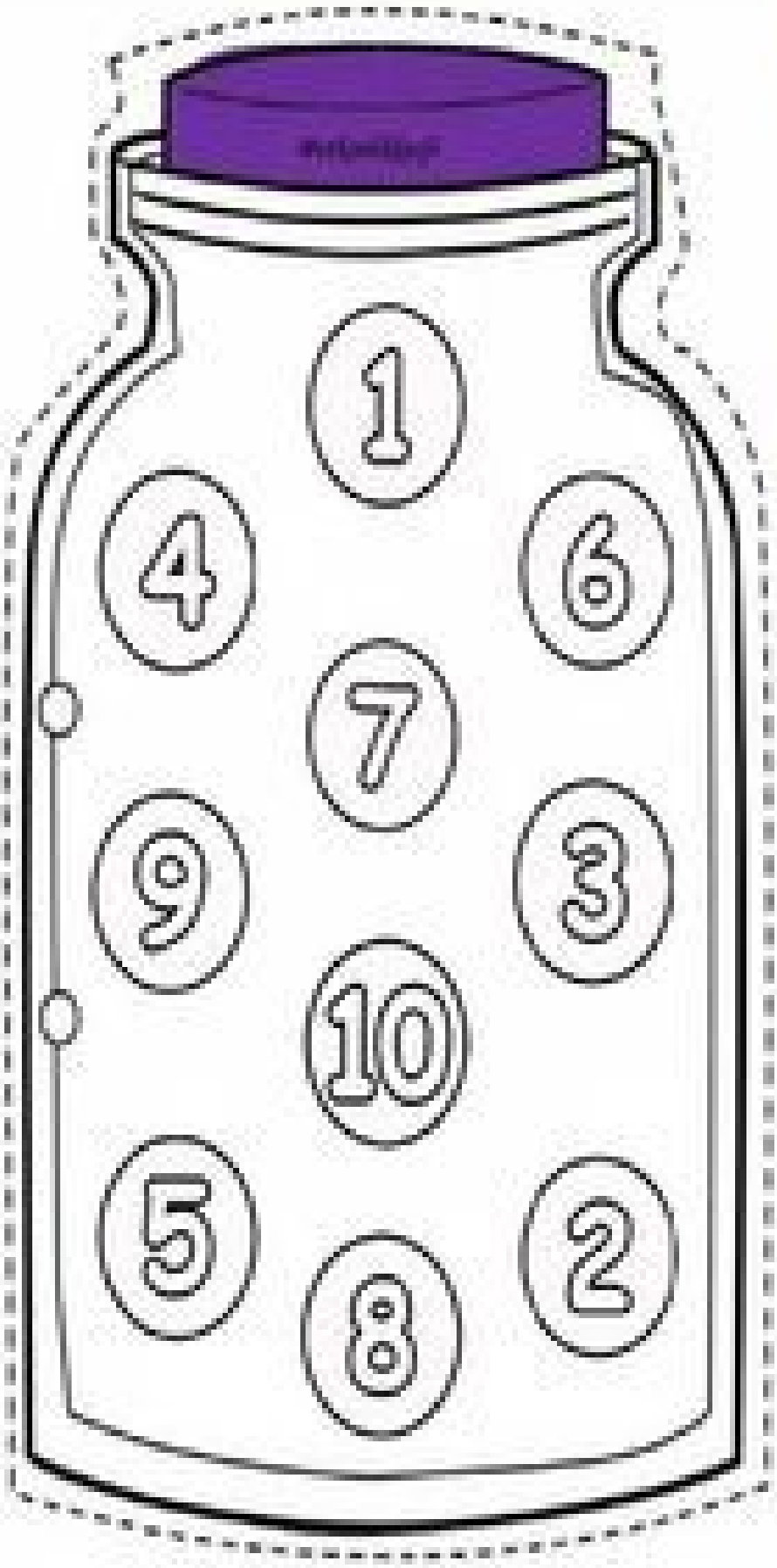

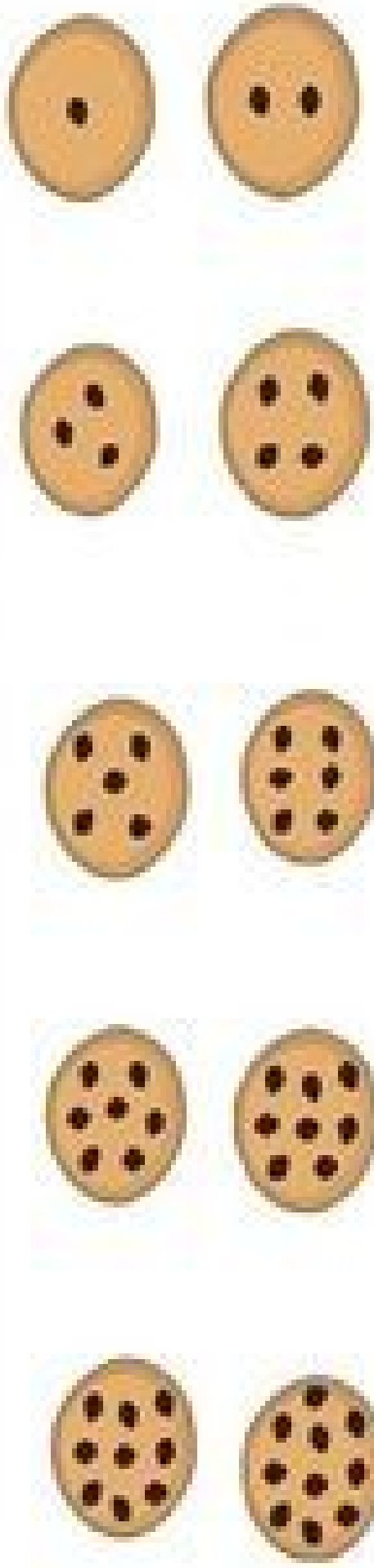

Eksik sayıları tamamlayalım.

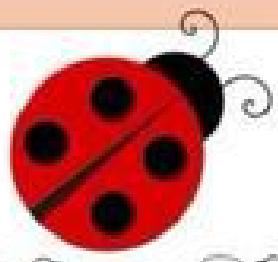

1		1	1	1
2	2		2	
	3			3
4		4	4	4
	5	5		5
6	6	6	6	
7		7		7
	8		8	
9	9	9		
10		10	10	10

1 > 6 9

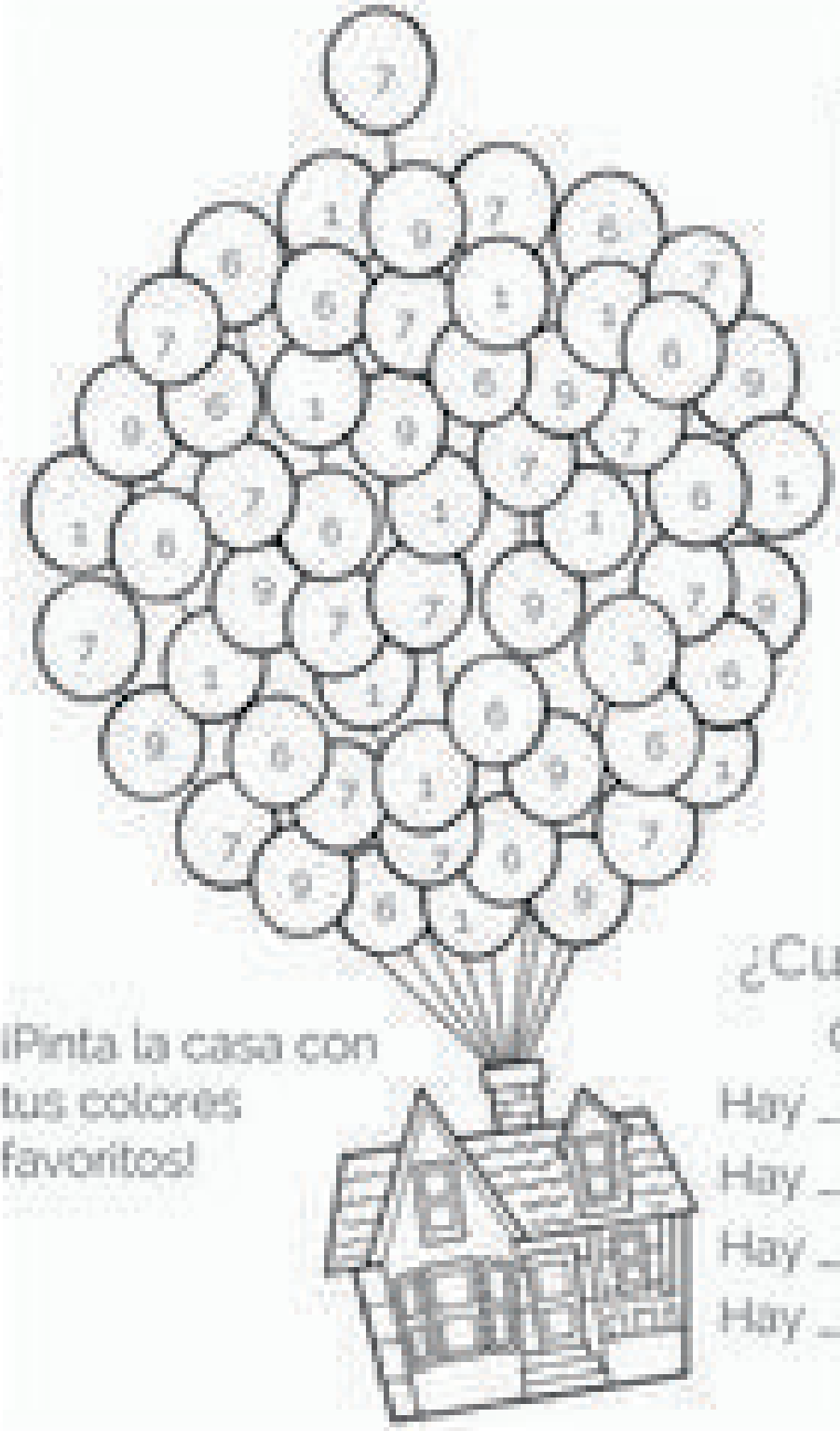

Colorea los globos con el color indicado.

Rojo **1**
Amarillo **7**
Morado **6**
Azul **9**

¿Cuántos hay de cada uno?

Hay __ globos rojos.
Hay __ globos amarillos.
Hay __ globos morados.
Hay __ globos azules.

¡Pinta la casa con tus colores favoritos!

@Kindergartenlandia

25

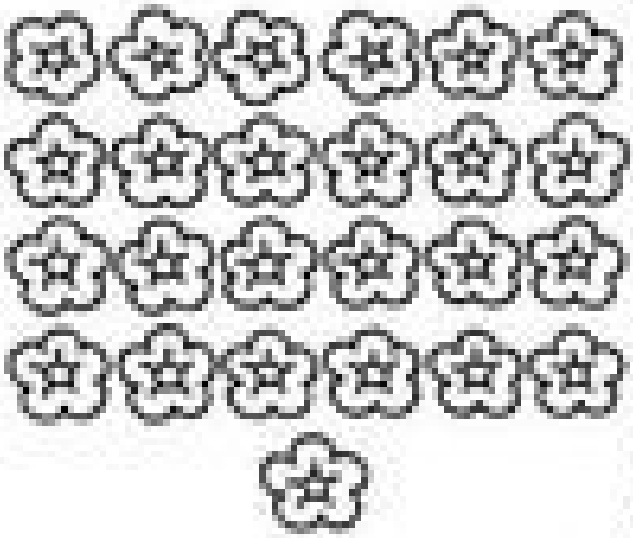

26

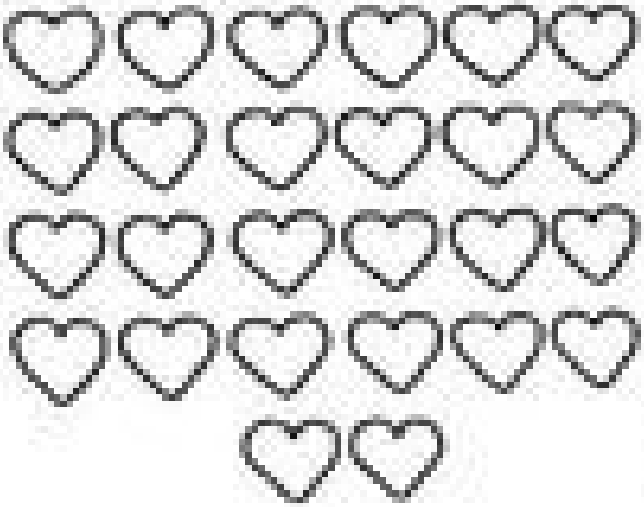

27

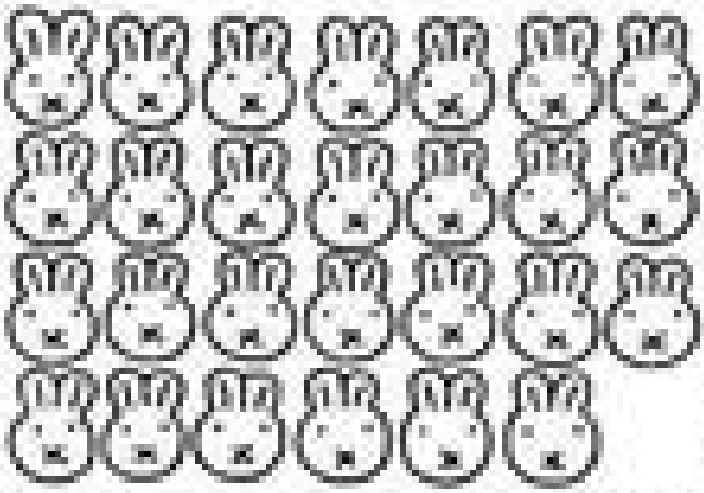

ED/SCAD TRANSCORRACAO 3

10. Siguiendo la secuencia numérica escribe los números faltantes

1		3	4		
15		13			10		8
		19		21			24
							25
			29				

Diseño y elaboro Diana Monterrubio

Όνομα:

Σχεδίασε στο σώμα της κάμπιας τόσα κυκλάκια όσα λέει ο αριθμός στην κάθε σειρά.

5	(ΠΑΡΑΔΕΙΓΜΑ)
7	
9	
6	
4	
2	

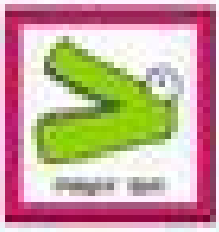

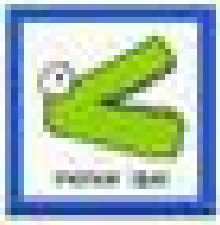

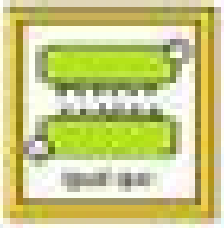

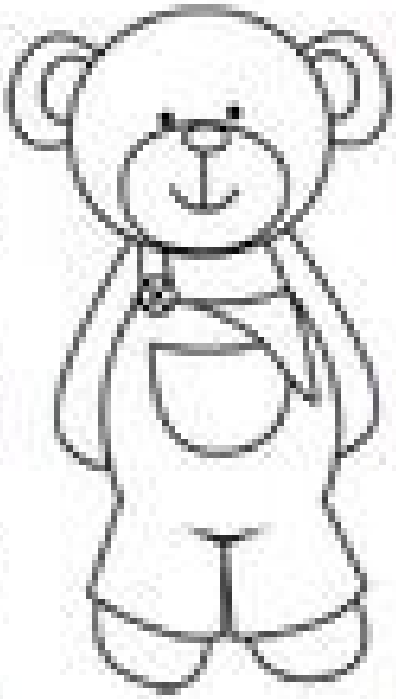

Compara estos números y coloca los signos y recuerda que el cocodrilo siempre quiere comer el número más grande.

55 ◯ 38

48 ◯ 84

13 ◯ 45

99 ◯ 84

43 ◯ 29

81 ◯ 72

16 ◯ 61

39 ◯ 43

28 ◯ 34

58 ◯ 49

29 ◯ 31

80 ◯ 70

27 ◯ 27

36 ◯ 58

63 ◯ 36

92 ◯ 88

LIVEWORKSHEETS

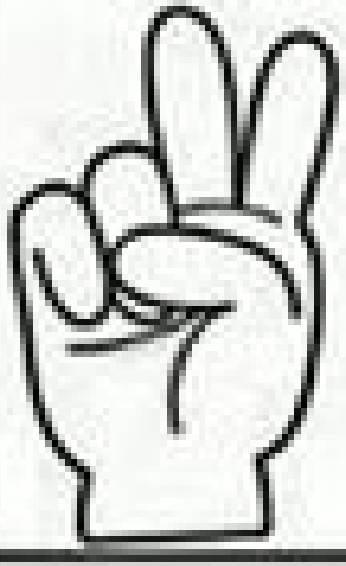

2	4
1	5

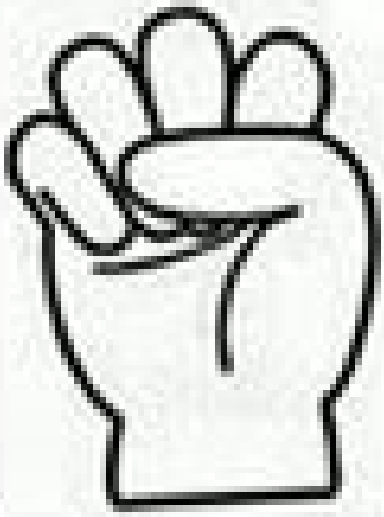

0	4
1	3

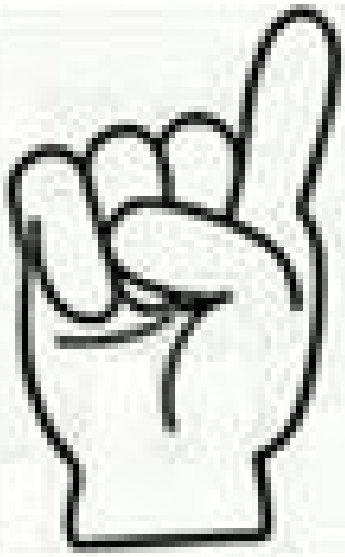

3	5
1	0

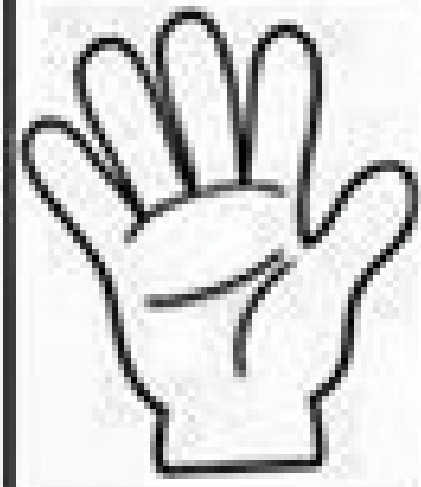

0	5
2	1

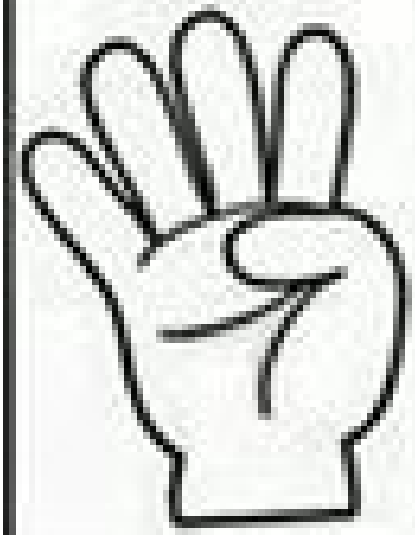

4	1
5	2

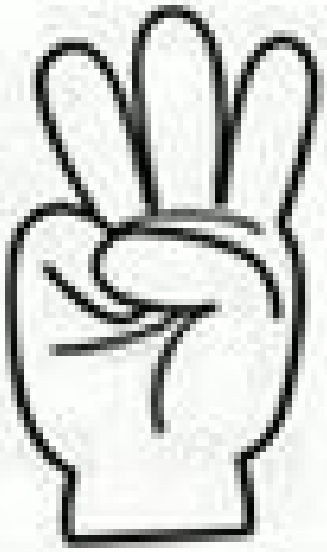

3	4
1	2

Say Ve Boya

Her sıradaki sayı kadar nesneleri boyar mısın?

2	
1	
4	
3	
5	
6	

Vamos a comprar

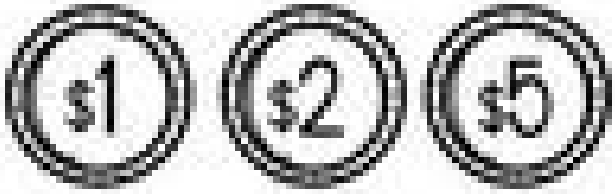

- ¿Cuáles monedas necesitas para pagar? Dibújalas

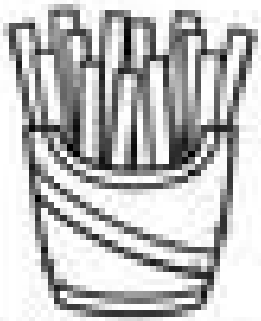

Papitas

$8

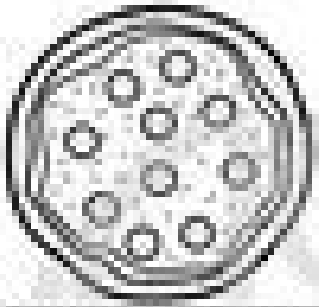

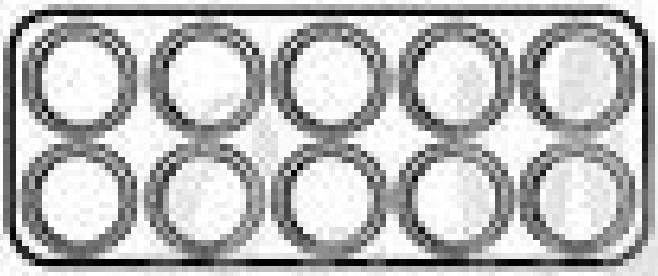

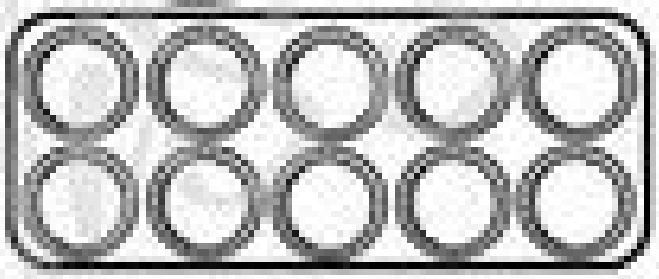

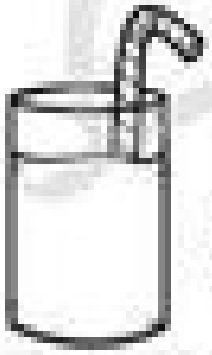

Pizza

$10

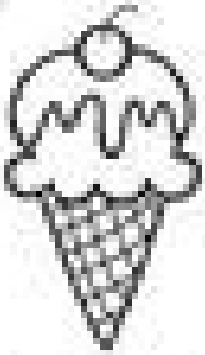

Jugo

$7

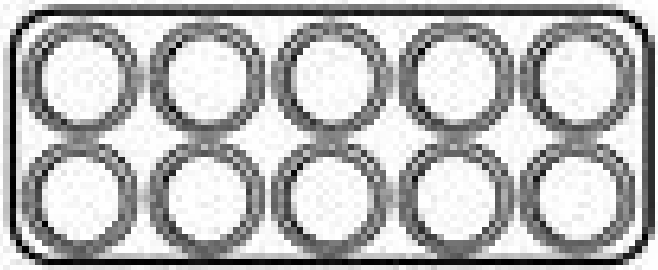

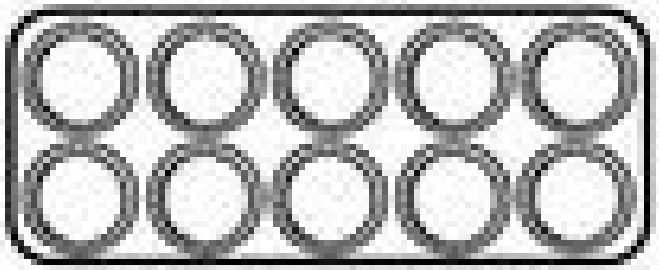

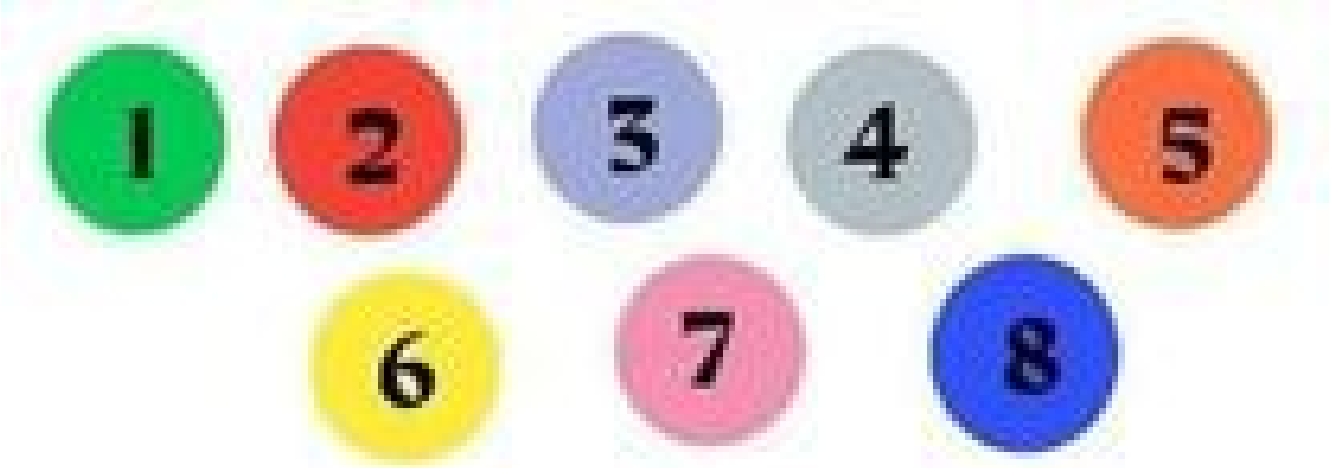

Helado

$5

1
2
3
4
5
6
7
8

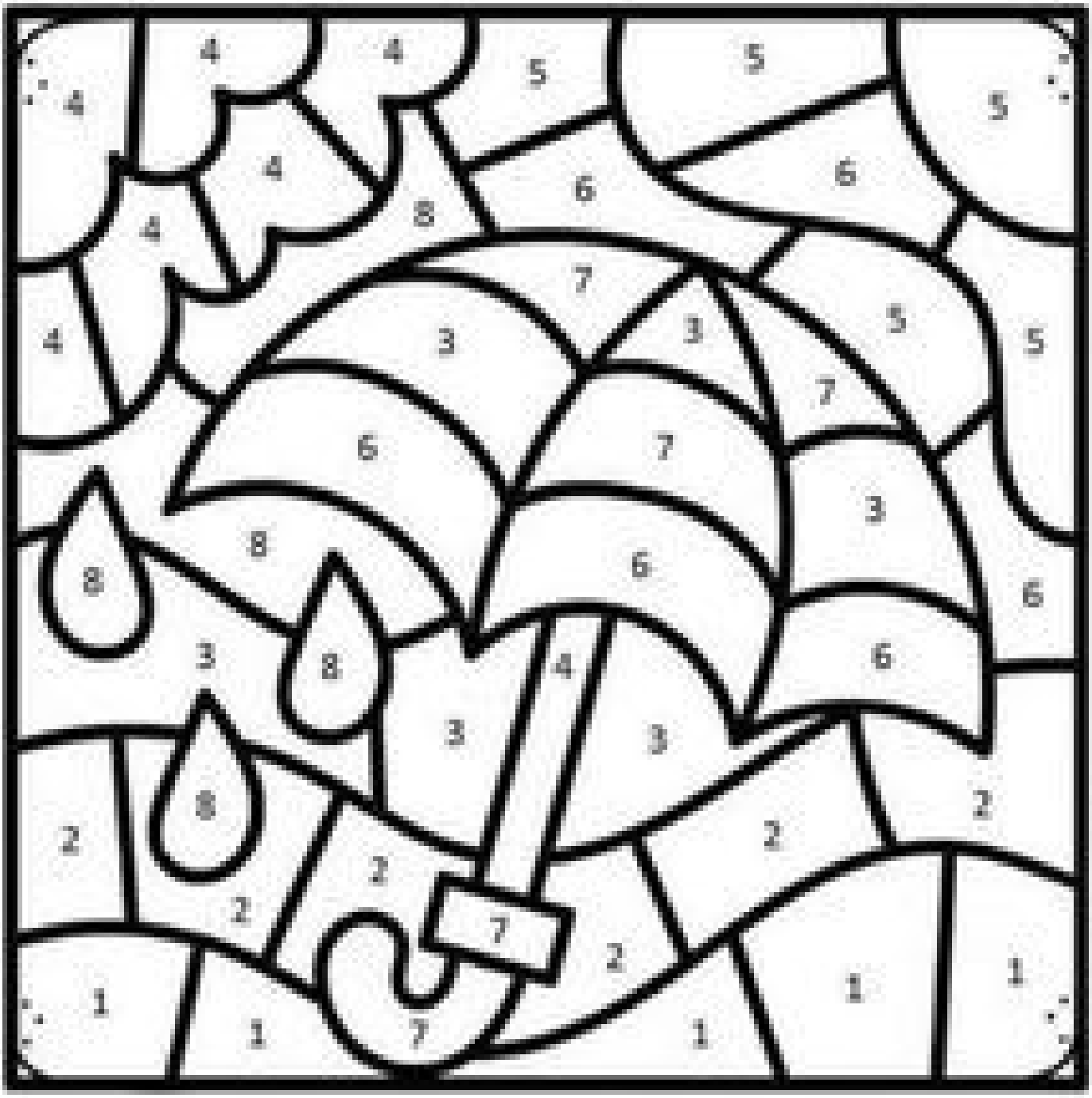

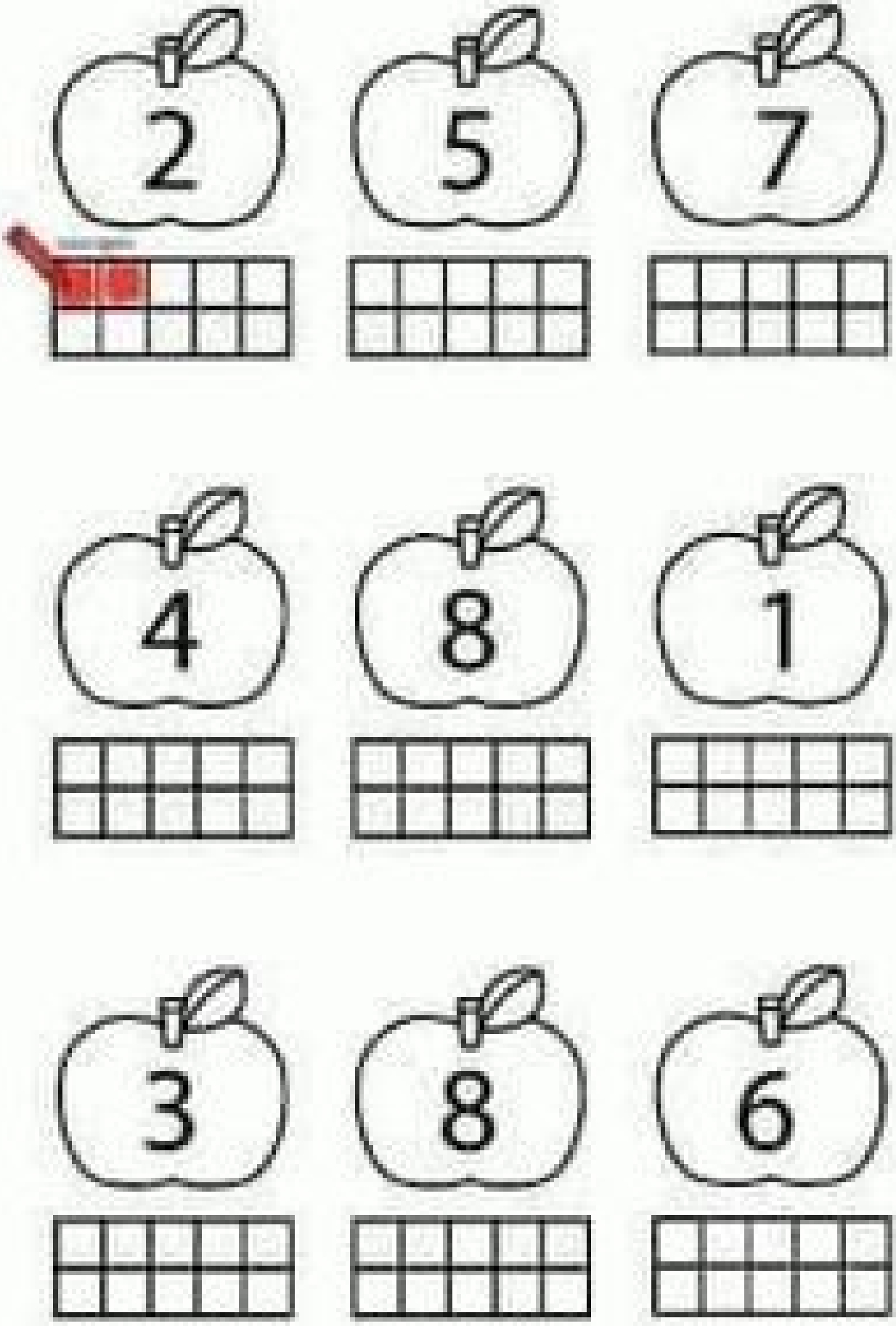
2
5
7
4
8
1
3
8
6

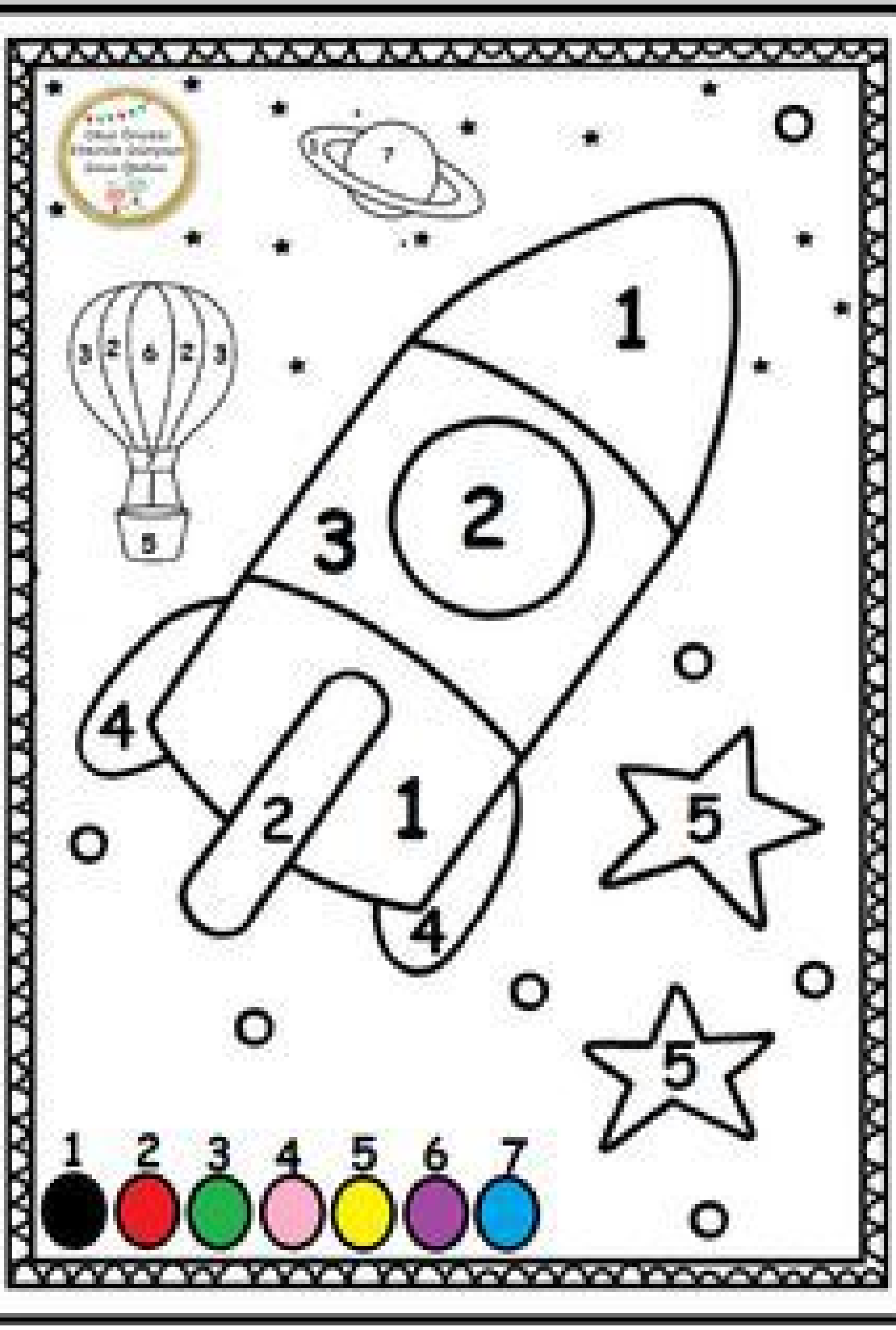
7
3 2 6 2 3
5
1
2
3
4
2
1
4
5
5
1 2 3 4 5 6 7

23

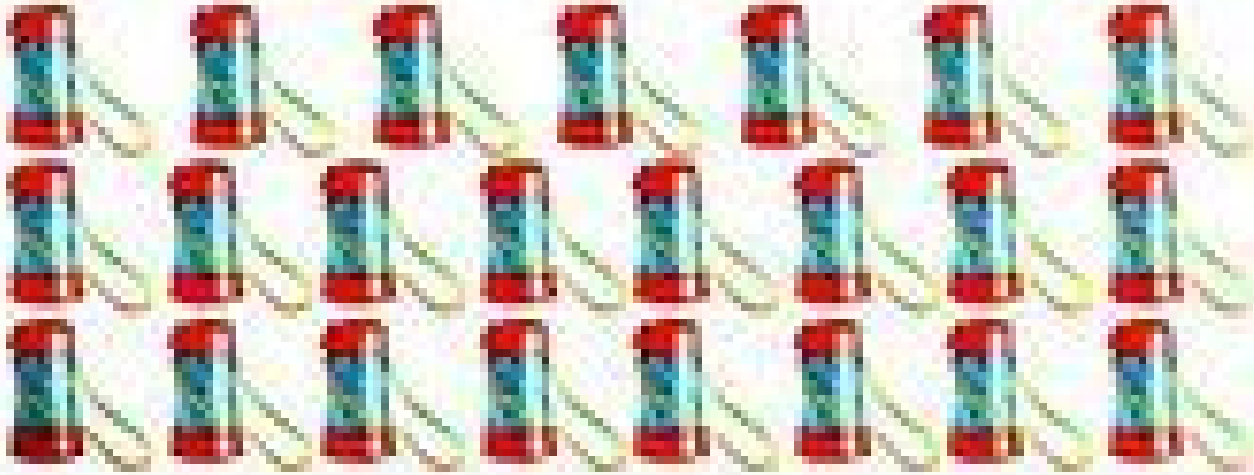

twenty three

23	23	23	23	23	23	23
23	23	23	23			
23	23	23				
23	23					
23						

Name:_____ Date: _____

Fill in the Missing Numbers

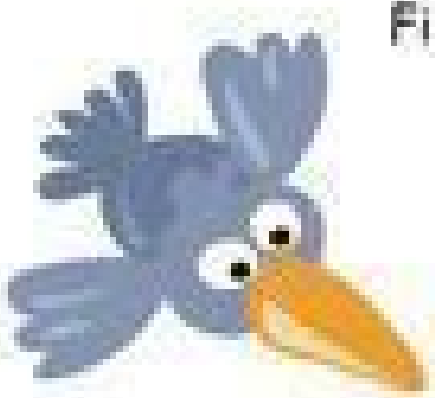

33		35
23		25

20		22
34		36
21		23
38		40
26		28
25		27
28		30

35		37
30		32
36		38
27		29
31		33
39		41
24		26

www.mybrokenbootstraps.blogspot.com

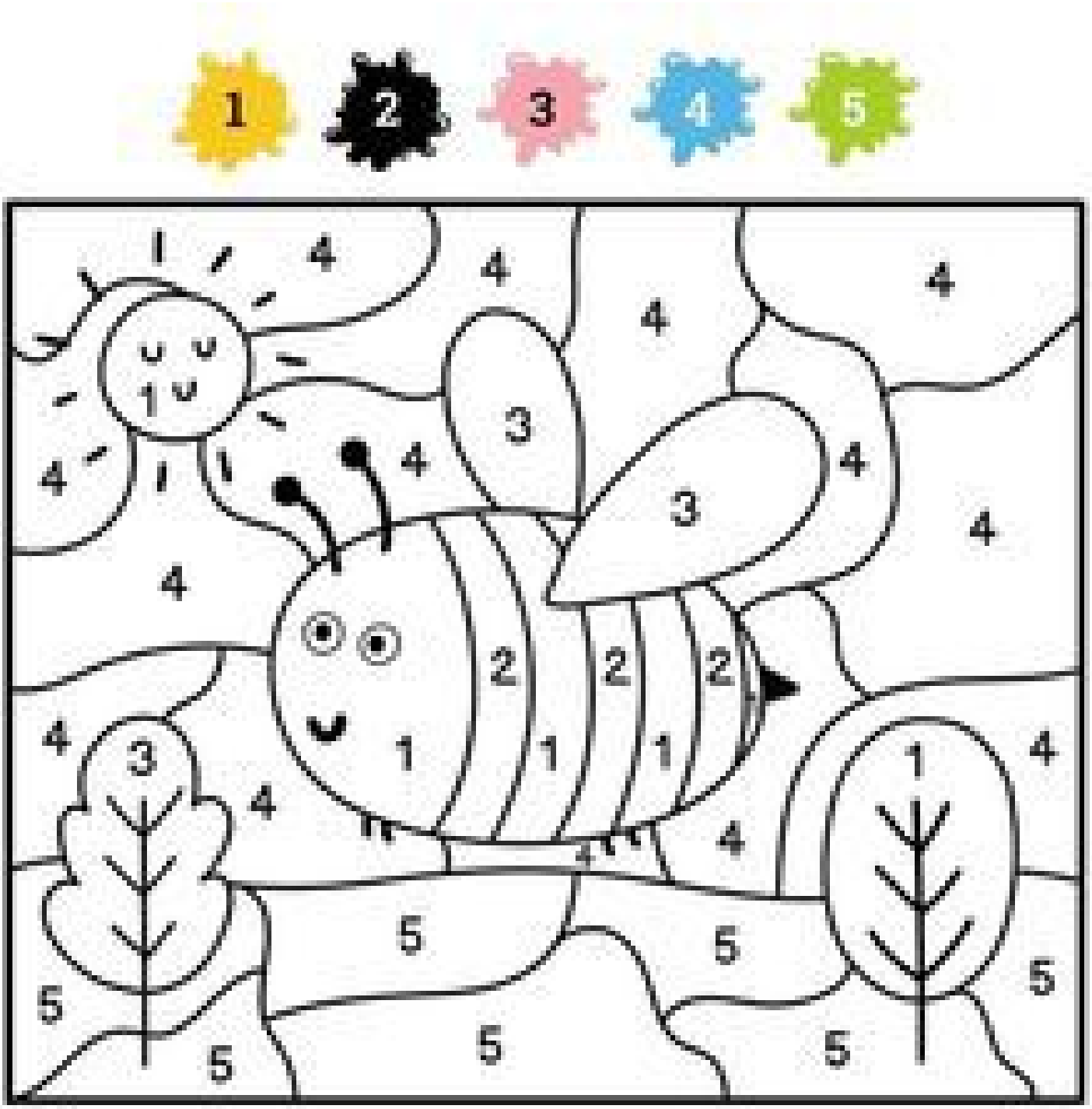
1
2
3
4
5

Mundo ABC

Números del 1 al 10

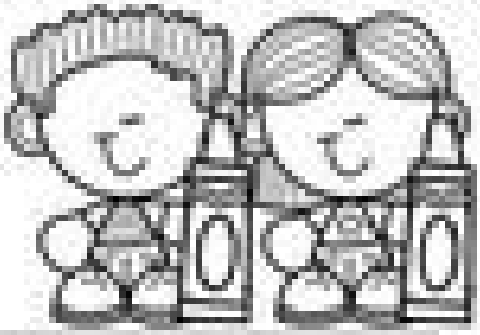

Instrucciones: Colorea la imagen siguiendo las indicaciones.

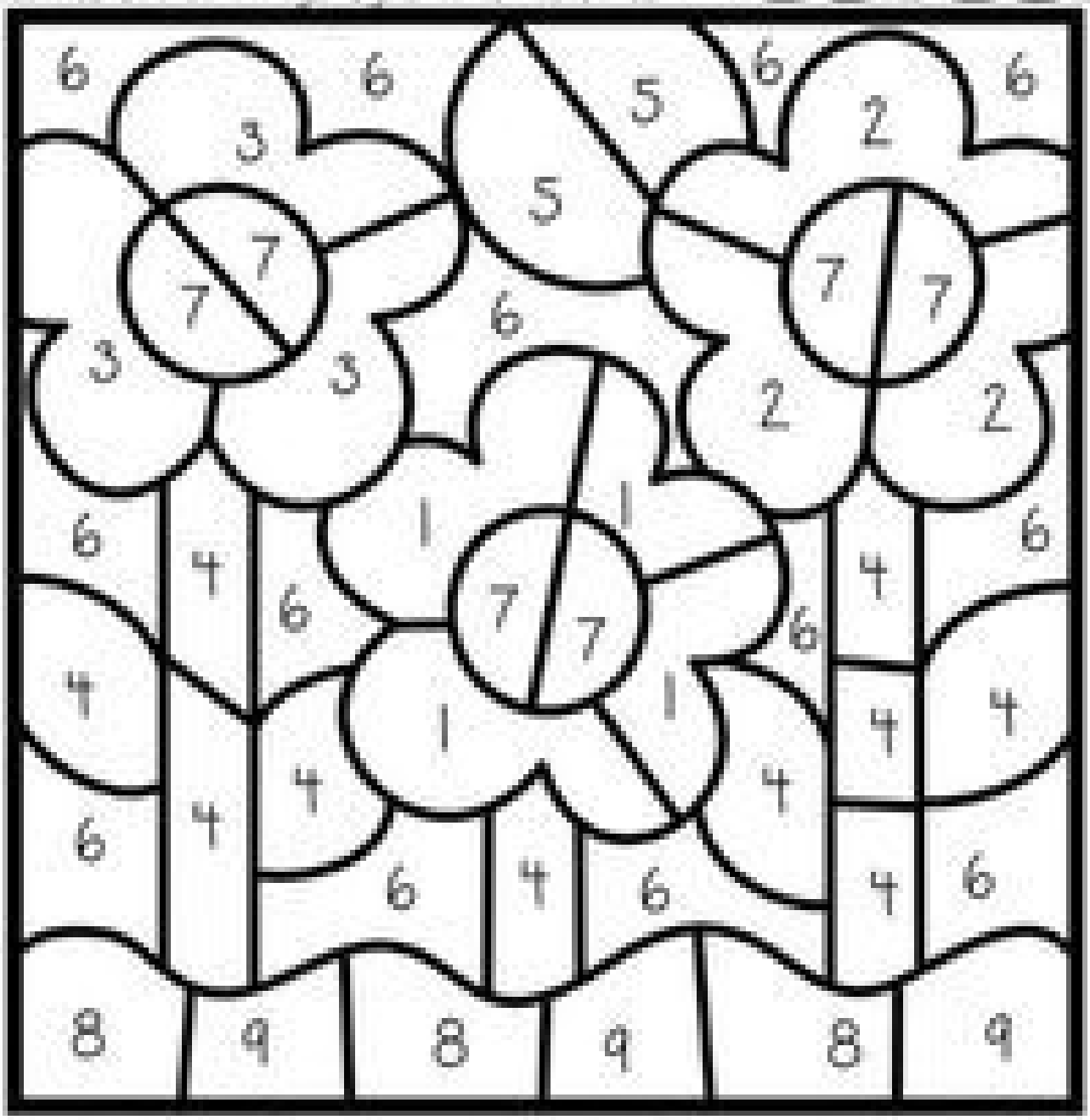

8= gris
3= morado
7= naranja
4= verde
5= amarillo
9= café
6= azul
2= blanco
1= rosa

Nombre _____

Comparar Números

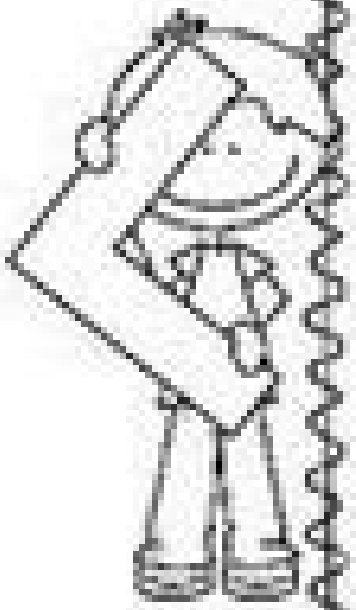

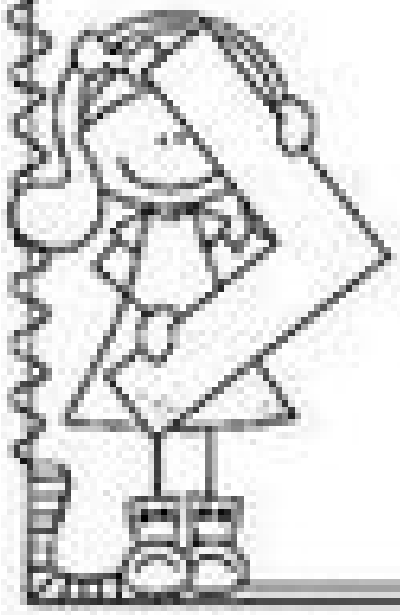

5	☐	8
10	☐	10
4	☐	3
7	☐	0
2	☐	5
9	☐	5

>	=	>	<	<	>

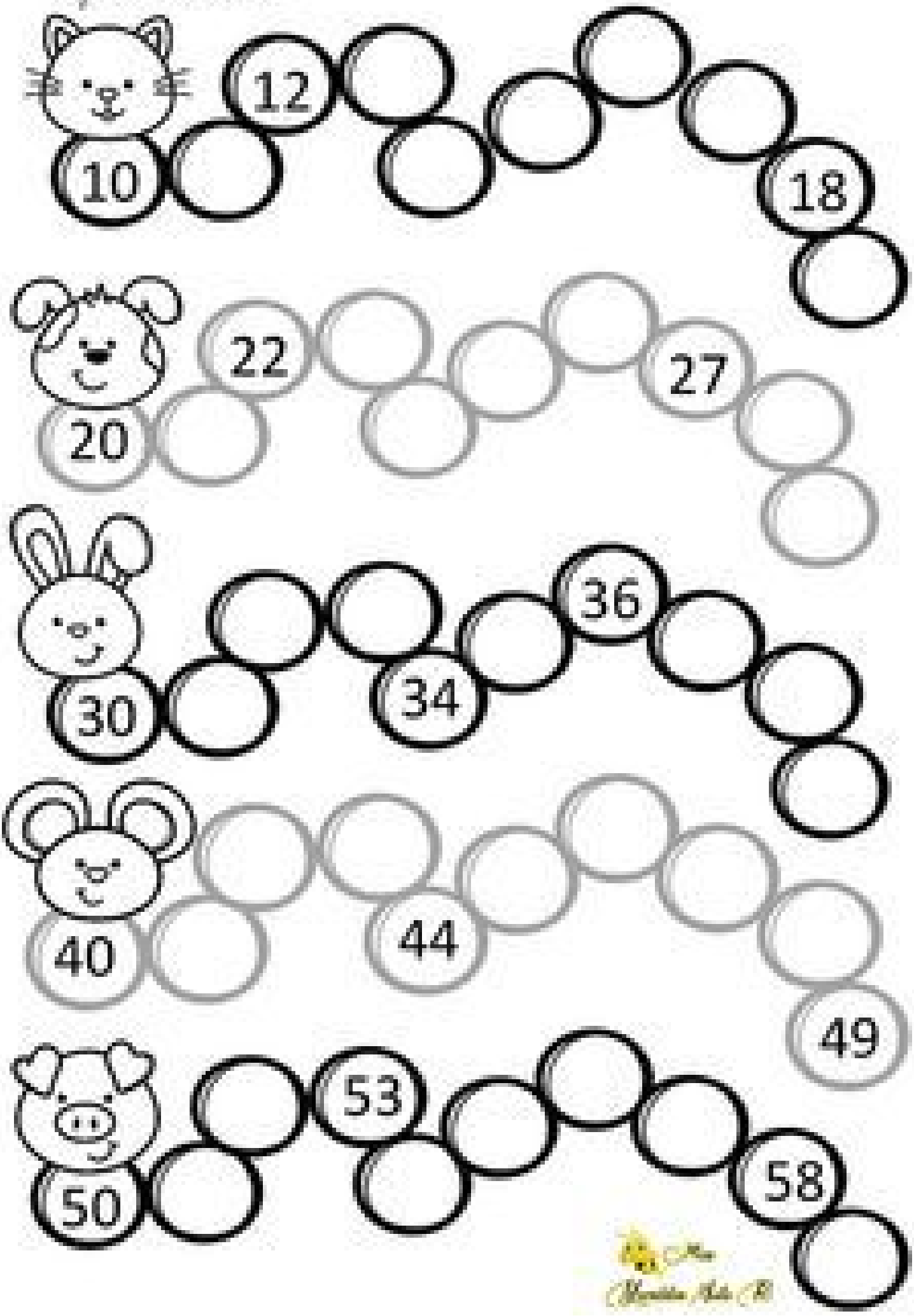

Sigue la secuencia

A pintar

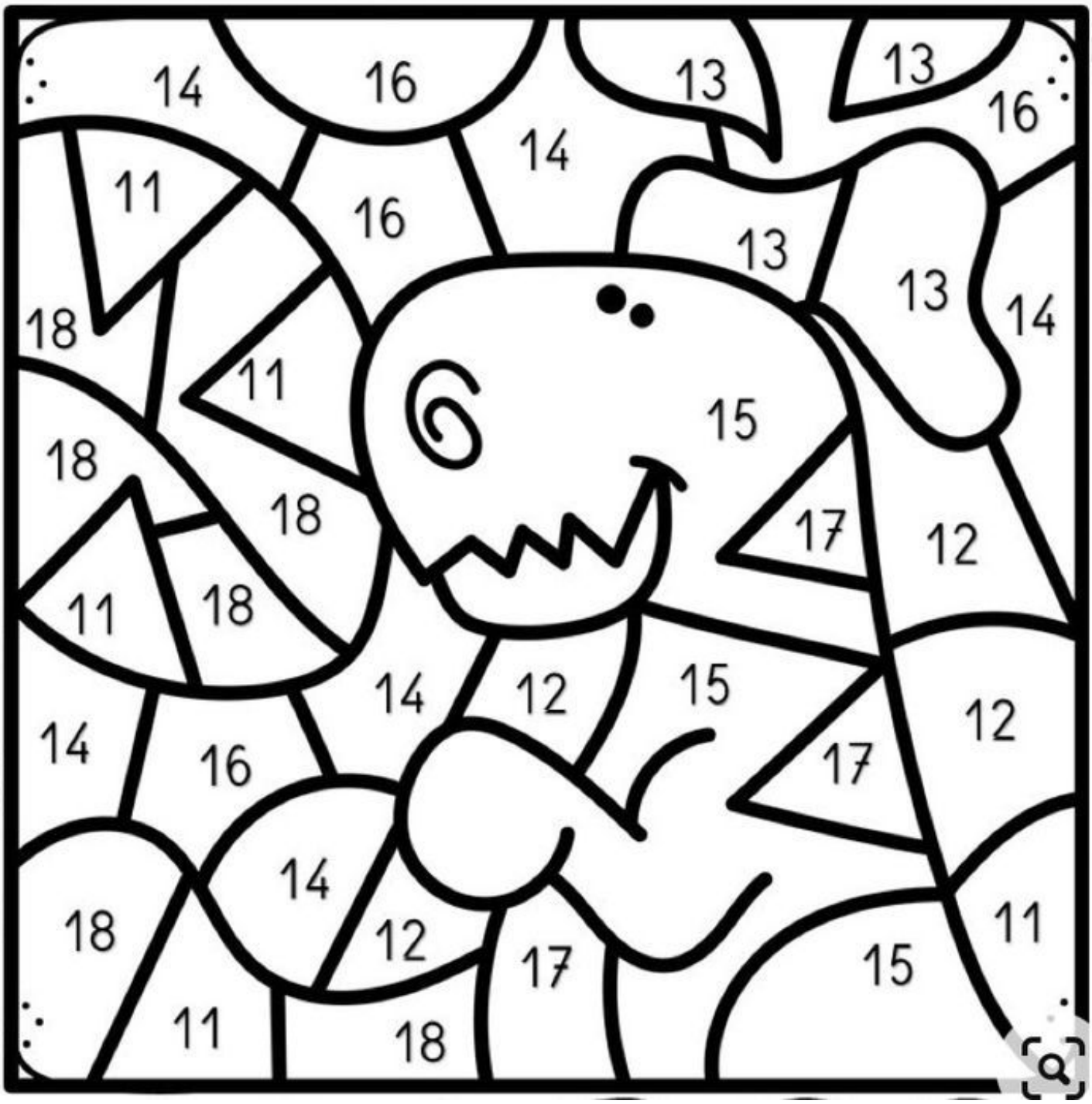

Colorea siguiendo el código de color.

11 12 13 14

15 16 17 18

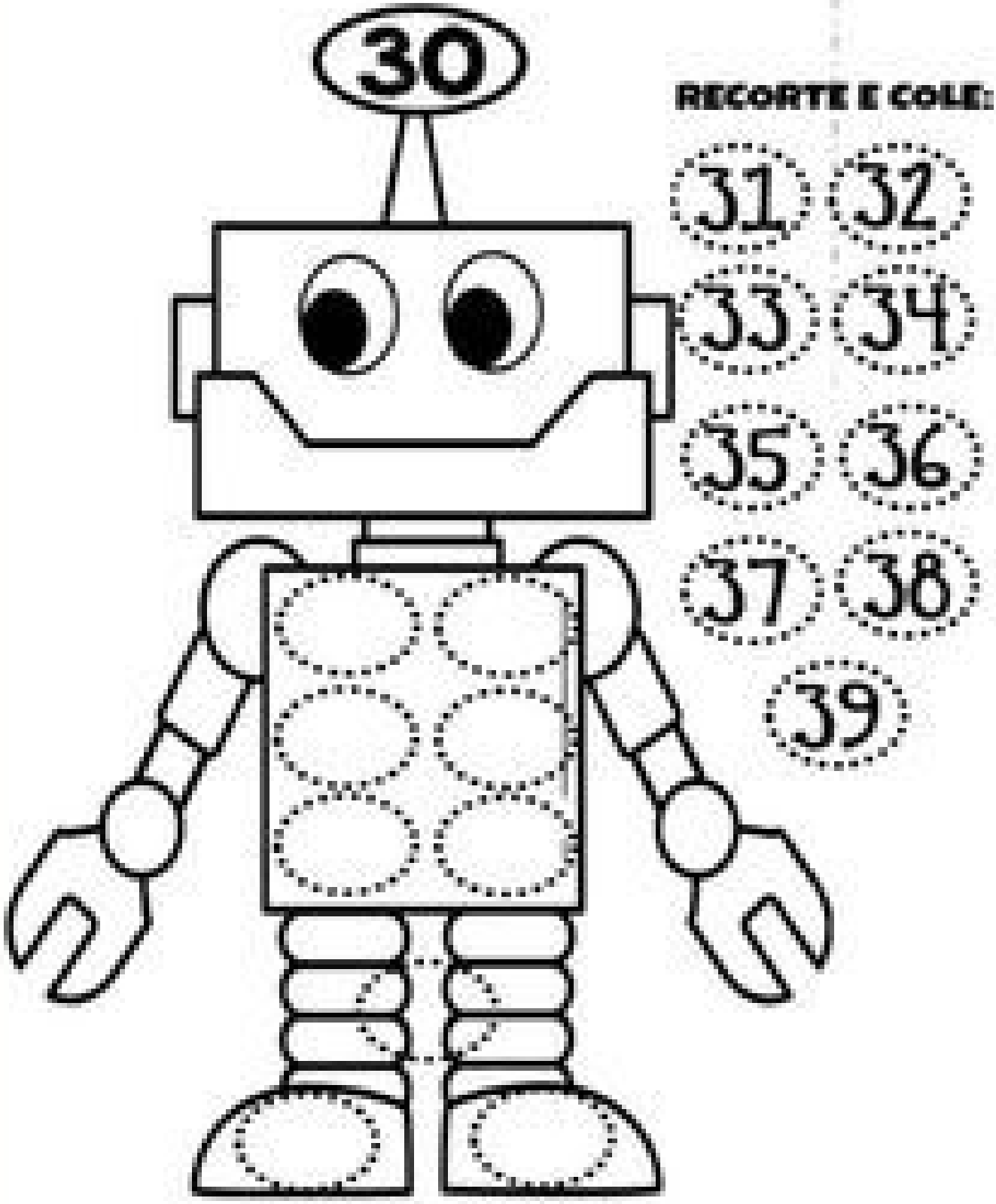
30
RECORTE E COLE:
31
32
33
34
35
36
37
38
39

CONTEMOS HASTA EL NUMERO 16

COLOREA sólo la cantidad que indica, DELINEA y ESCRIBE el número.

14

15

16

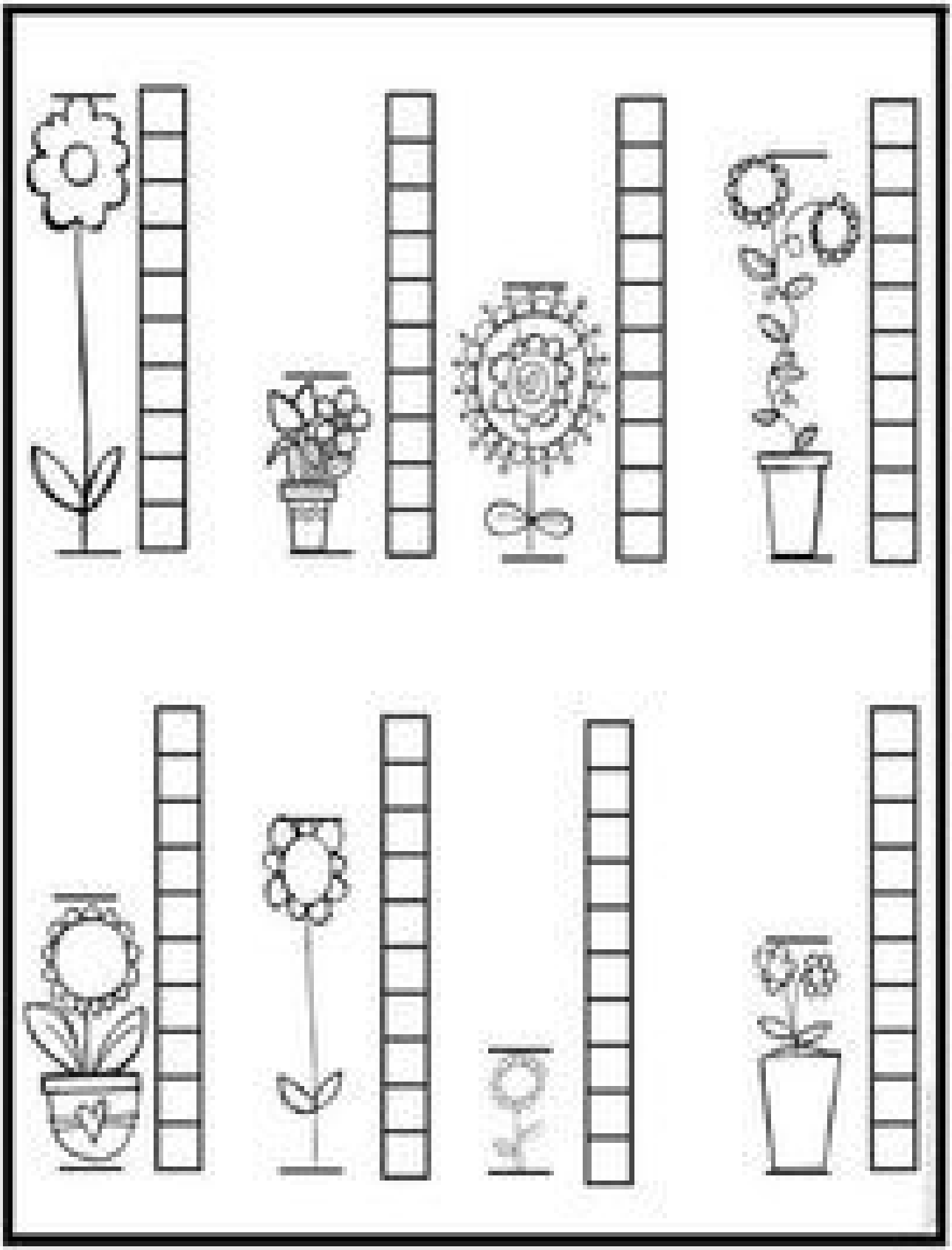

ÇİÇEKLERİN BOYU KAÇ KUTUCUK SAY,
BOYA.

¡FIESTA DE DISFRACES!

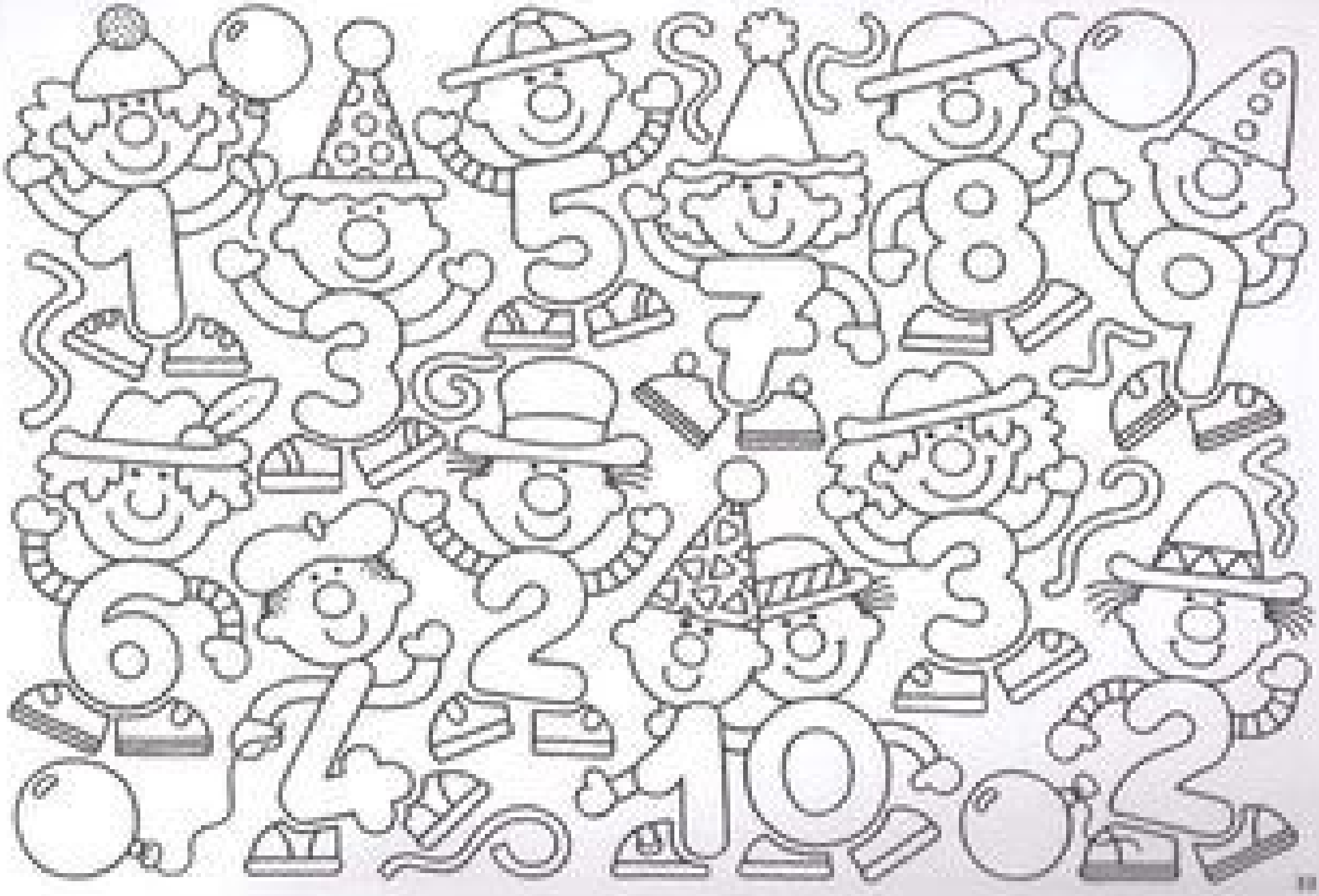

BUSCA Y COLOREA LOS NÚMEROS ESCONDIDOS EN ESTE DIBUJO. AHORA, ¡NOMBRA CADA UNO DE ELLOS!

ESCOLA: _____

TURMA: _____ DATA: ____ / ____ / ____

ALUNO: _____

SEQUÊNCIA NUMÉRICA

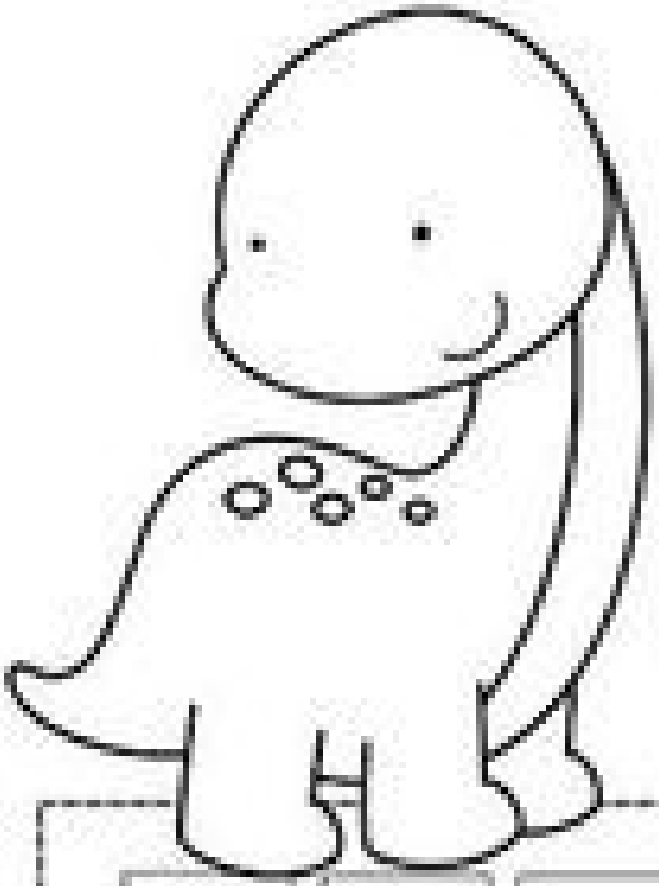

1	2	3	4	5	6
7	8	9	10	11	12
13	14	15	16	17	18
19	20	21	22	23	24
25	26	27	28	29	30

1 -

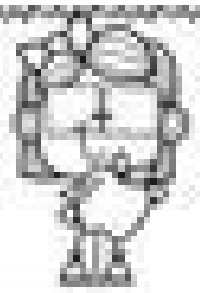

OBSERVE O QUADRO DE NUMERAIS ACIMA E COMPLETE O QUADRO DE NUMERAIS ABAIXO

1					
7					
13					
19					
25					

Números del 1 al 20

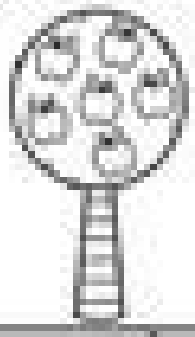

Mundo ABC

Instrucciones: Completa utilizando el material recortable.

1	2		4	
6		8		10
	12		14	
	17	18		

Recorte por la línea punteada

3	5	7	9	11
13	15	16	19	20

Completa *la serie*

1			4	
6	7			10
		13		
			19	
21				25
		28		

Mundo ABC

Completa *la serie*

1			4	
6	7			10
		13		
			19	
21				25
		28		

Mundo ABC

Anexo 2

Actividad 1

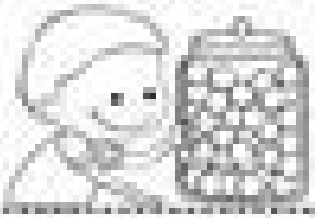

Recorta las tarjetas de los números del 1 al 30.

1	2	3	4	5	6	7
8	9	10	11	12	13	14
15	16	17	18	19	20	21
22	23	24	25	26	27	28
29	30					

Anexo 3

Actividad 1

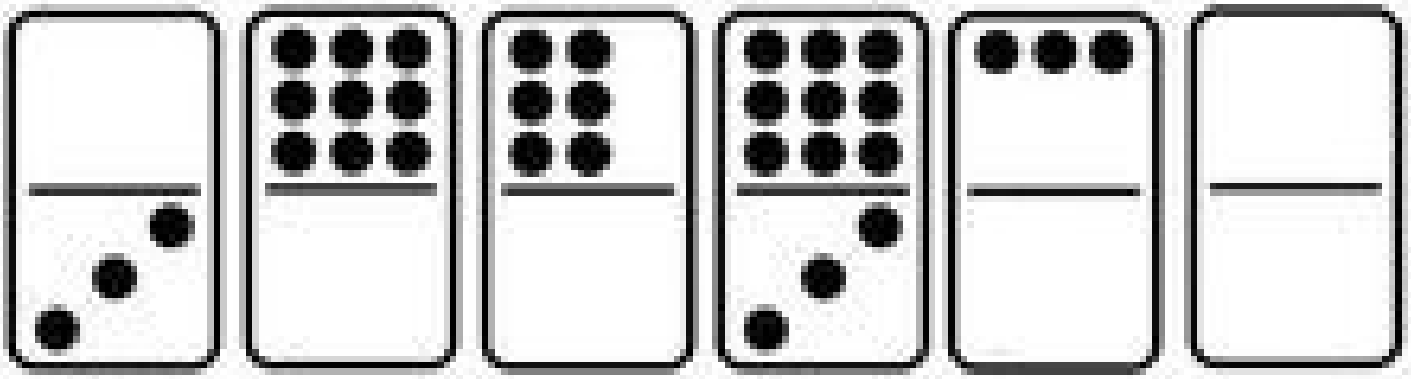

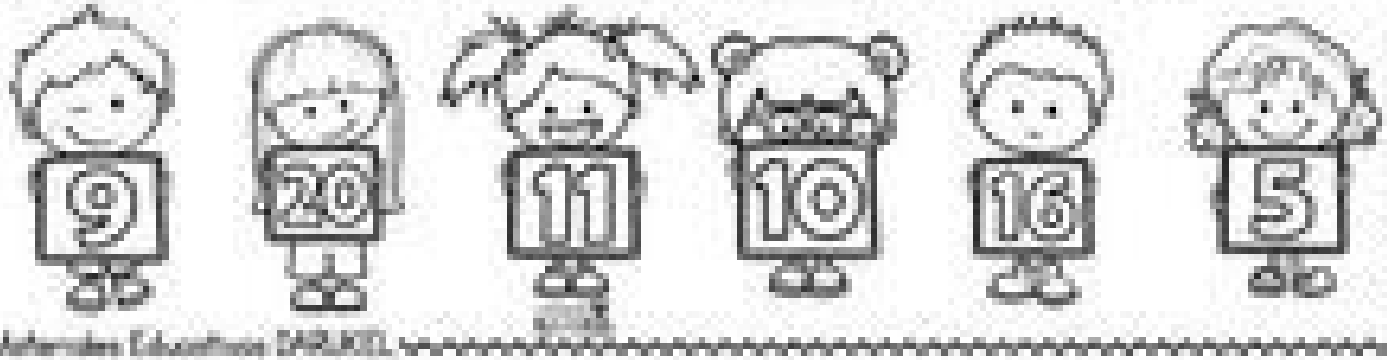

Dibuja los puntos necesarios que faltan para tener la cantidad que indica cada niño.

Completar las sumas y colorear

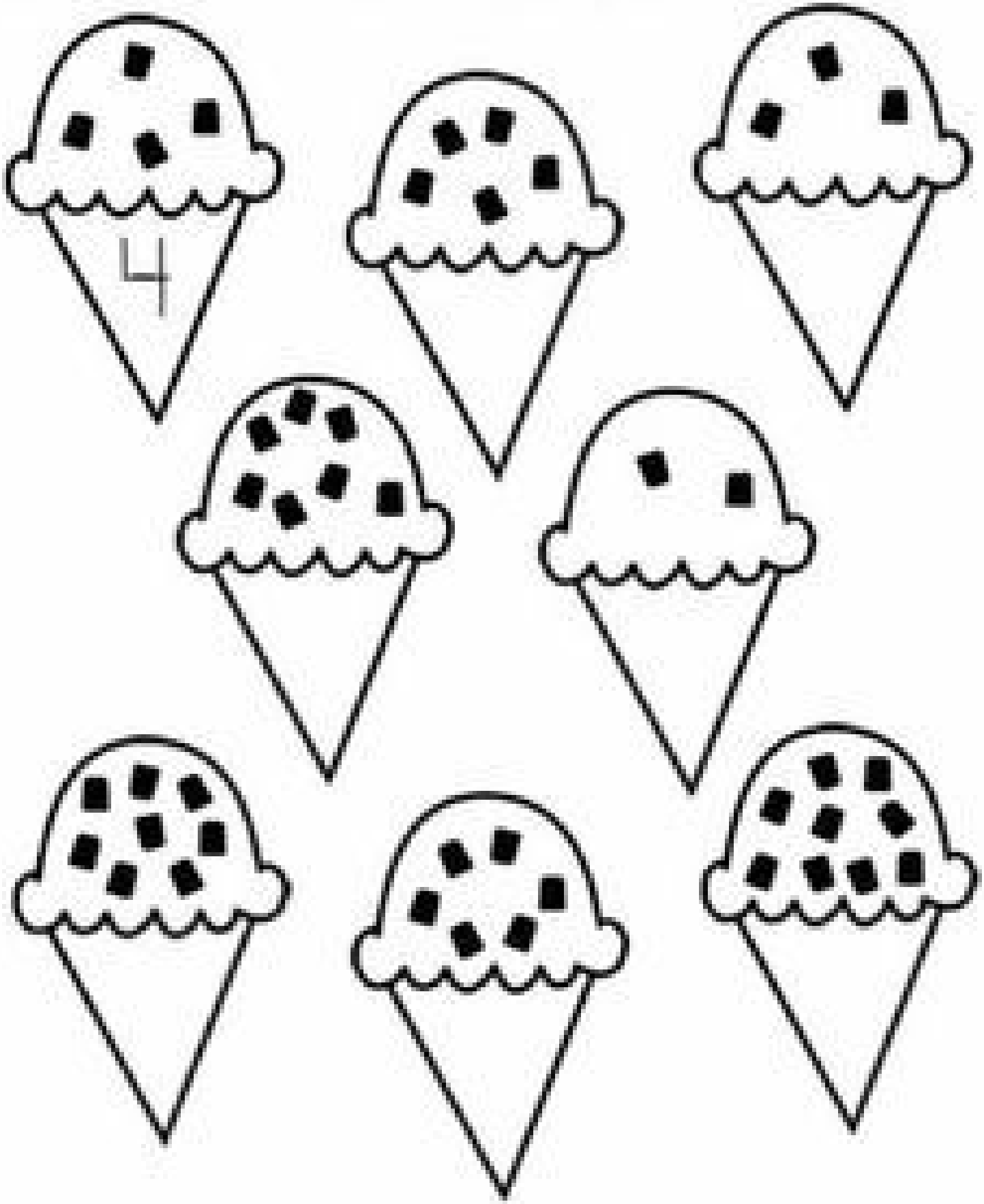

1+2=	3
3+4=	
5+1=	
4+3=	
6+2=	
8+1=	
3+7=	
7+2=	

www.materialeducativoparadocente.blogspot.com

4

CALCULA

249	376	328	264
+ 367	+ 585	+ 588	+ 477
_____	_____	_____	_____

817	705	523	617
- 459	- 596	- 225	- 518
_____	_____	_____	_____

122	457	240	376
+ 258	+ 152	+ 276	+ 303
273	203	153	187
_____	_____	_____	_____

21	43	50	74	90
x 9	x 3	x 8	x 2	x 4
____	____	____	____	____

618 + 200 + 100 =

752 - 500 =

307 + 200 + 400 =

865 - 400 =

LIVEWORKSHEETS

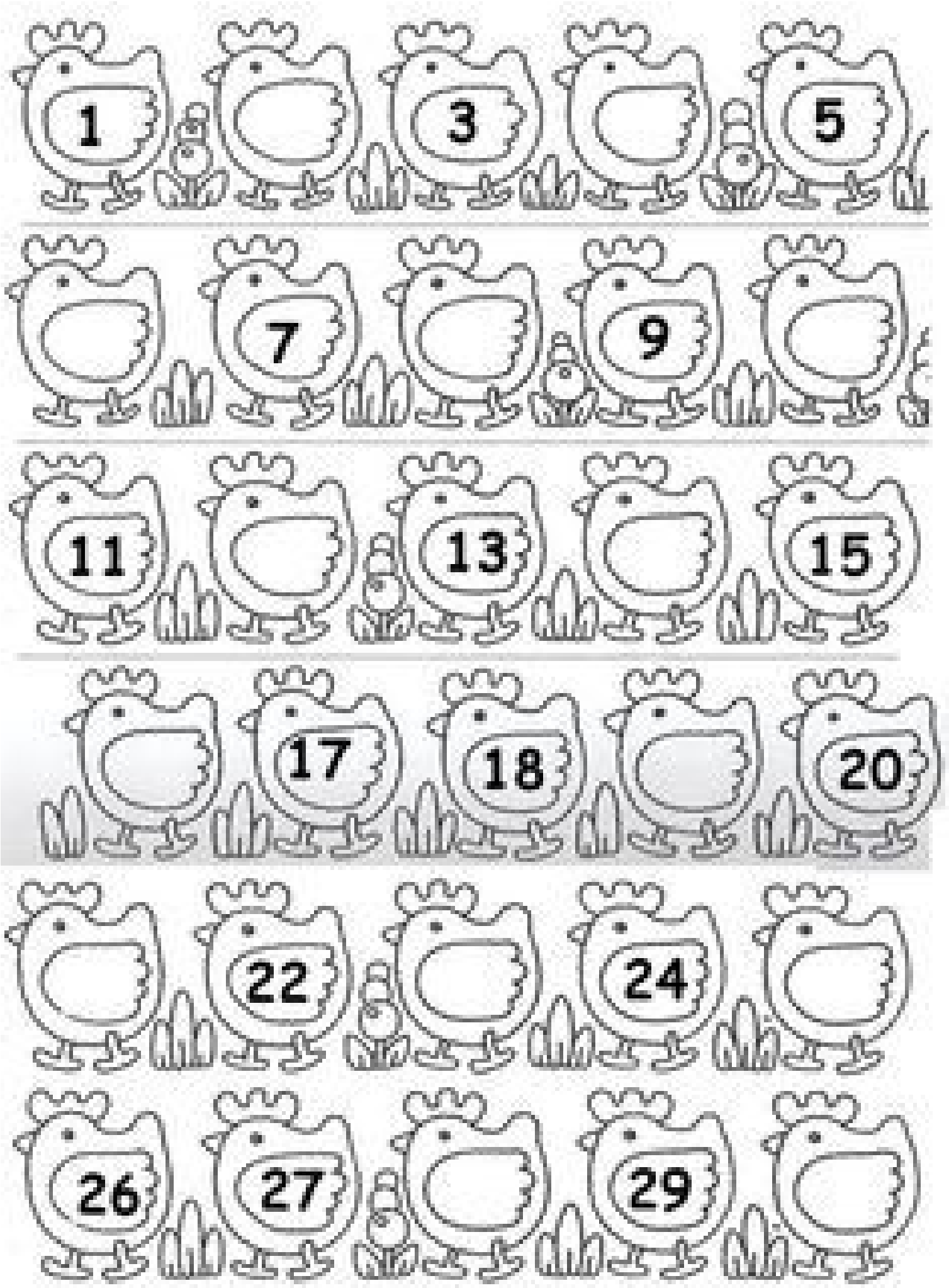
1
3
5
7
9
11
13
15
17
18
20
22
24
26
27
29

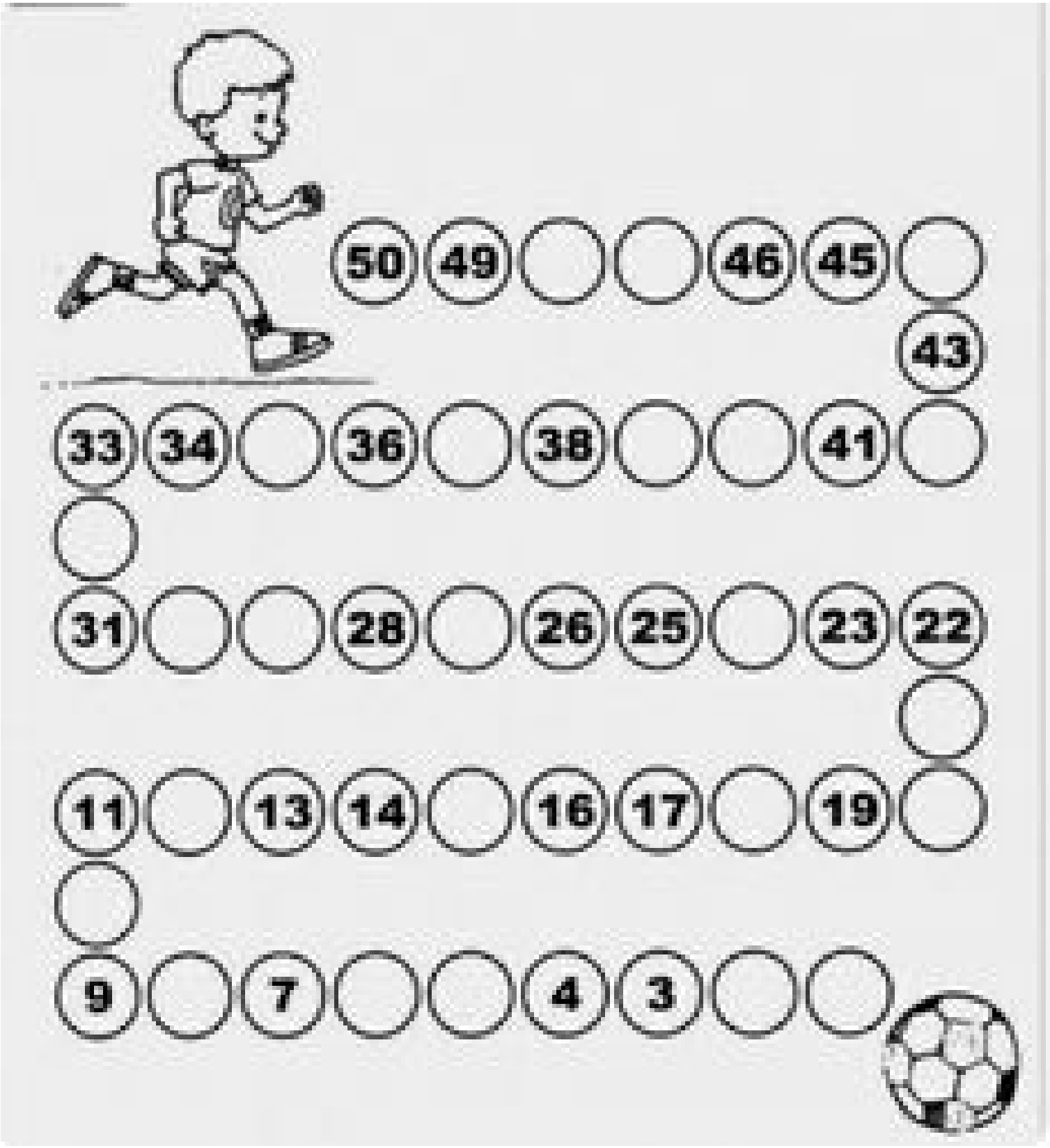
50 49 46 45
43
33 34 36 38 41
31 28 26 25 23 22
11 13 14 16 17 19
9 7 4 3

1–100

	2			5		7		9	
11		13			16		18		20
21			24			27			
	32			35		37		39	
41			44						50
		53		55			58		
	62				66			69	
71			74			77			
81		83							90
91				95			98		100

Printable Math Worksheets @ www.mathworksheets4kids.com

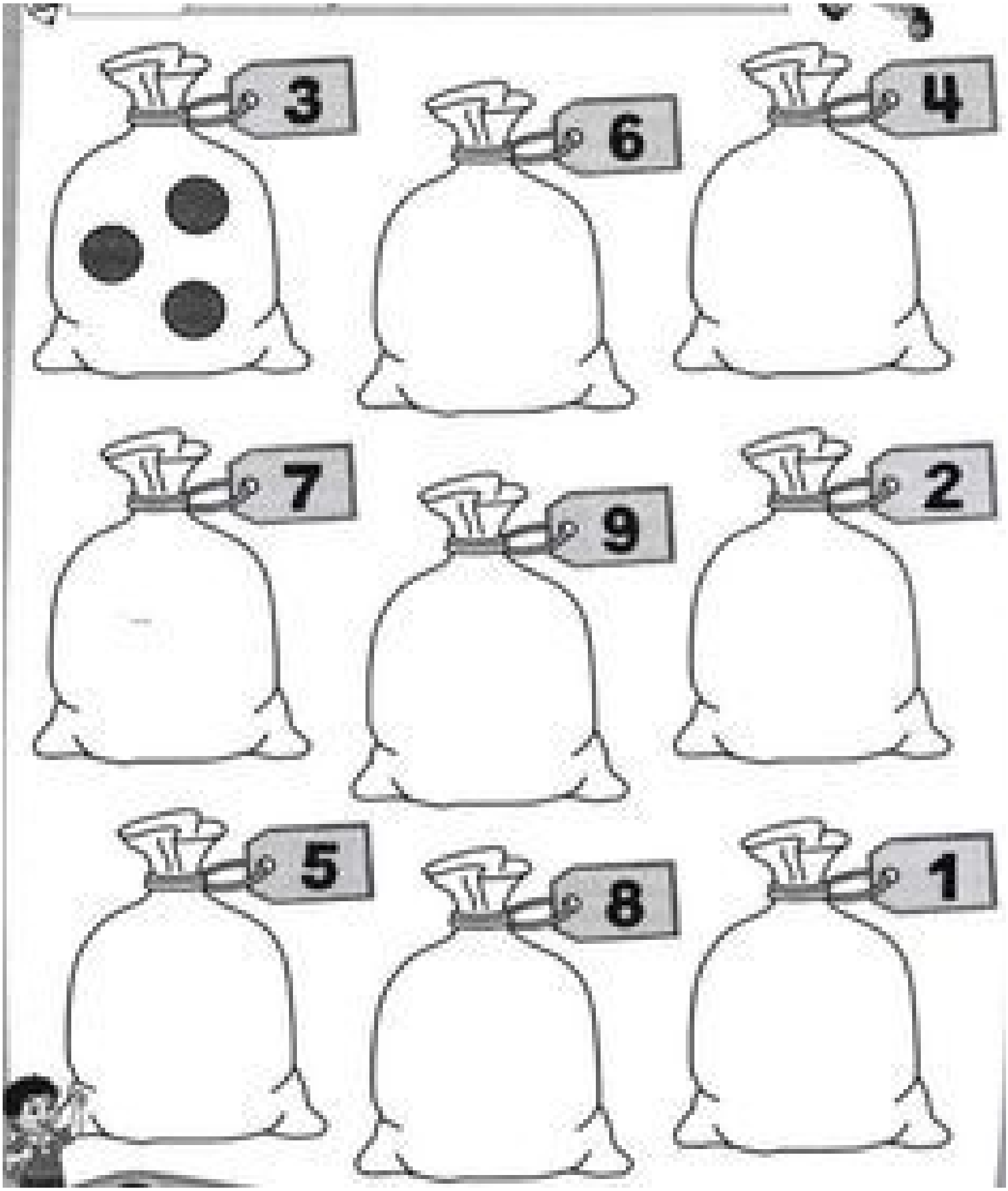
3
6
4
7
9
2
5
8
1

İSTENEN SAYI KADAR BONCUK BOYAMA

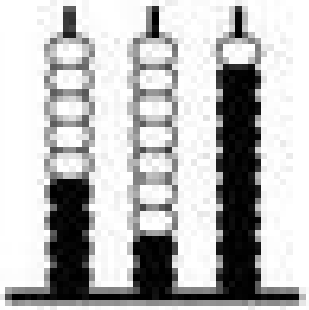

428

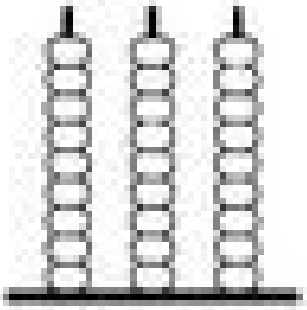

195

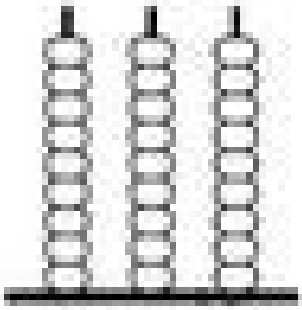

732

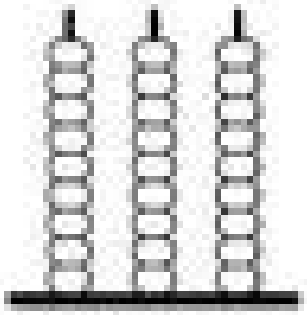

260

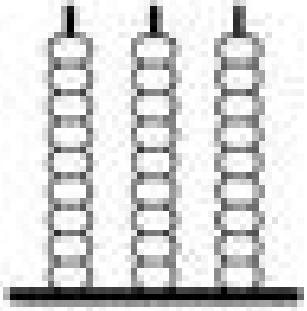

871

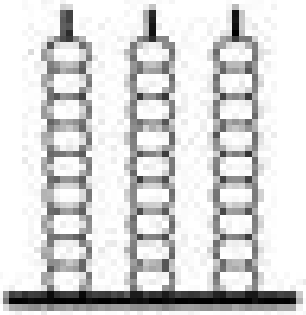

349

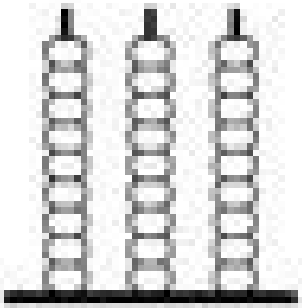

902

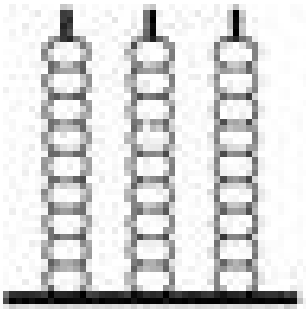

516

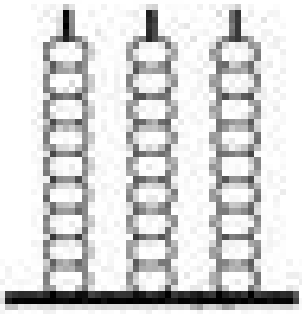

756

@anuogretmen

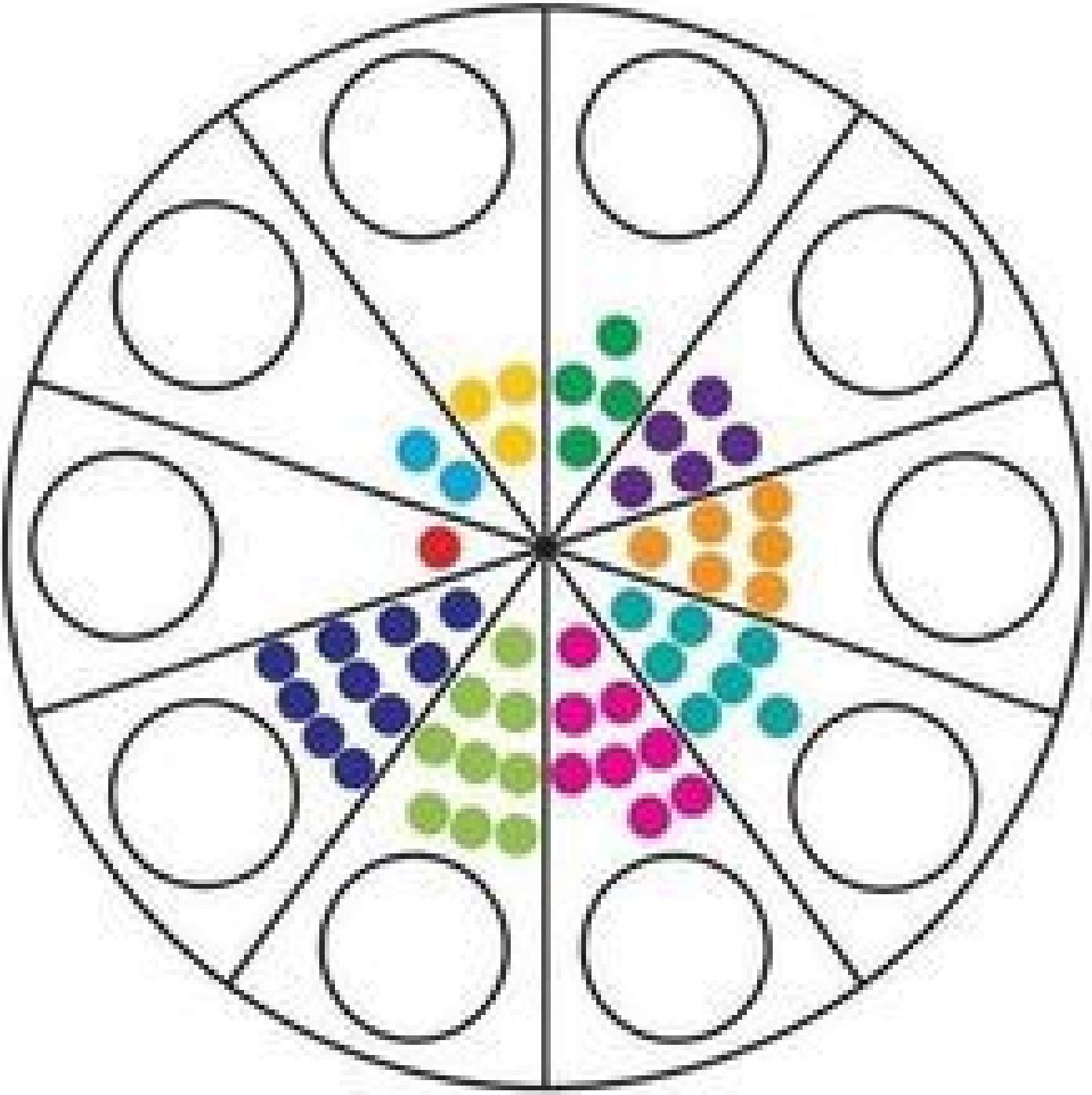

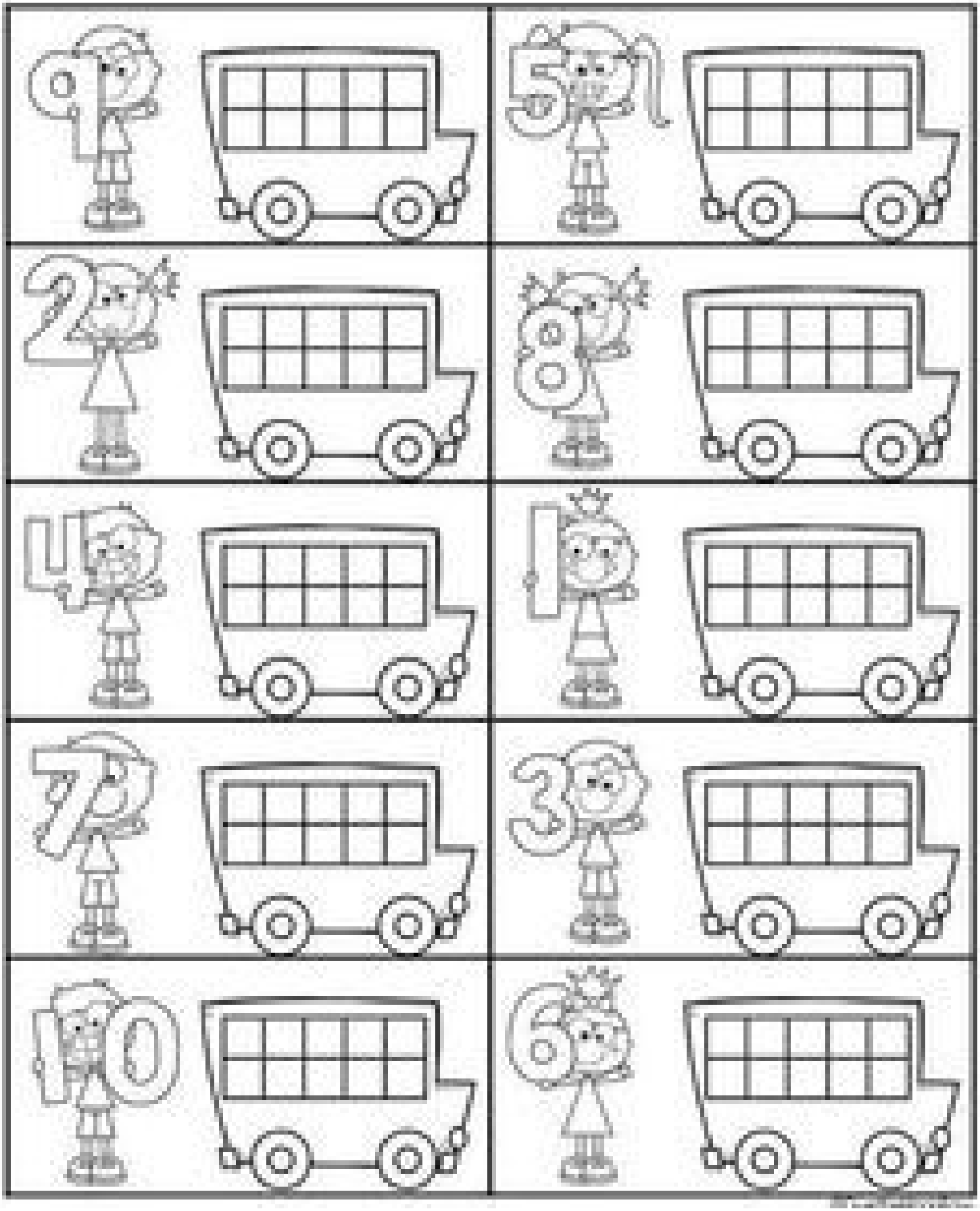

1 2 3 4 5

6 7 8 9 10